IBIÚNA, 11 DE MAIO DE 2021

1-

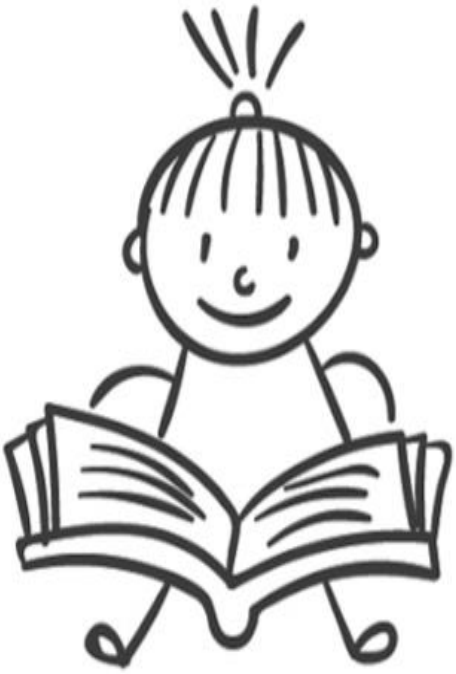

O ALFABETO É DIVIDIDO EM DOIS GRUPOS: **VOGAIS** E **CONSOANTES**.
OBSERVE O ALFABETO ABAIXO E RESPONDA:

A B C D E F G H I
J K L M N O P Q R
S T U V W X Y Z

→ NO ALFABETO HÁ:

QUANTAS LETRAS? ☐

QUANTAS VOGAIS? ☐

QUANTAS CONSOANTES? ☐

IBIÚNA, 11 DE MAIO DE 2021

2-

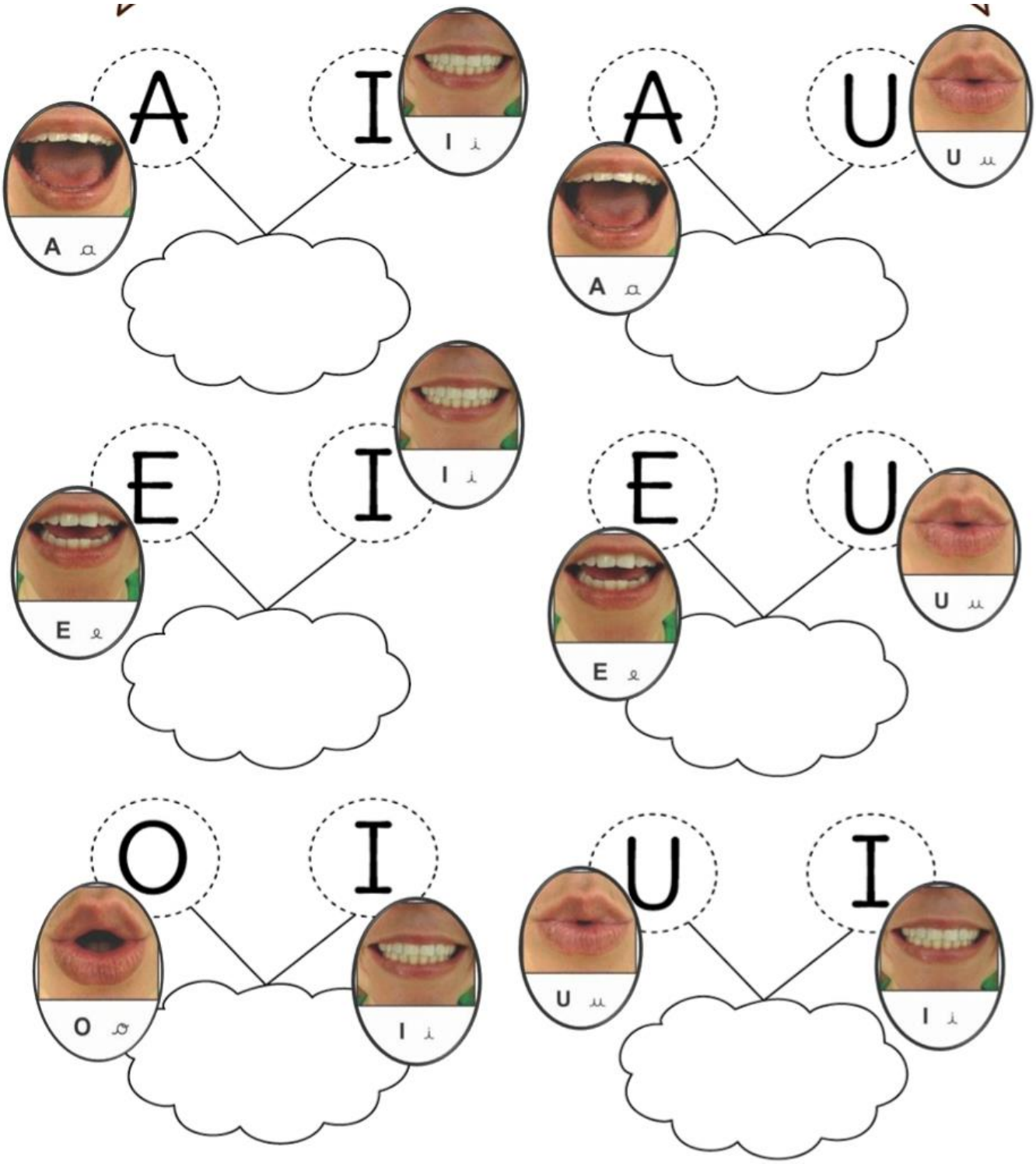

JUNTE AS VOGAIS E FORME PALAVRAS:

IBIÚNA, 12 DE MAIO DE 2021

1- LEIA OS NUMERAIS E COPIE:

1 - - - - - -

2 - - - - - -

3 - - - - - -

4 - - - - - -

5 - - - - - -

6 - - - - - -

7 - - - - - -

8 - - - - - -

9 - - - - - -

IBIÚNA, 12 DE MAIO DE 2021

2- CONTE E DESCUBRA QUANTOS ELEMENTOS HÁ EM CADA CONJUNTO:

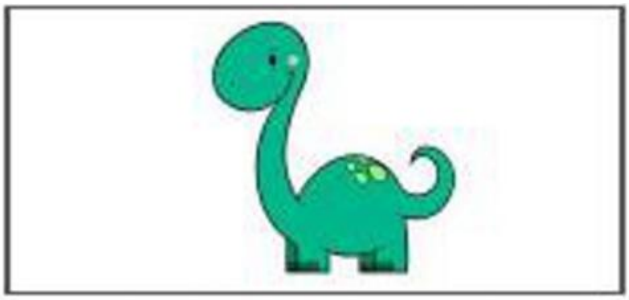

1 2 3

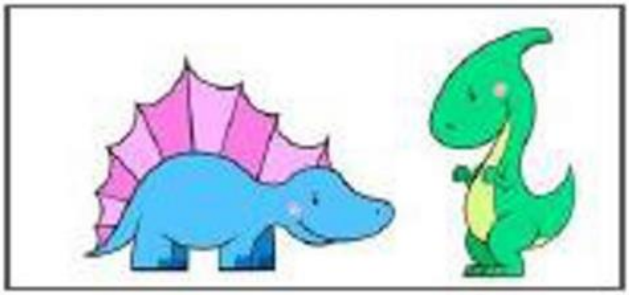

1 2 3

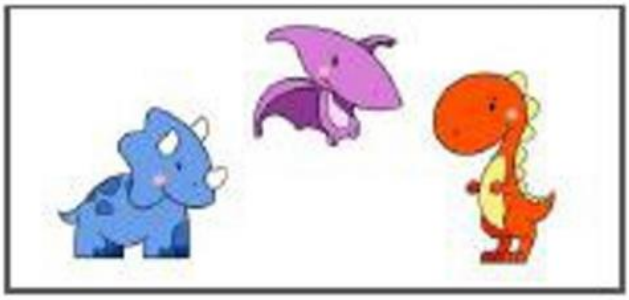

1 2 3

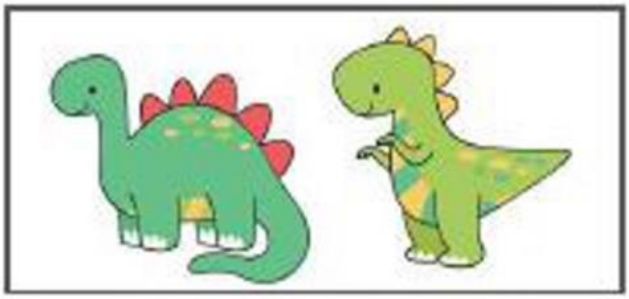

1 2 3

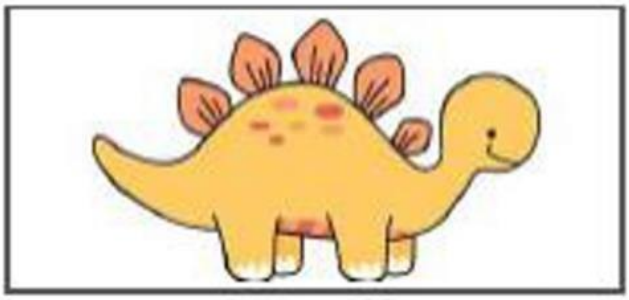

1 2 3

IBIÚNA, 13 DE MAIO DE 2021

AVESTRUZ

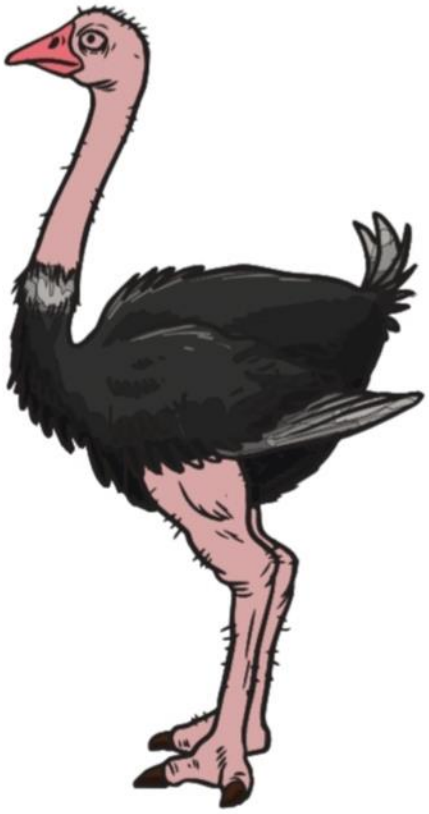

A

1. JUNTE OS PONTOS PARA ESCREVER AVESTRUZ.

AVESTRUZ AVESTRUZ

AVESTRUZ AVESTRUZ

AVESTRUZ AVESTRUZ

IBIÚNA, 13 DE MAIO DE 2021

2. COMPLETE AS PALAVRAS COM A LETRA A.

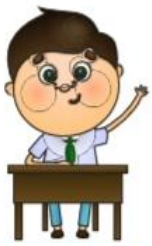

A)

	L	U	N	O

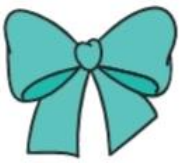

D)

L		Ç	O

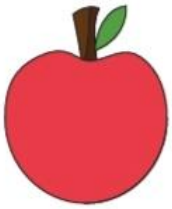

B)

M		Ç	~

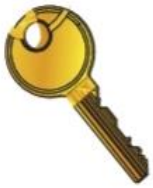

E)

C	H		V	E

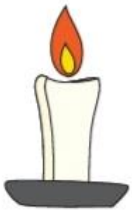

C)

V	E	L	

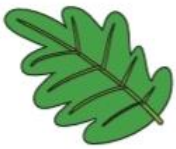

F)

F	O	L	H	

3. ENCONTRE AS PALAVRAS DO QUADRO NO CAÇA-PALAVRAS.

LIVRO
ANIMAIS
CASA
LUZ
TELEFONE
PEIXE
LÁPIS

L	Z	V	C	X	L	B	A
Q	I	R	E	N	Á	U	N
L	T	V	M	A	P	O	I
U	G	Y	R	W	I	I	M
Z	P	J	A	O	S	H	A
P	E	I	X	E	L	F	I
S	K	C	A	S	A	D	S
T	E	L	E	F	O	N	E

IBIÚNA, 14 DE MAIO DE 2021

CÍRCULO

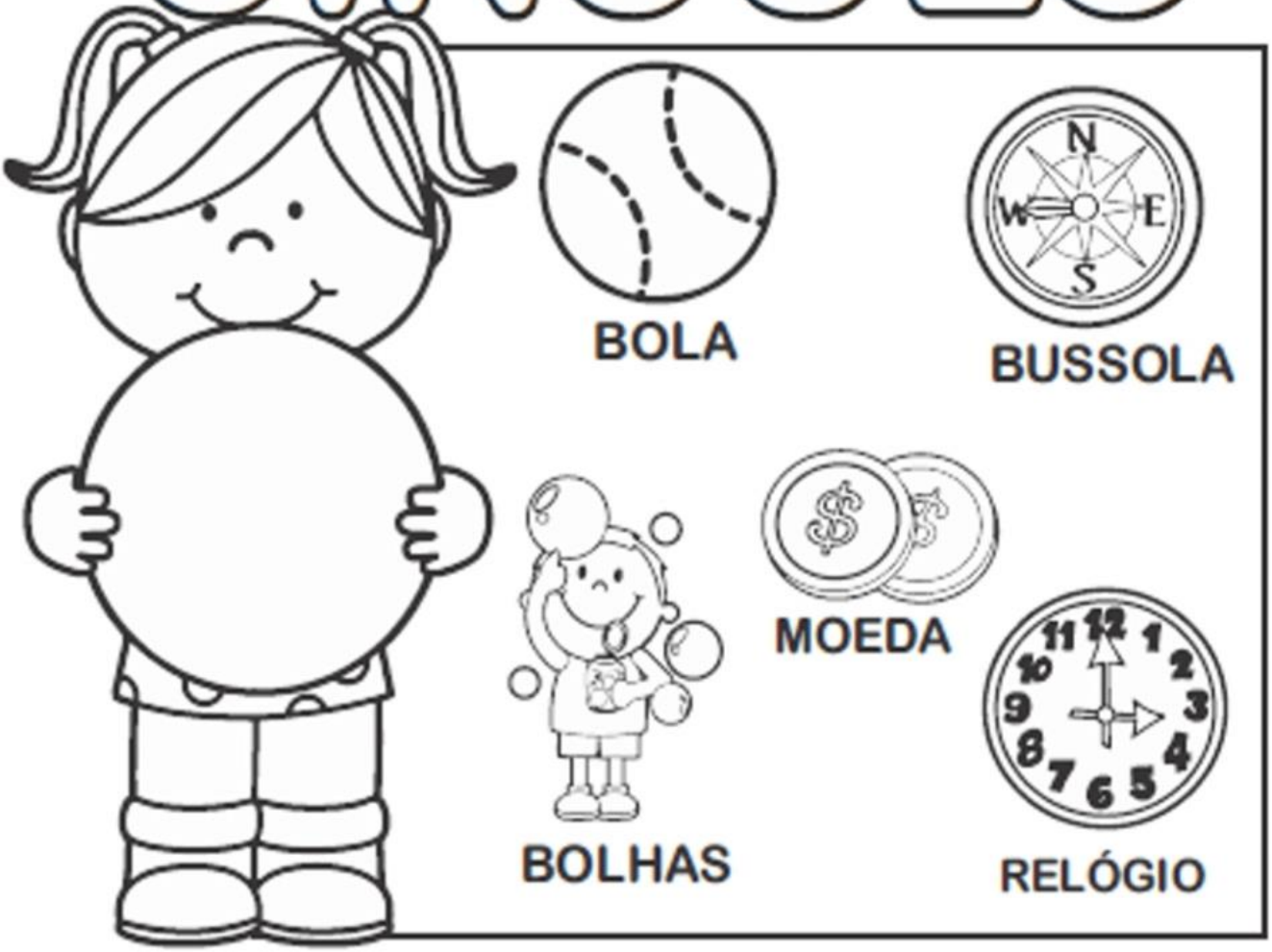

COLORIR	COBRIR	LIGAR

IBIÚNA, 14 DE MAIO DE 2021

2-

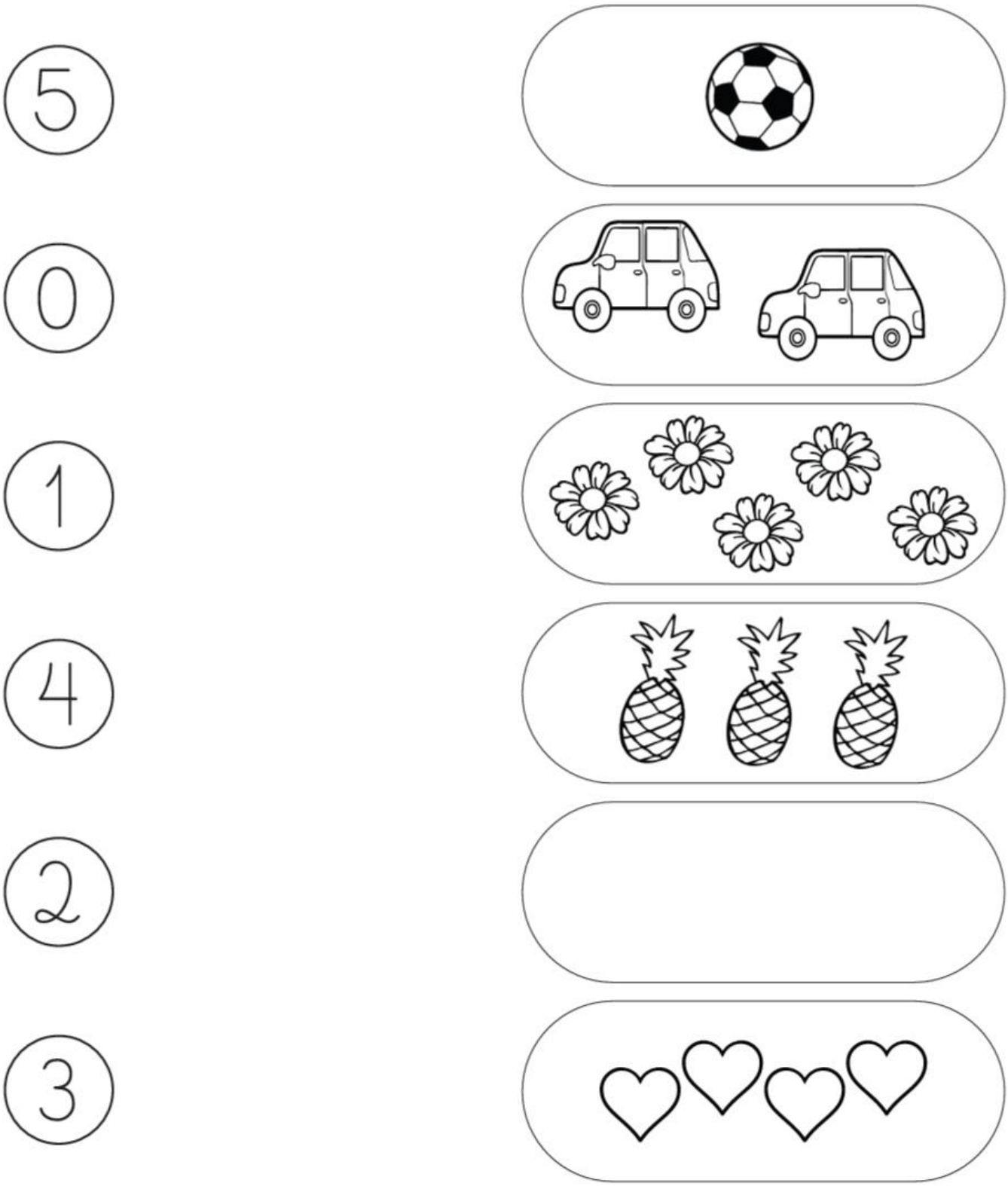

LIGUE O NUMERAL AO CONJUNTO CORRESPONDENTE:

IBIÚNA, 17 DE MAIO DE 2021

BALEIA

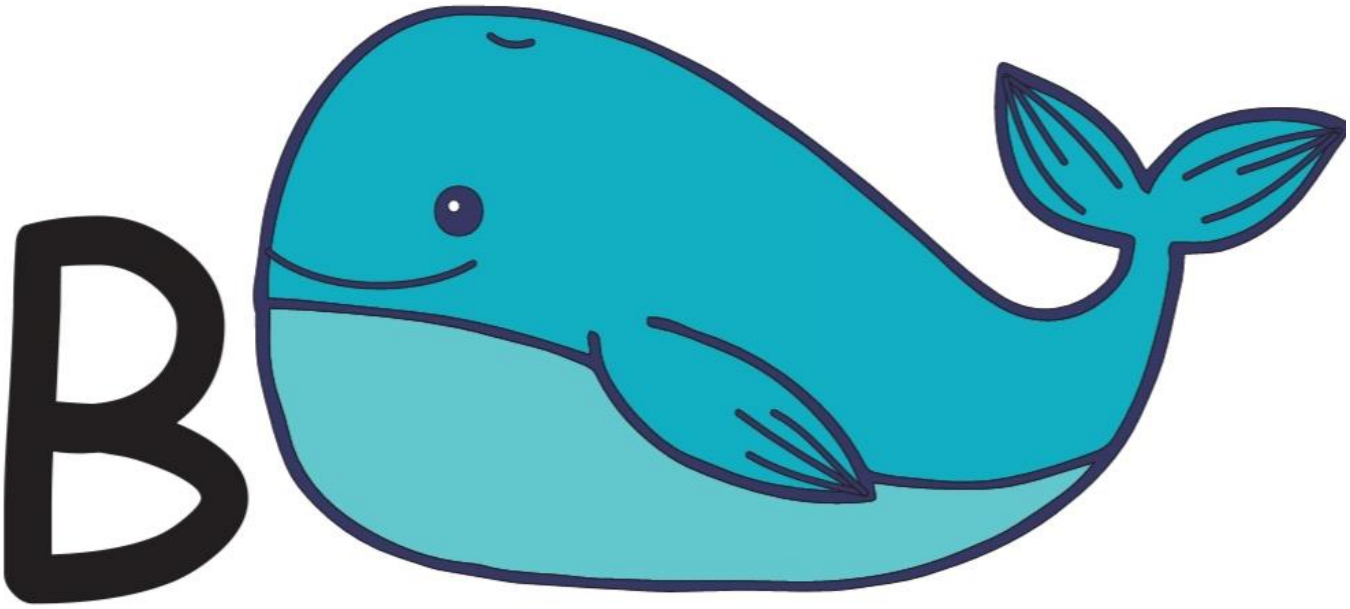

1. JUNTE OS PONTOS PARA ESCREVER BALEIA.

BALEIA BALEIA BALEIA

BALEIA BALEIA BALEIA

BALEIA BALEIA BALEIA

IBIÚNA, 17 DE MAIO DE 2021

2. JUNTE AS SÍLABAS E ESCREVA A PALAVRA.

A) | BO | LA |

_____

B) | BO | LI | CHE |

_____

C) | BO | NÉ |

_____

D) | BO | TÃO |

_____

E) | BA | LÃO |

_____

F) | BO | NE | CA |

_____

3. ESCREVA O NOME DOS DESENHOS.

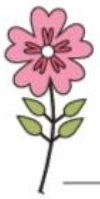

_____

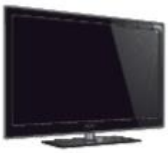

_____

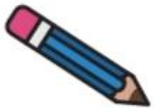

_____

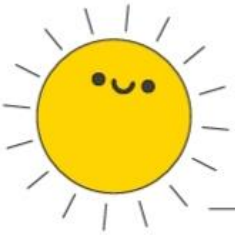

_____

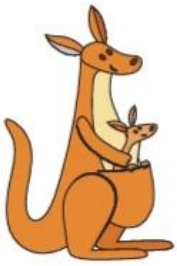

_____

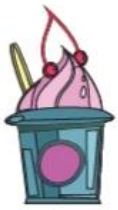

_____

IBIÚNA, 18 DE MAIO DE 2021

RETÂNGULO

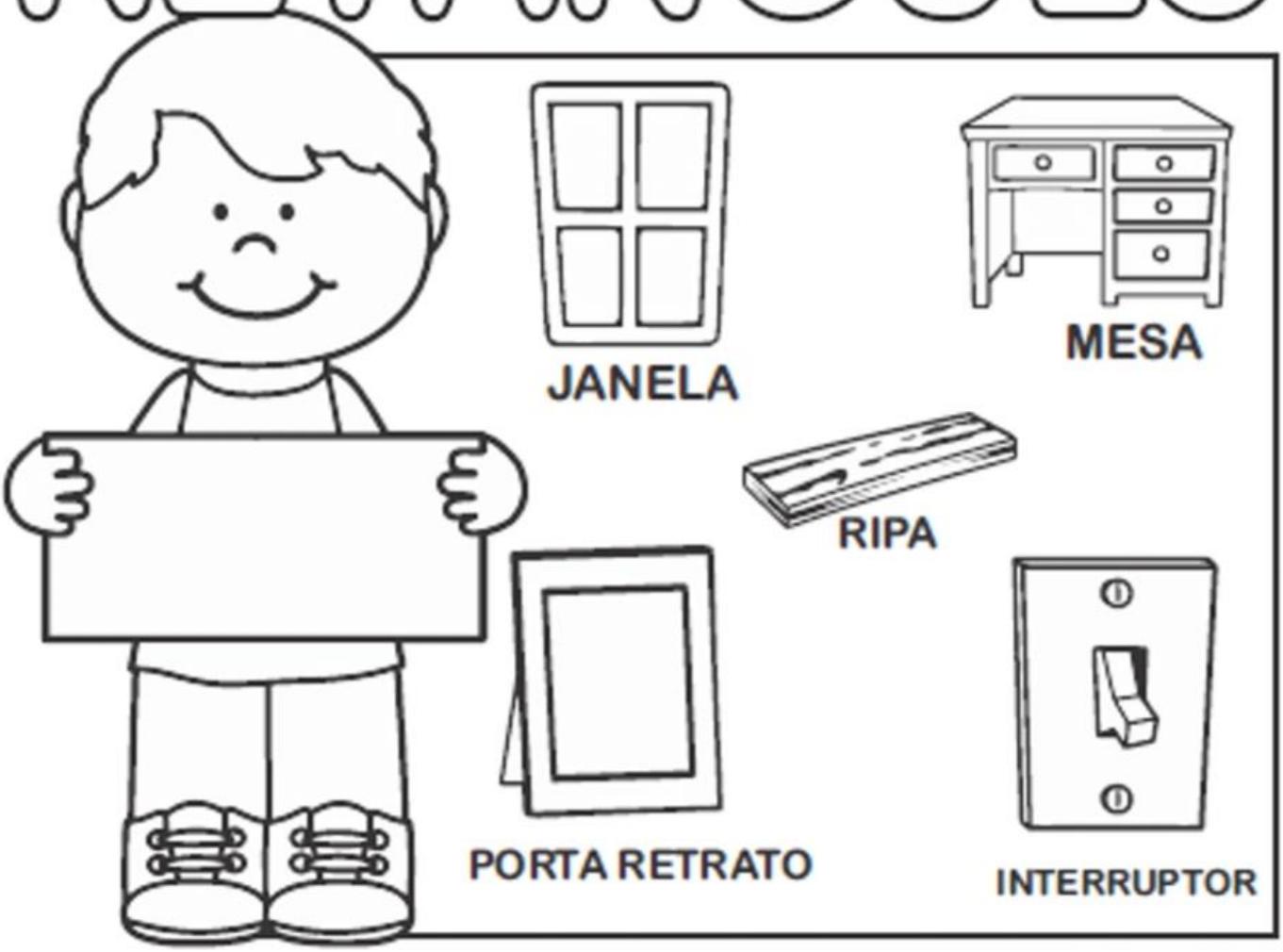

COLORIR	COBRIR	LIGAR

IBIÚNA, 18 DE MAIO DE 2021

2-

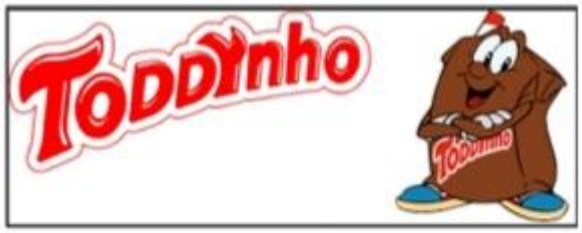

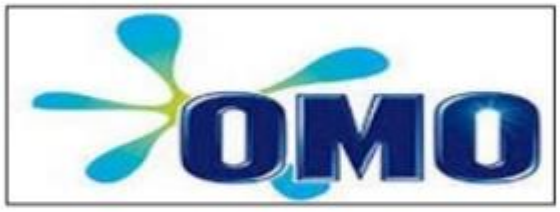

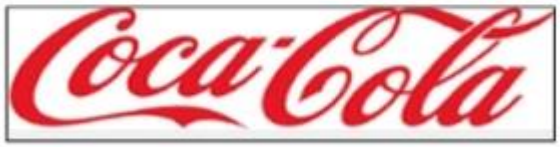

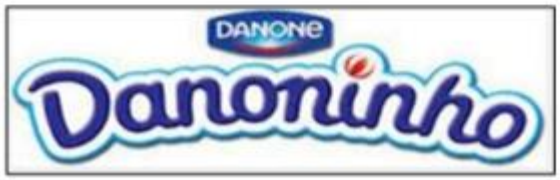

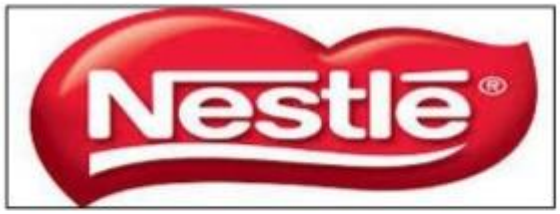

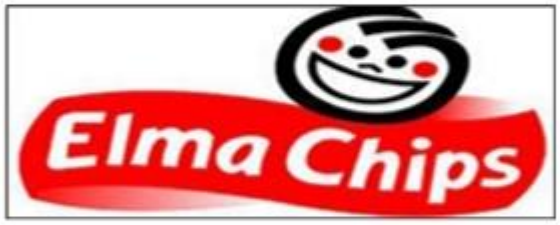

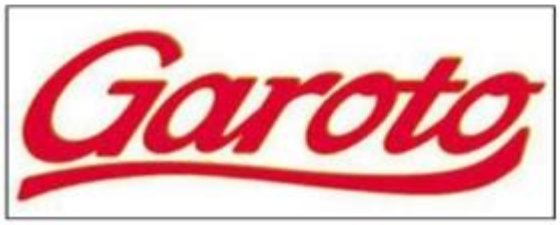

LIGUE CADA RÓTULO A SUA LETRA INICIAL.

C

D

T

O

G

E

N

IBIÚNA, 19 DE MAIO DE 2021

CACHORRO

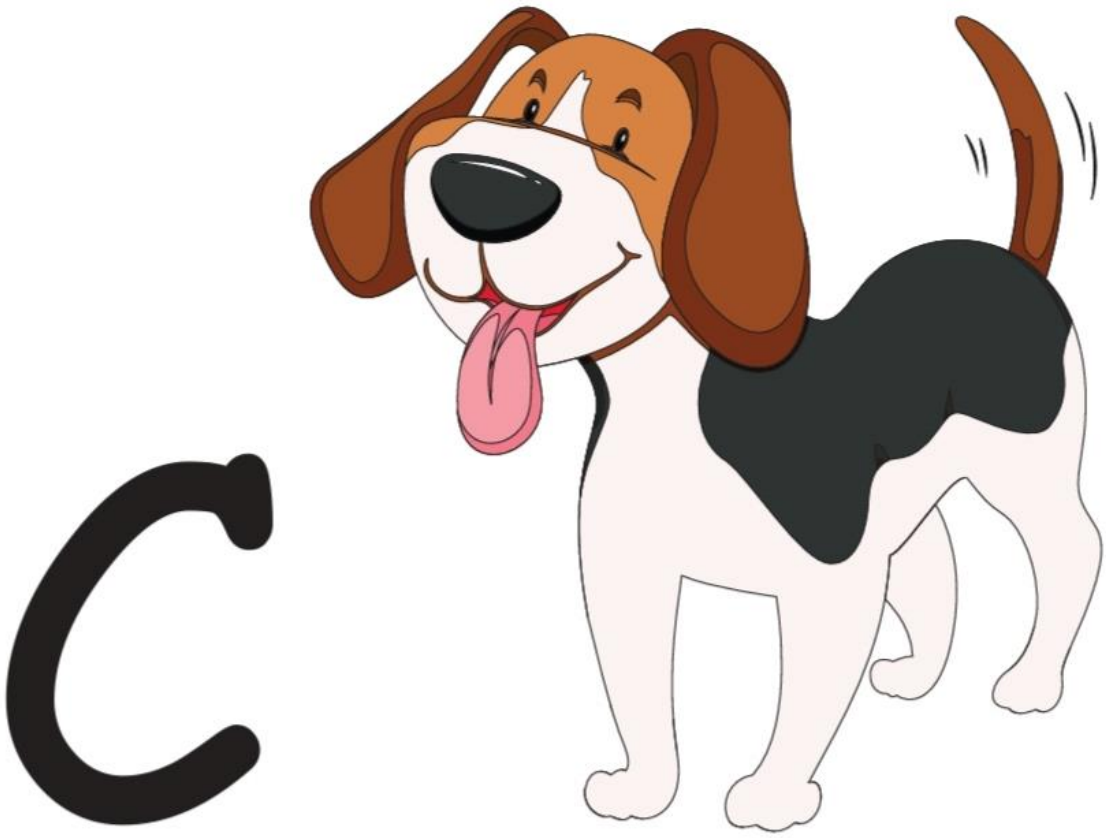

1. JUNTE OS PONTOS PARA ESCREVER CACHORRO.

CACHORRO CACHORRO

CACHORRO CACHORRO

CACHORRO CACHORRO

IBIÚNA, 19 DE MAIO DE 2021

2. FORME AS PALAVRAS A PARTIR DAS LETRAS INICIAIS.

C

A _____

E _____

O _____

3. LIGUE OS NOMES AOS DESENHOS CERTOS.

A) B) C) D) E)

ÁRVORE

BORBOLETA

BARCO

RELÓGIO

BANANA

IBIÚNA, 20 DE MAIO DE 2021

1-

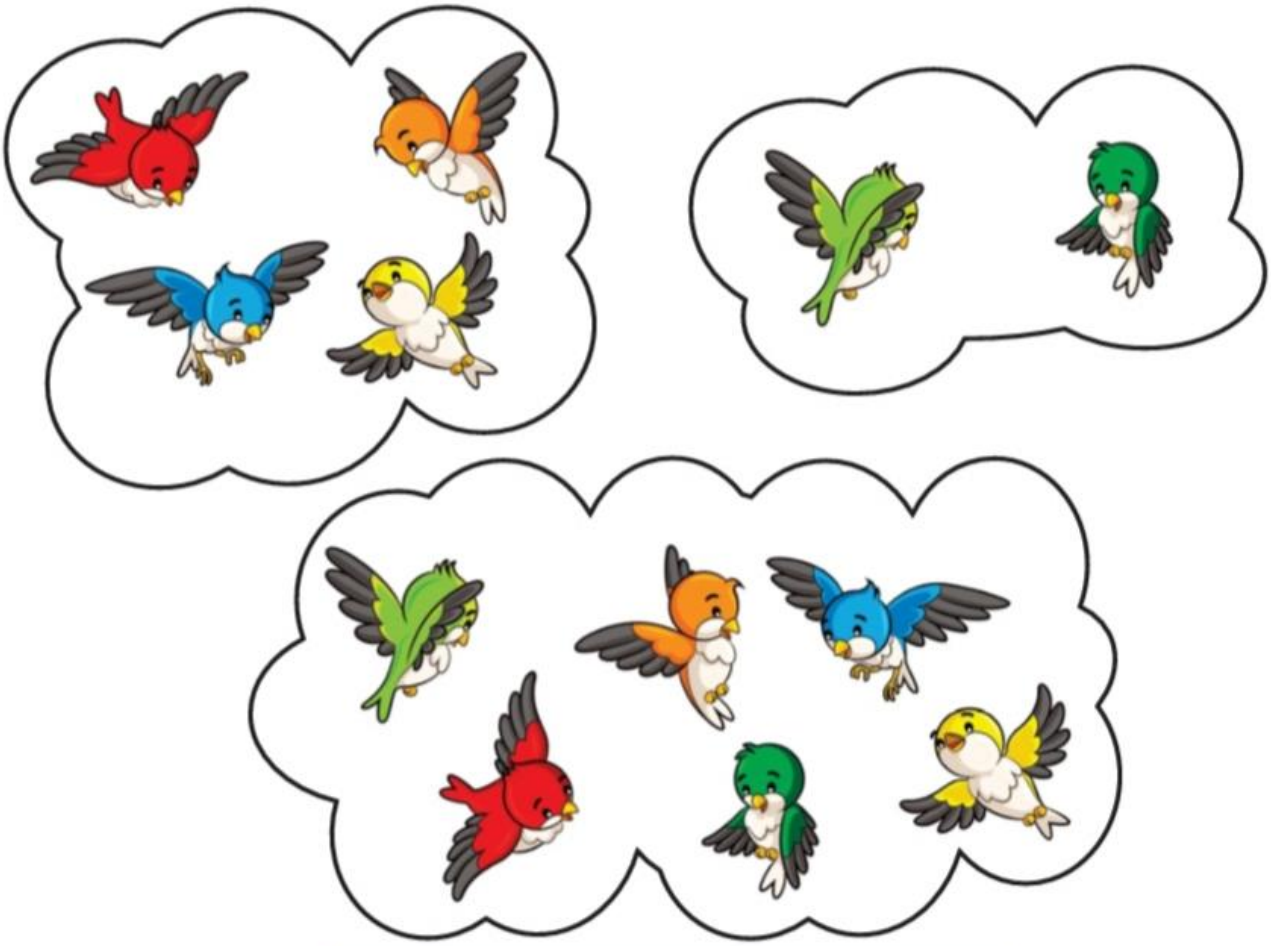

OBSERVE:

CARLOS TINHA PASSARINHOS. GANHOU MAIS 2 PASSARINHOS.

4 mais 2 é igual a 6

Carlos ficou com 6 passarinhos.
Para saber com quantos passarinhos Carlos ficou, fizemos uma conta de adição.

4 + 2 = 6

$$\begin{array}{r} 4 \\ +\ 2 \\ \hline 6 \end{array}$$

O sinal da ADIÇÃO é +

IBIÚNA, 20 DE MAIO DE 2021

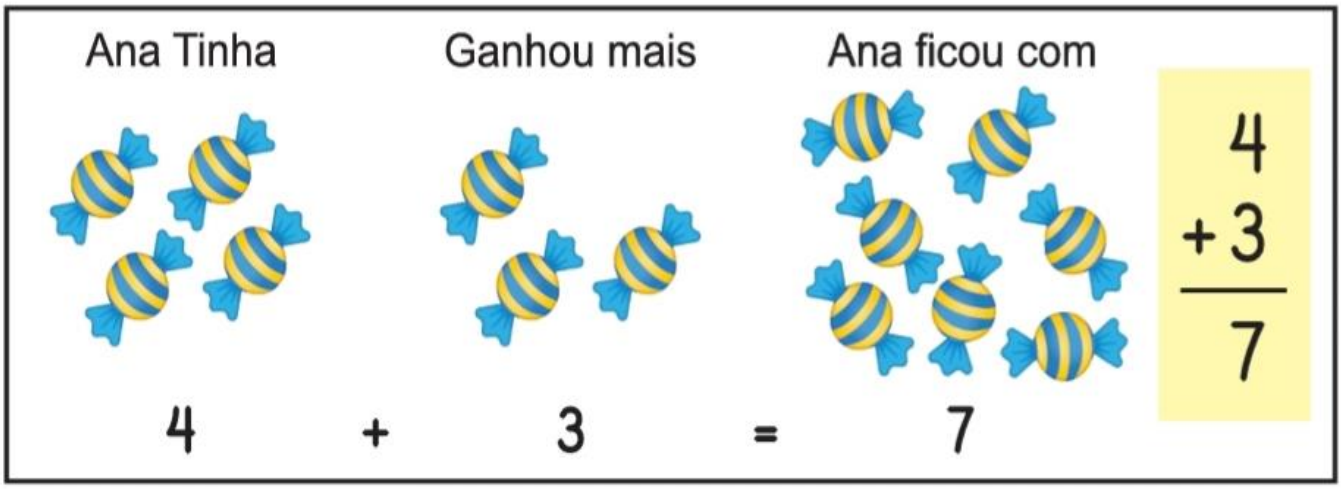

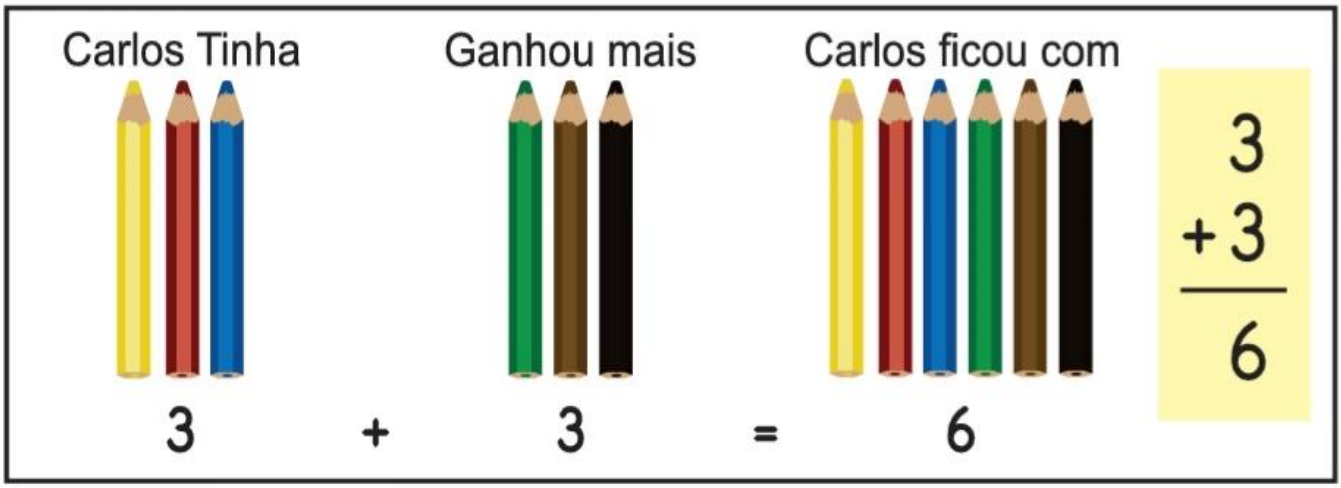

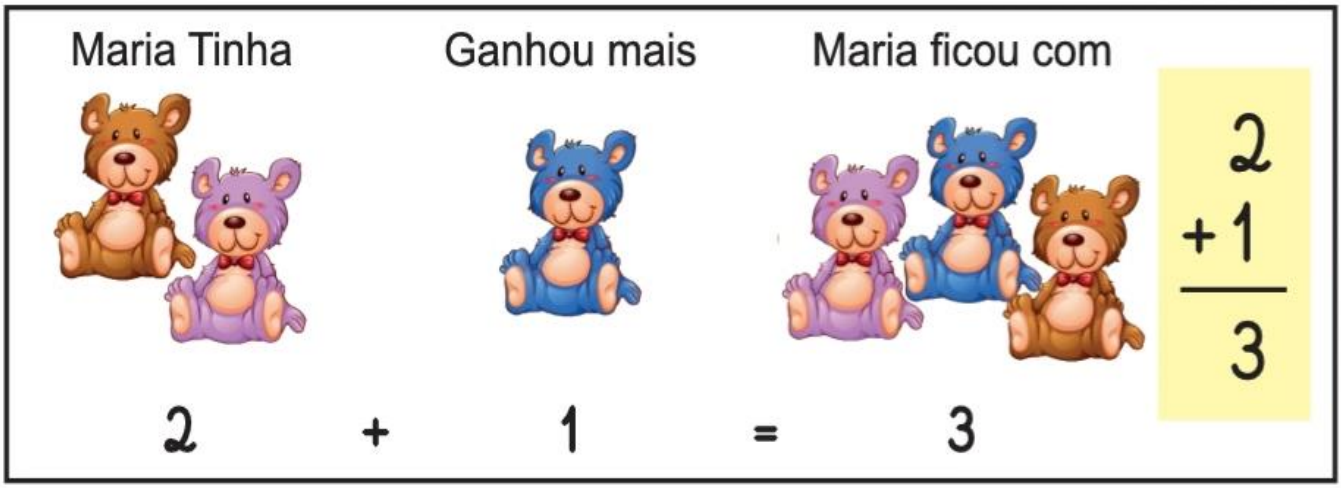

OBSERVE OS EXEMPLOS ABAIXO:

IBIÚNA, 20 DE MAIO DE 2021

AGORA É SUA VEZ! RESOLVA OS PROBLEMAS ABAIXO:

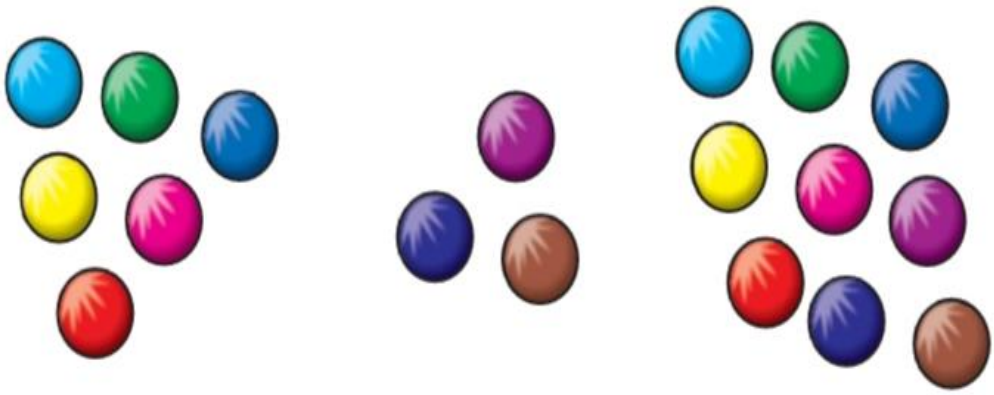

Marcos tinha 6 bolinhas.

Ganhou mais 3 bolinhas.

Ficou com ..... bolinhas.

\+ ---

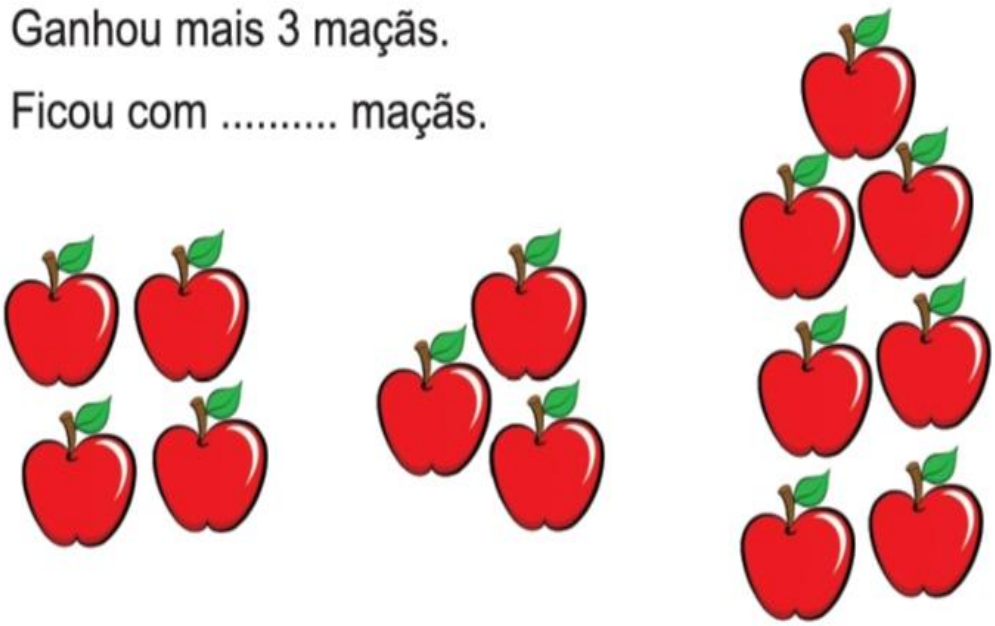

Carla comprou 4 maçãs.

Ganhou mais 3 maçãs.

Ficou com ..... maçãs.

\+ ---

IBIÚNA, 21 DE MAIO DE 2021

DINOSSAURO

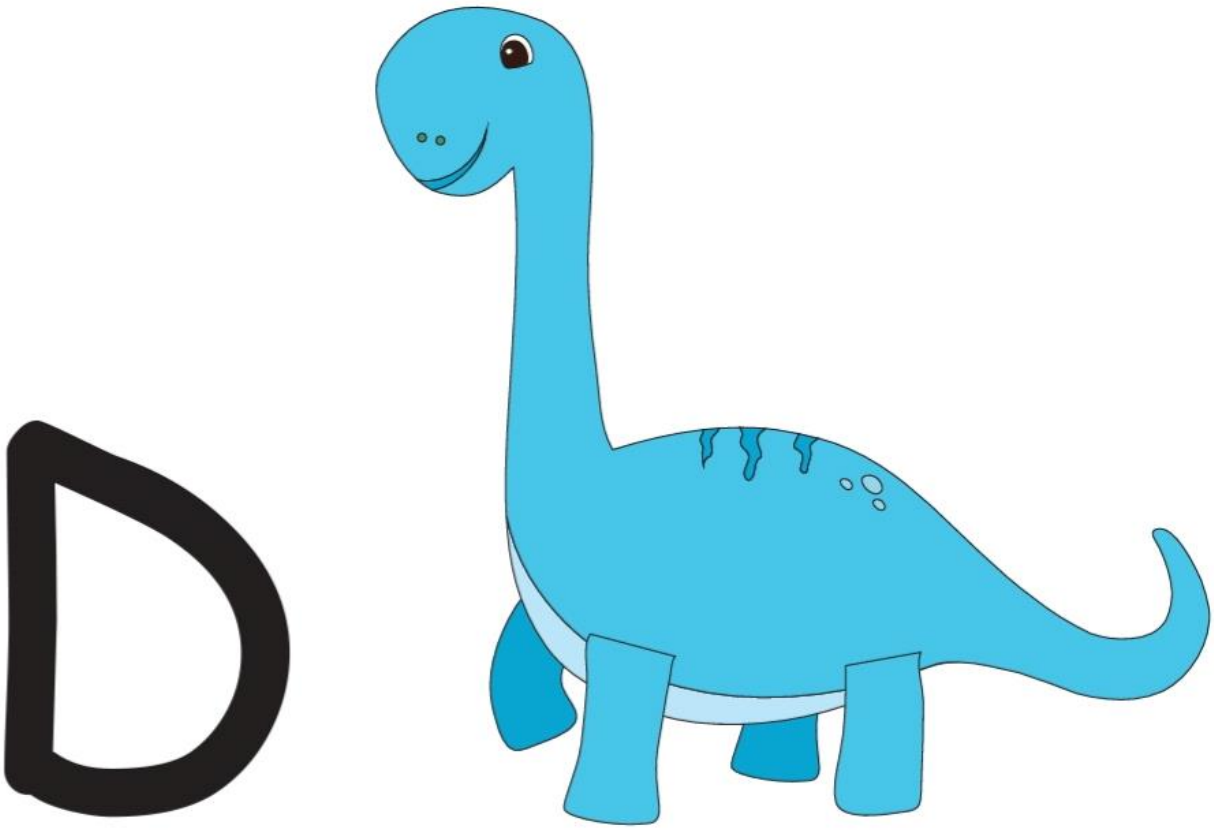

1. JUNTE OS PONTOS PARA ESCREVER DINOSSAURO.

DINOSSAURO-DINOSSAURO

DINOSSAURO-DINOSSAURO

DINOSSAURO-DINOSSAURO

IBIÚNA, 21 DE MAIO DE 2021

2.

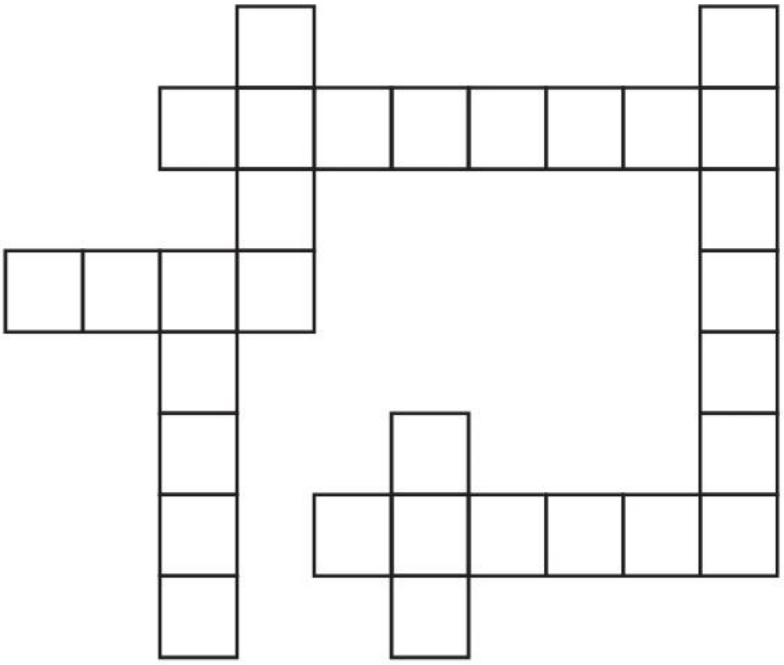

MONTE A CRUZADINHA COM AS PALAVRAS DO QUADRO.

HORIZONTAL	VERTICAL
DELEGADO DITADO DADO	DOMINGO DIA DEDO DUCHA

3. ENCONTRE OS SETE ERROS.

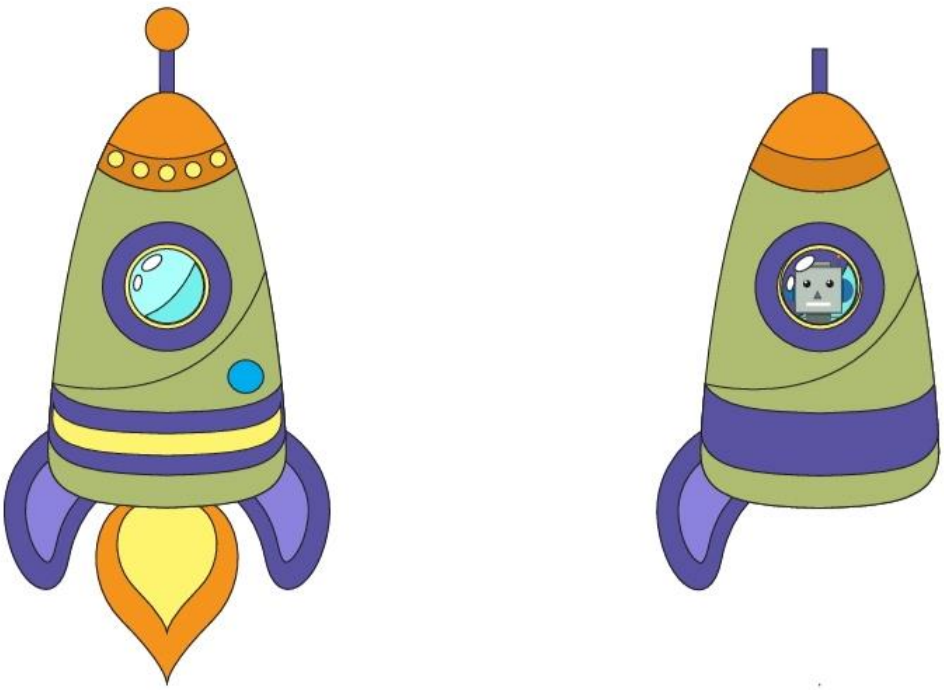

IBIÚNA, 24 DE MAIO DE 2021

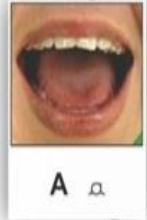

A a

A

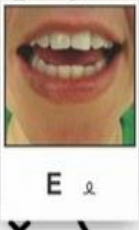

E e

E

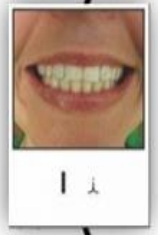

I i

I

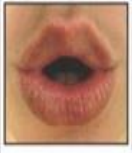

O o

O

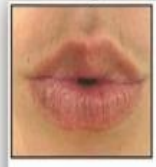

U u

U

IBIÚNA, 24 DE MAIO DE 2021

RECORTE

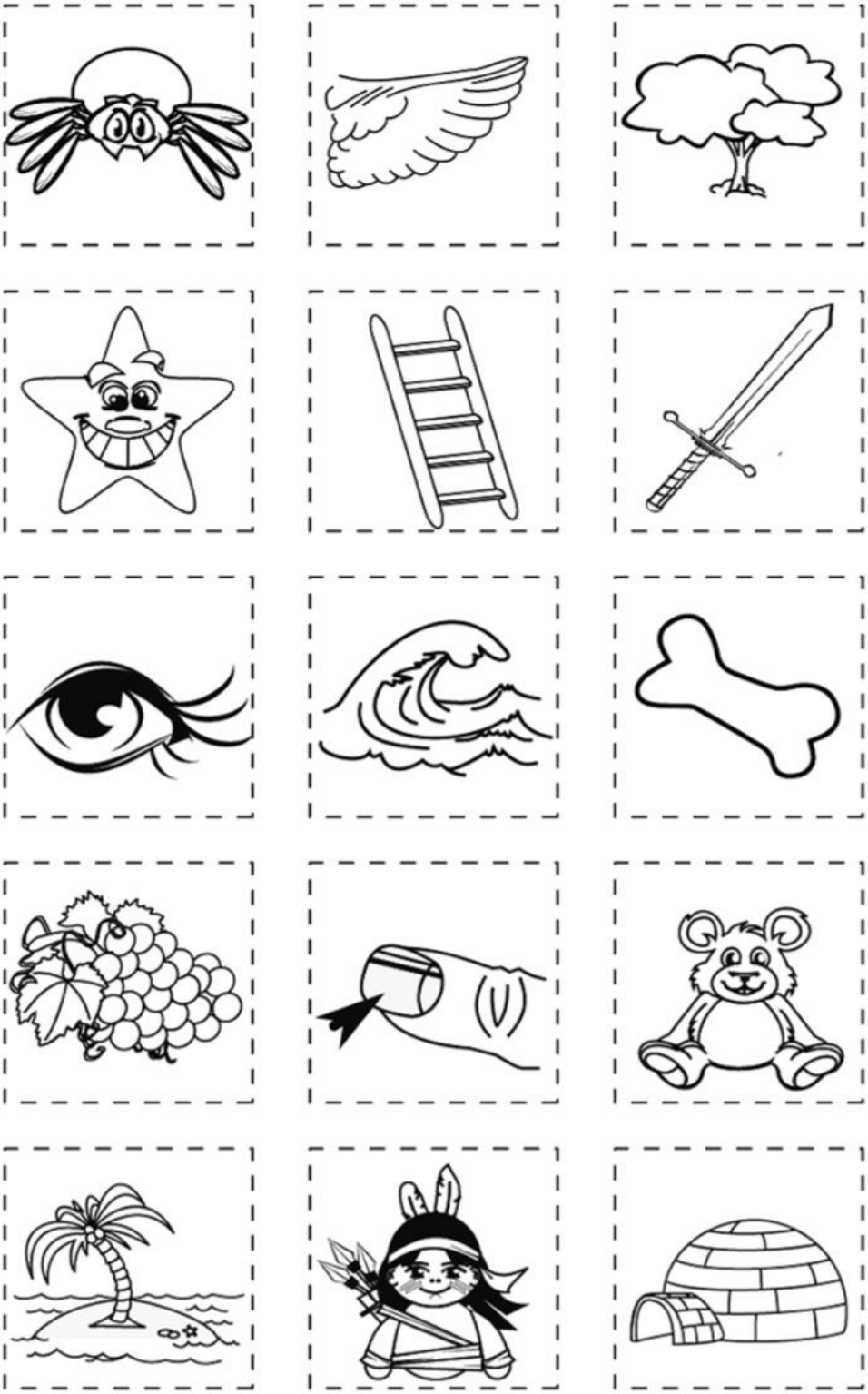

IBIÚNA, 24 DE MAIO DE 2021

Higiene Pessoal

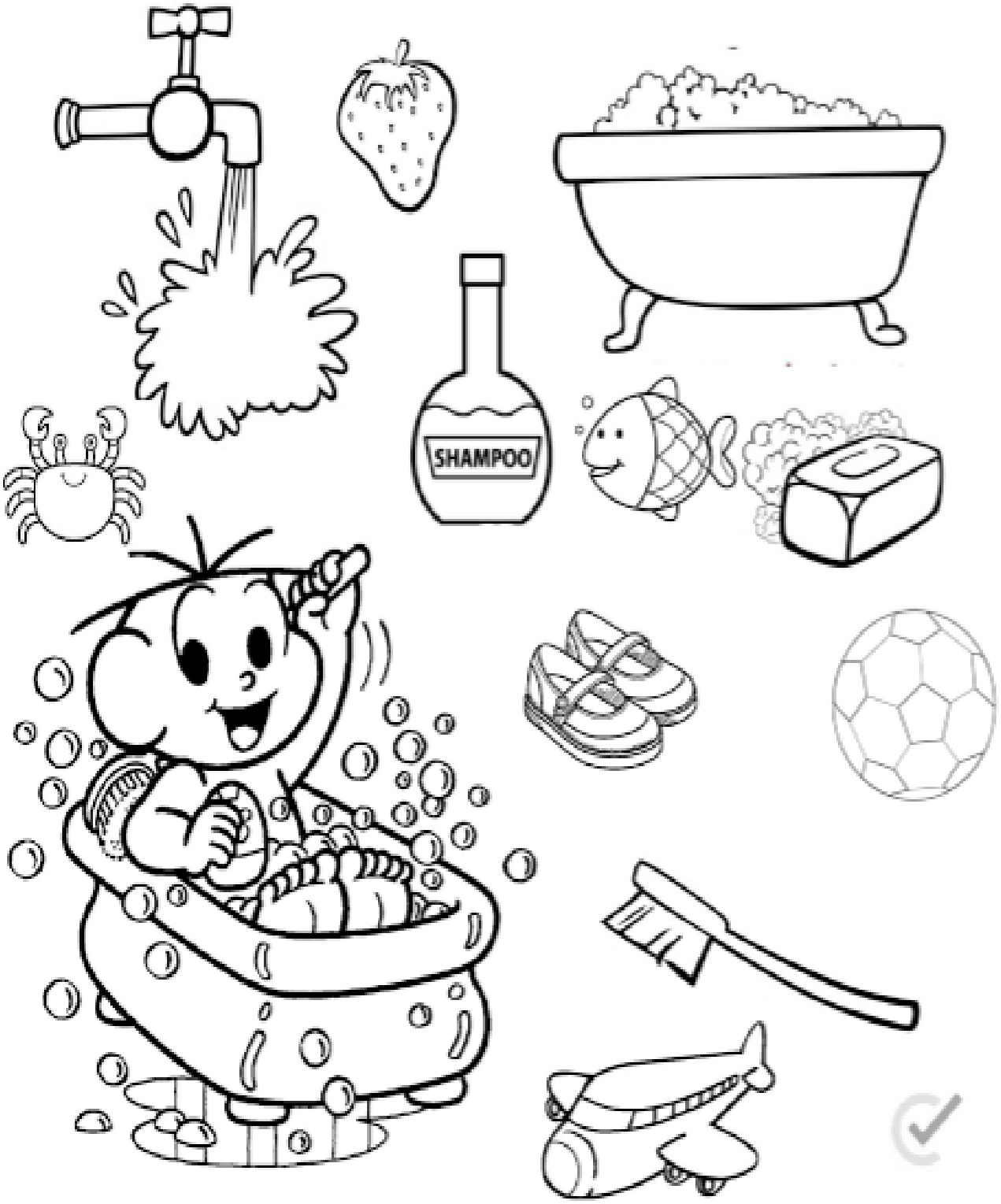

Pinte somente os objetos que o Cebolinha usa quando toma banho.

IBIÚNA, 25 DE MAIO DE 2021

OBSERVE:

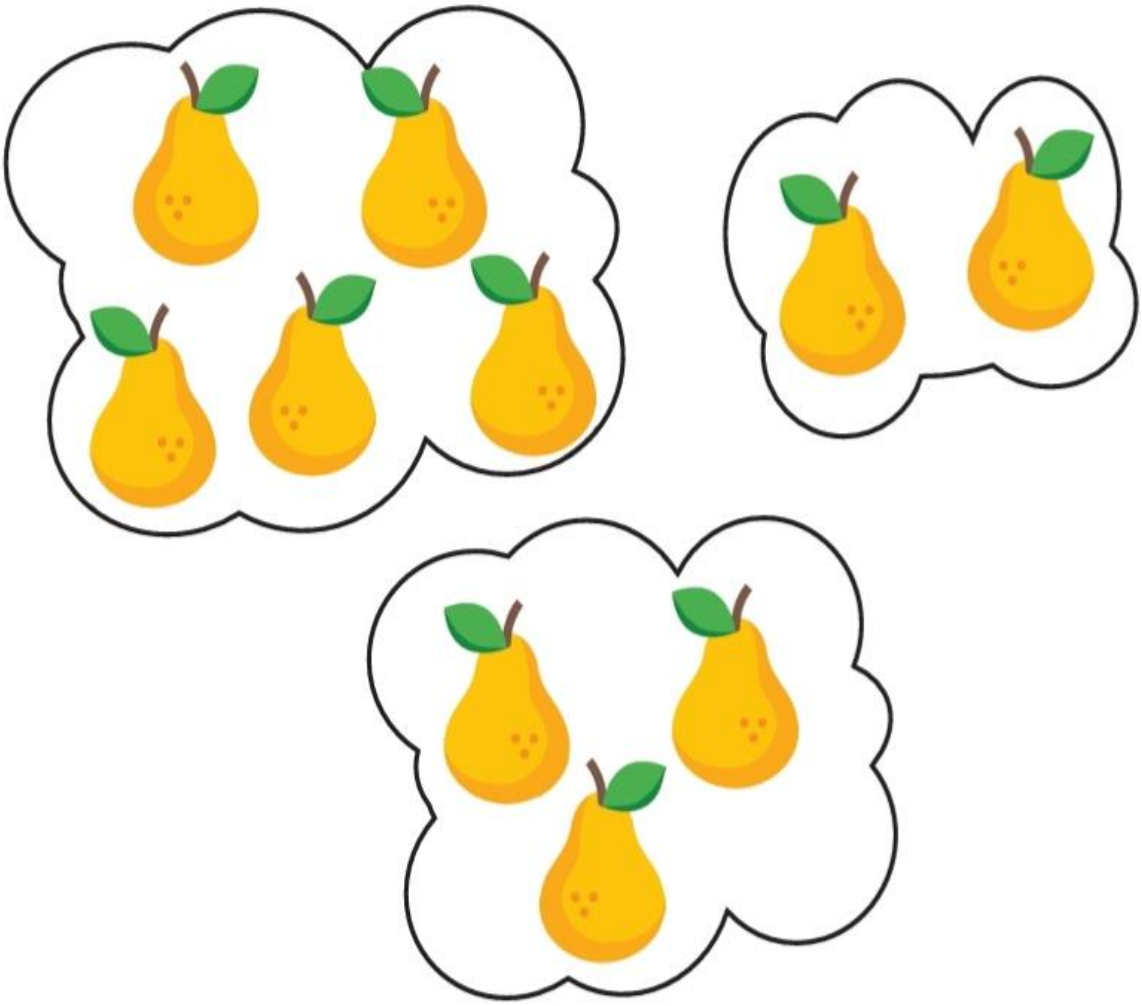

BRENO TINHA 5 PÊRAS. COMEU 3 PÊRAS.

5 menos 2 é igual a 3

Breno ficou com 3 pêras.
Para saber com quantas pêras Breno ficou, fizemos uma conta de subtração.

5 - 2 = 3

$$\begin{array}{r} 5 \\ -\ 2 \\ \hline 3 \end{array}$$

O sinal da SUBTRAÇÃO é ▬

IBIÚNA, 25 DE MAIO DE 2021

2-

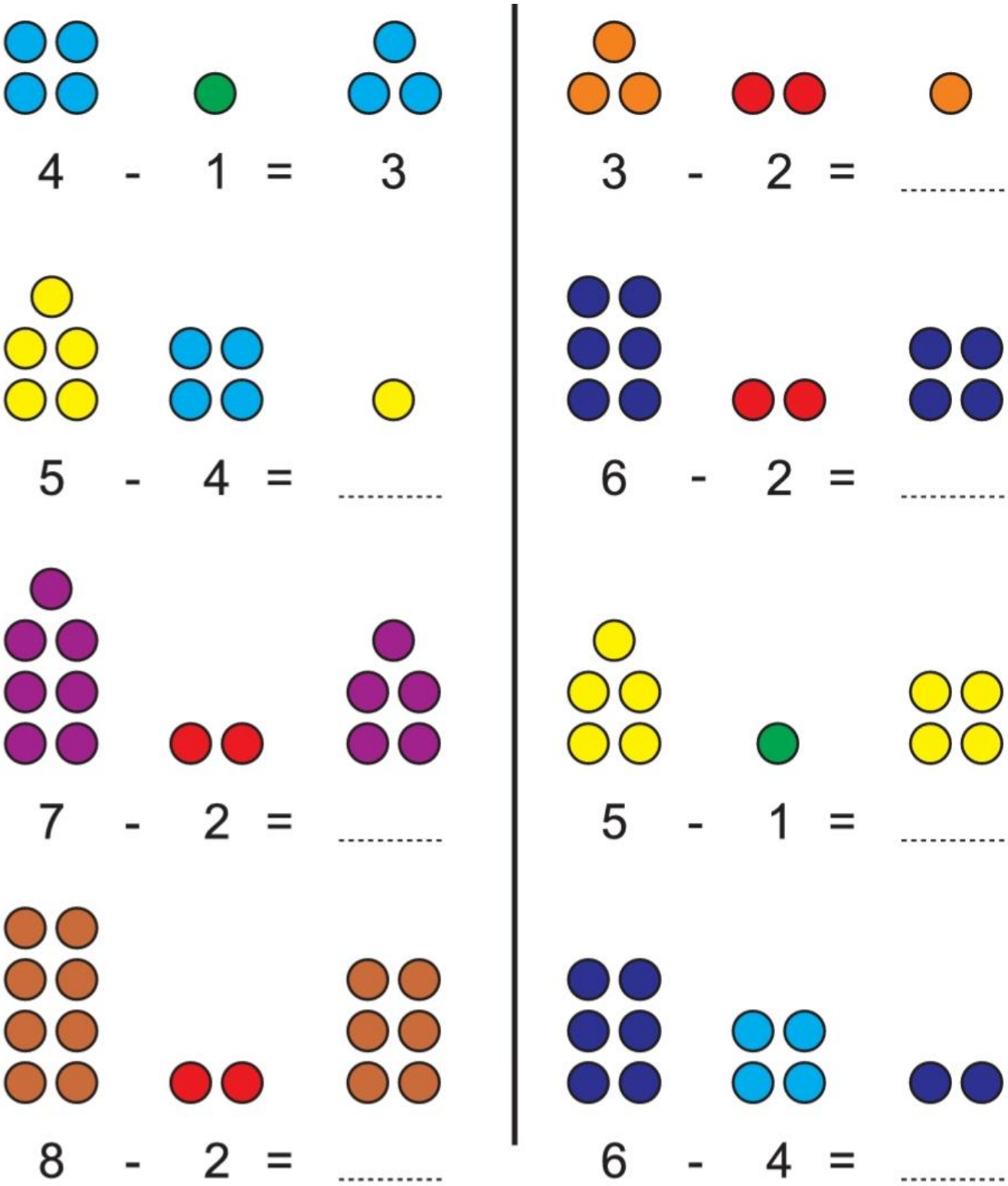

EFETUE AS SUBTRAÇÕES, CONFORME O EXEMPLO:

IBIÚNA, 26 DE MAIO DE 2021

1-

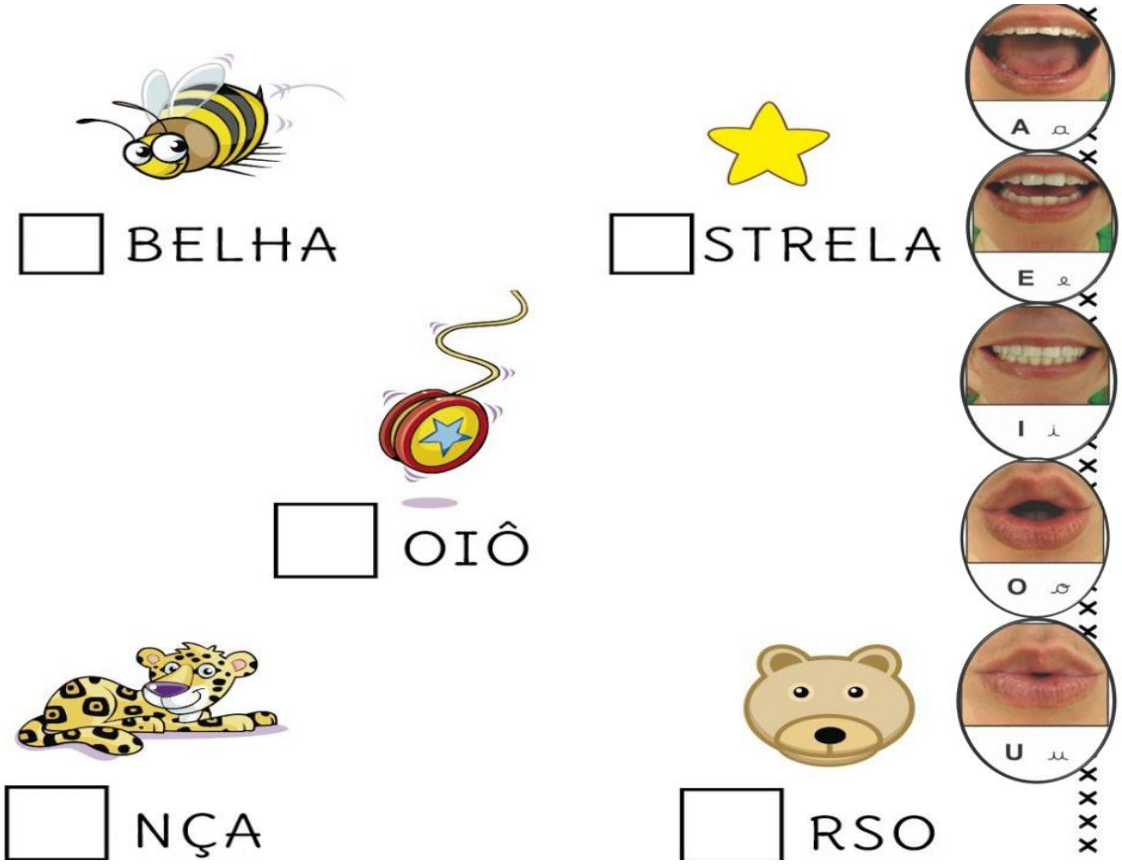

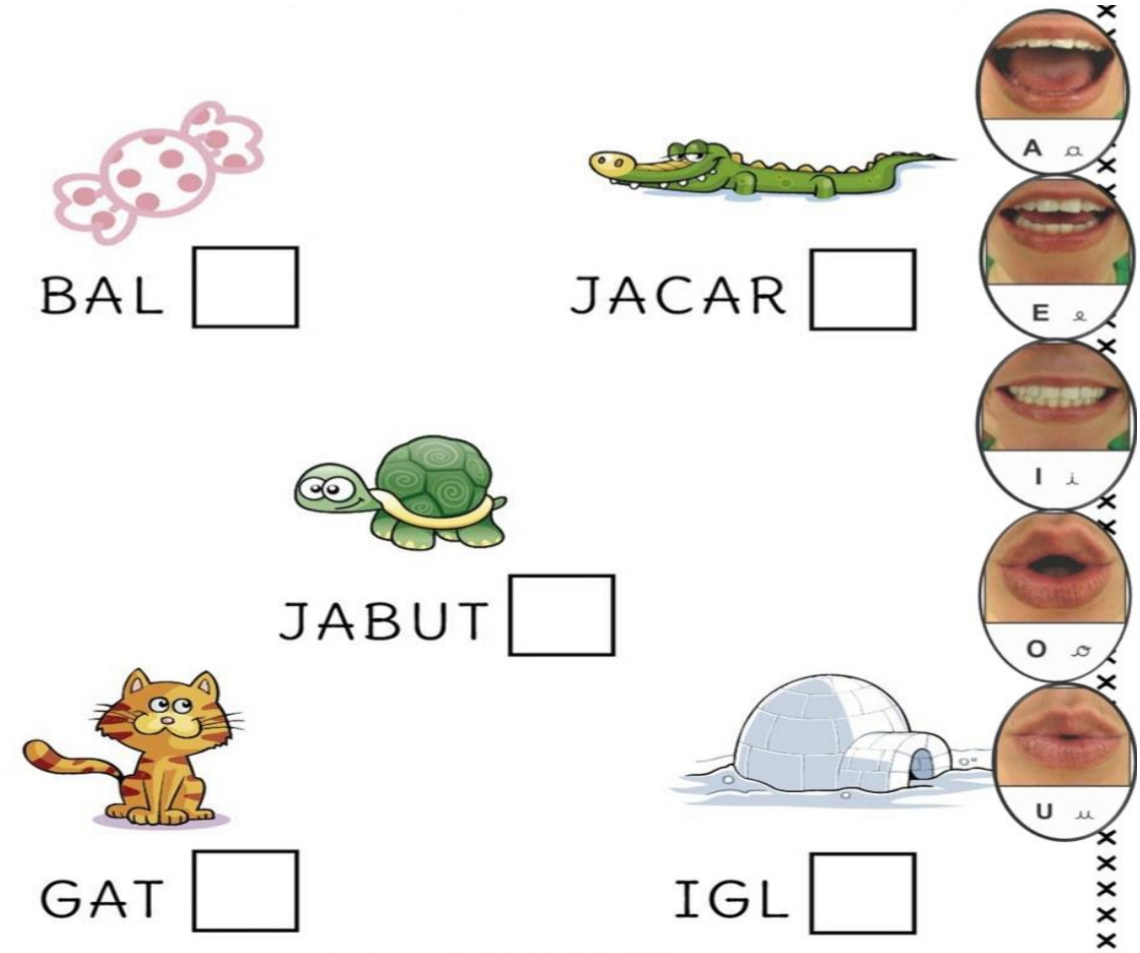

COMPLETE COM AS VOGAIS:

IBIÚNA, 26 DE MAIO DE 2021

2-

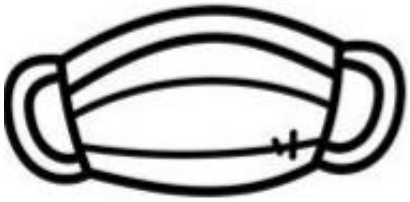

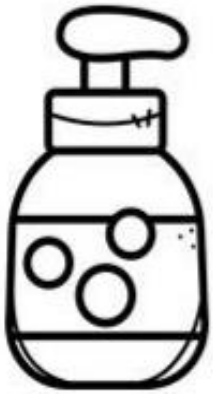

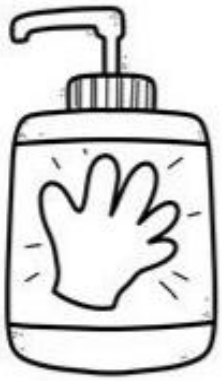

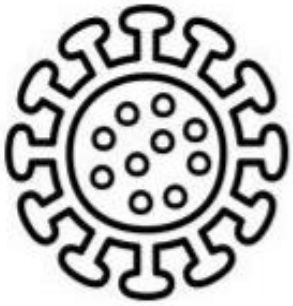

ESCREVA O NOME DAS FIGURAS:

IBIÚNA, 27 DE MAIO DE 2021

1-

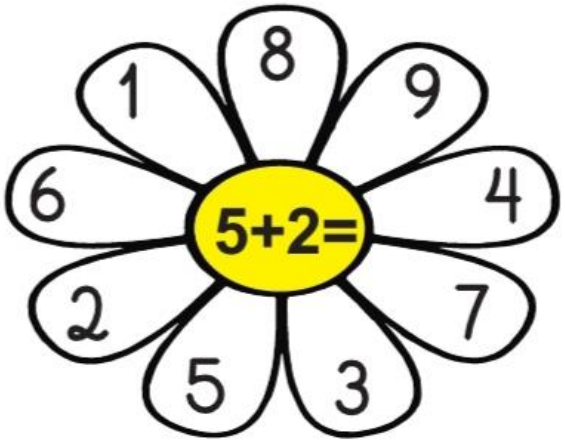

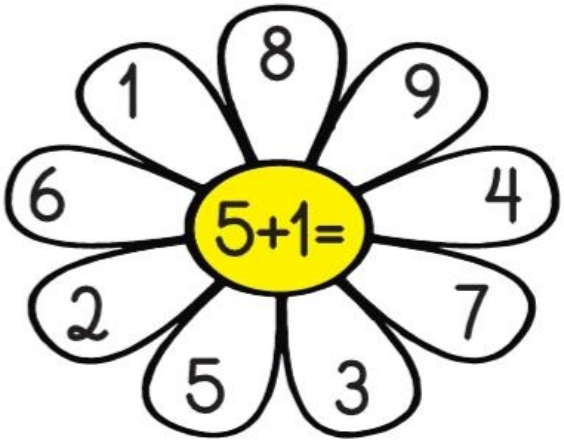

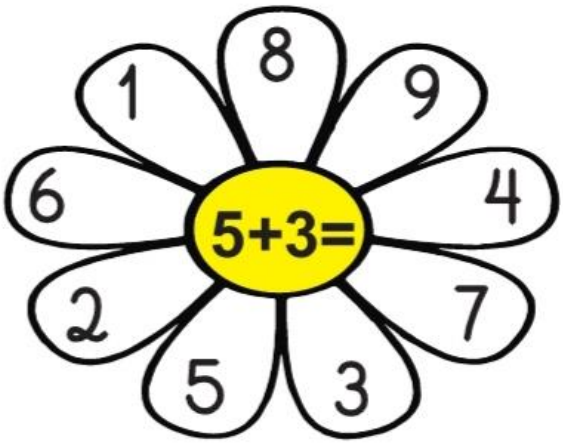

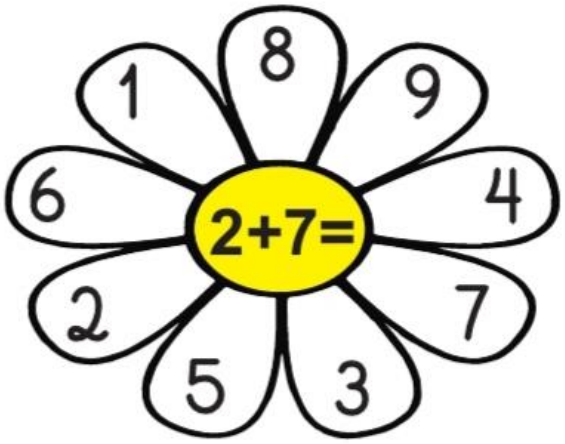

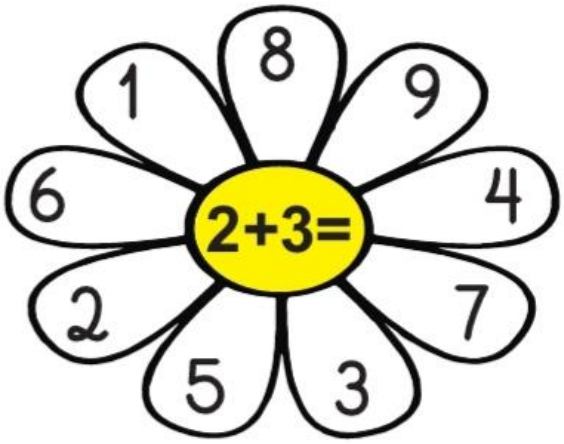

PINTE A PÉTALA DA FLOR QUE CORRESPONDE AO RESULTADO DA ADIÇÃO.

IBIÚNA, 27 DE MAIO DE 2021

2-

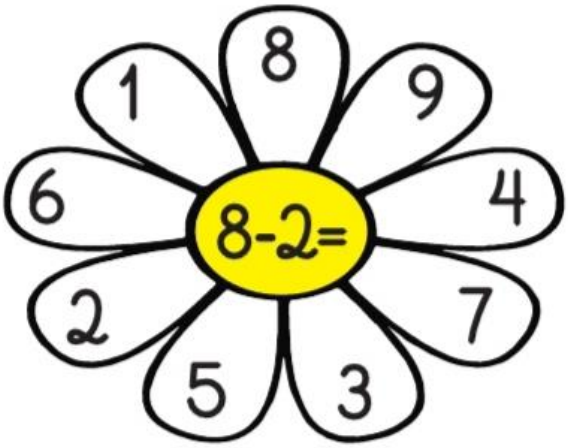

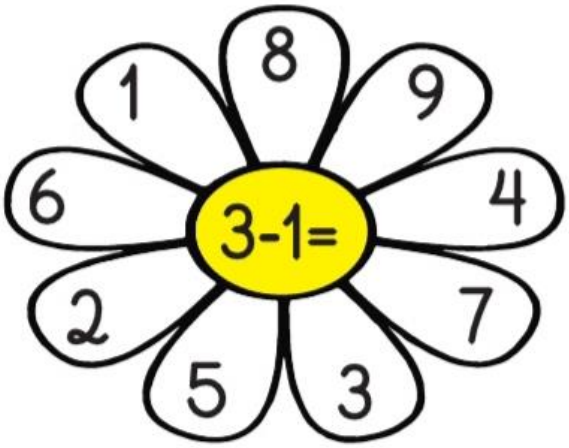

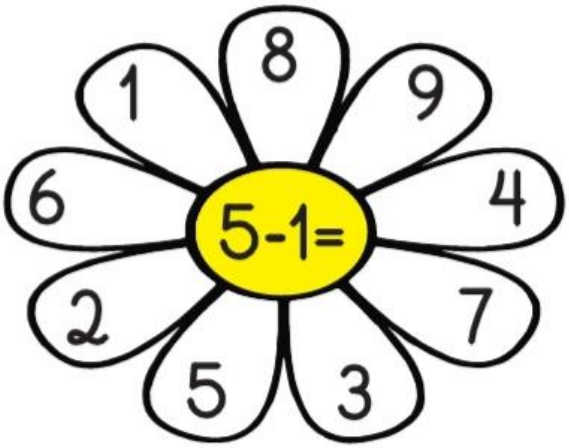

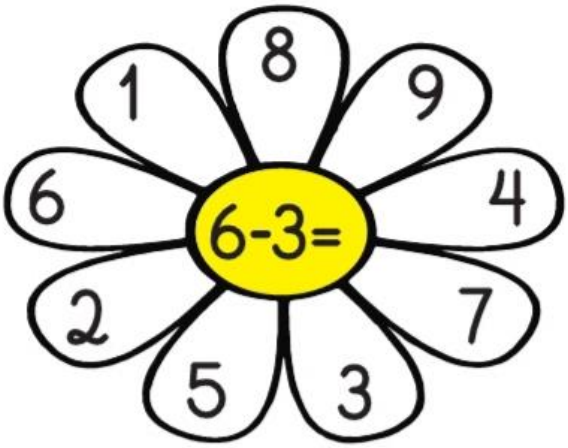

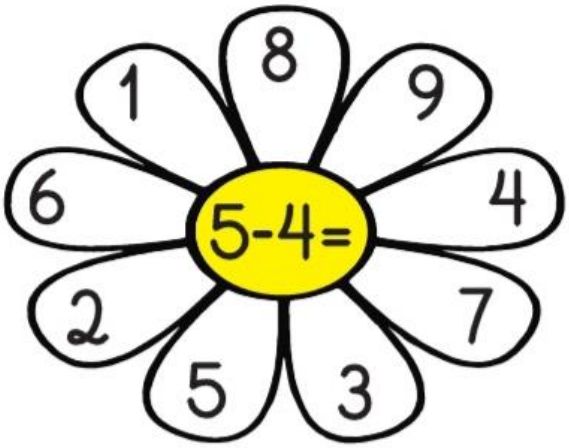

PINTE A PÉTALA DA FLOR QUE CORRESPONDE AO RESULTADO DA SUBTRAÇÃO.

IBIÚNA, 28 DE MAIO DE 2021

ELEFANTE

E

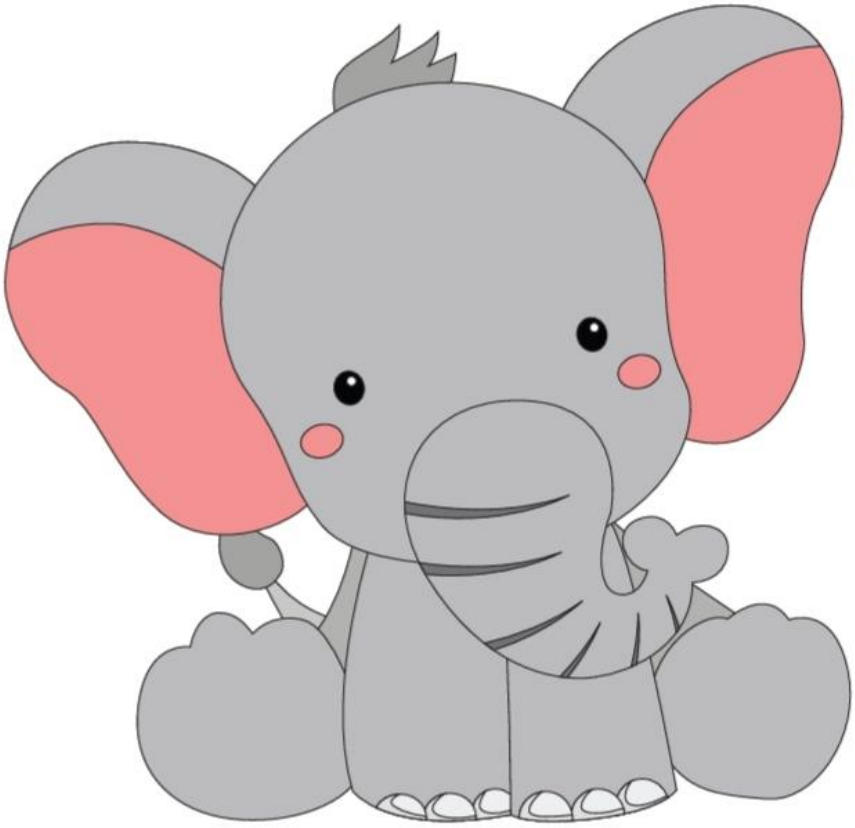

1. JUNTE OS PONTOS PARA ESCREVER <u>ELEFANTE</u>.

ELEFANTE ELEFANTE

ELEFANTE ELEFANTE

ELEFANTE ELEFANTE

IBIÚNA, 28 DE MAIO DE 2021

2.

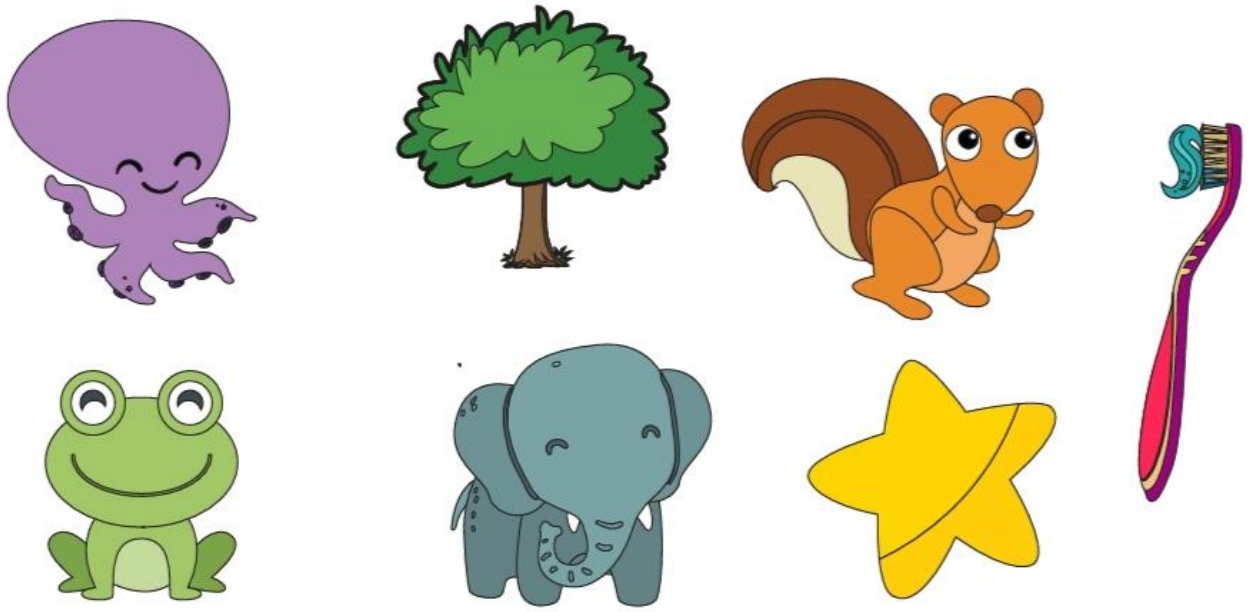

CIRCULE OS DESENHOS QUE COMEÇAM COM A LETRA E.

3.

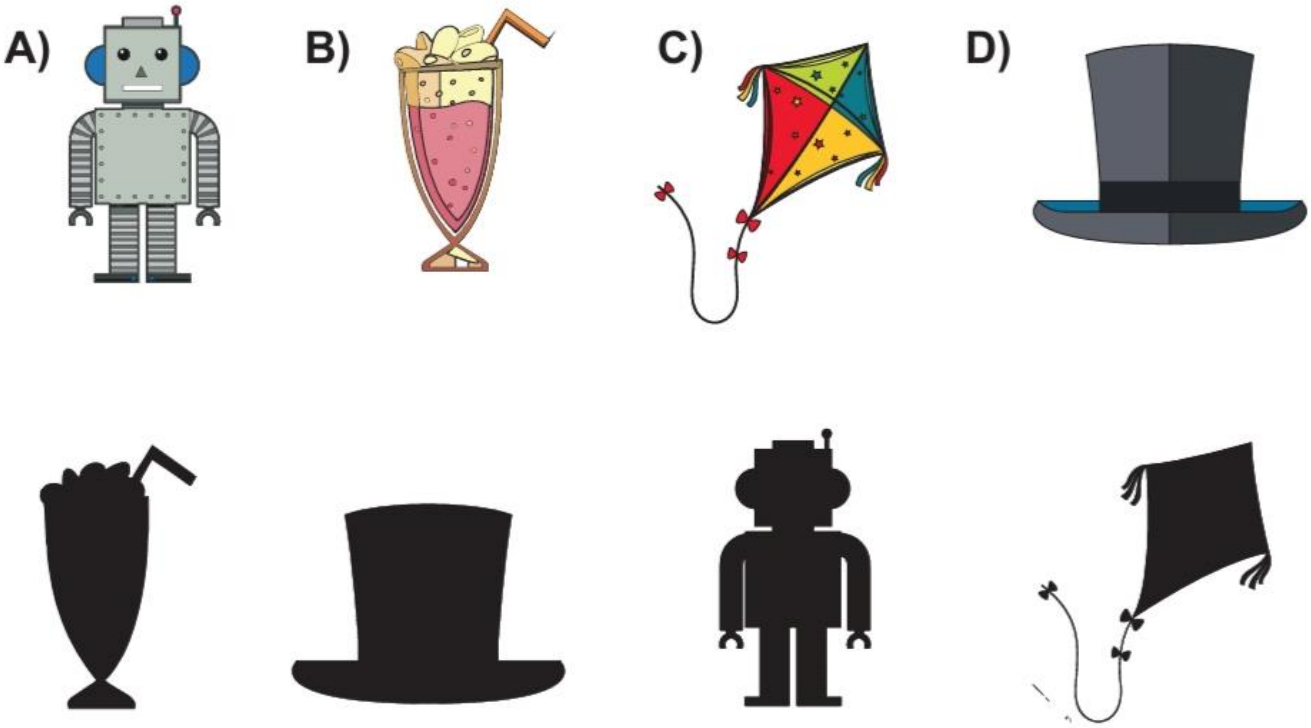

LIGUE CADA DESENHO A SUA SOMBRA.

IBIÚNA, 31 DE MAIO DE 2021

1-

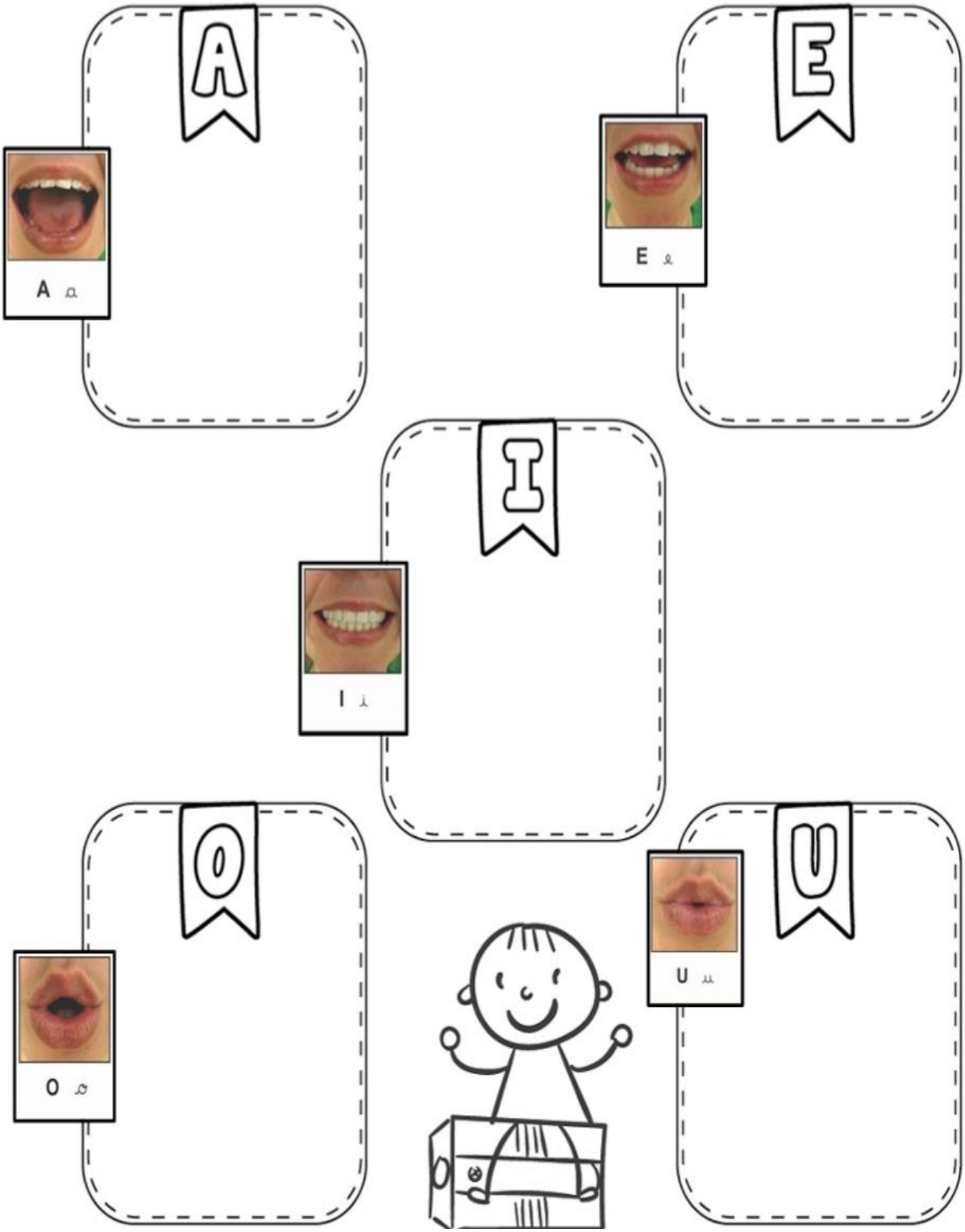

FAÇA UM DESENHO QUE COMECE COM A LETRA:

IBIÚNA, 31 DE MAIO DE 2021

2- RESOLVA AS ADIÇÕES:

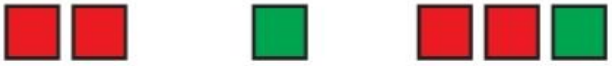

2 + 1 = 3

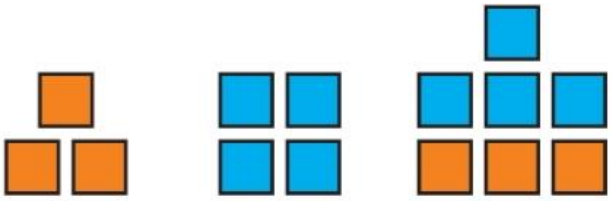

3 + 4 = ...

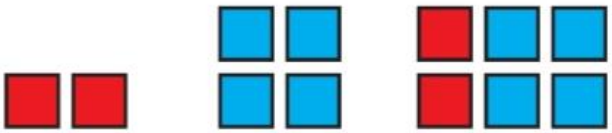

2 + 4 = ...

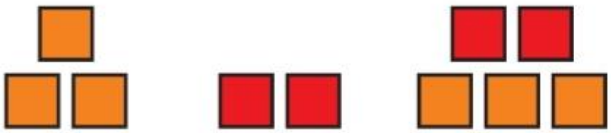

3 + 2 = ...

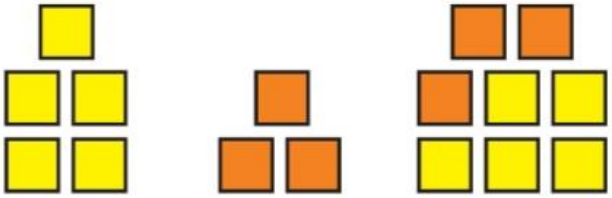

5 + 3 = ...

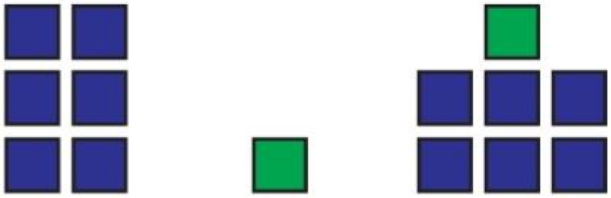

6 + 1 = ...

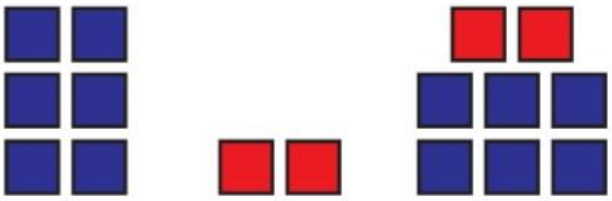

6 + 2 = ...

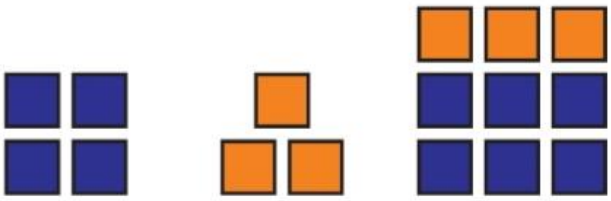

6 + 3 = ...

REFERÊNCIAS

ATIVIDADES RETIRADAS DESSAS FONTES

@atividadesanosiniciais

Materiaispdg.blogspost.com

Notebookdaprof.blogspot.com

www.mestredosaber.com.br

PDF – apostila de atividades ABC21

PDF- apostila de matemática- alfabetinho ABC -atividades para alfabetização