APOSTILA Nº 13

"E.M UBIRAJARA PEDROSO DOMINGUES"

ATIVIDADES REFERENTE AOS DIAS 18/10 À 29/10/2021

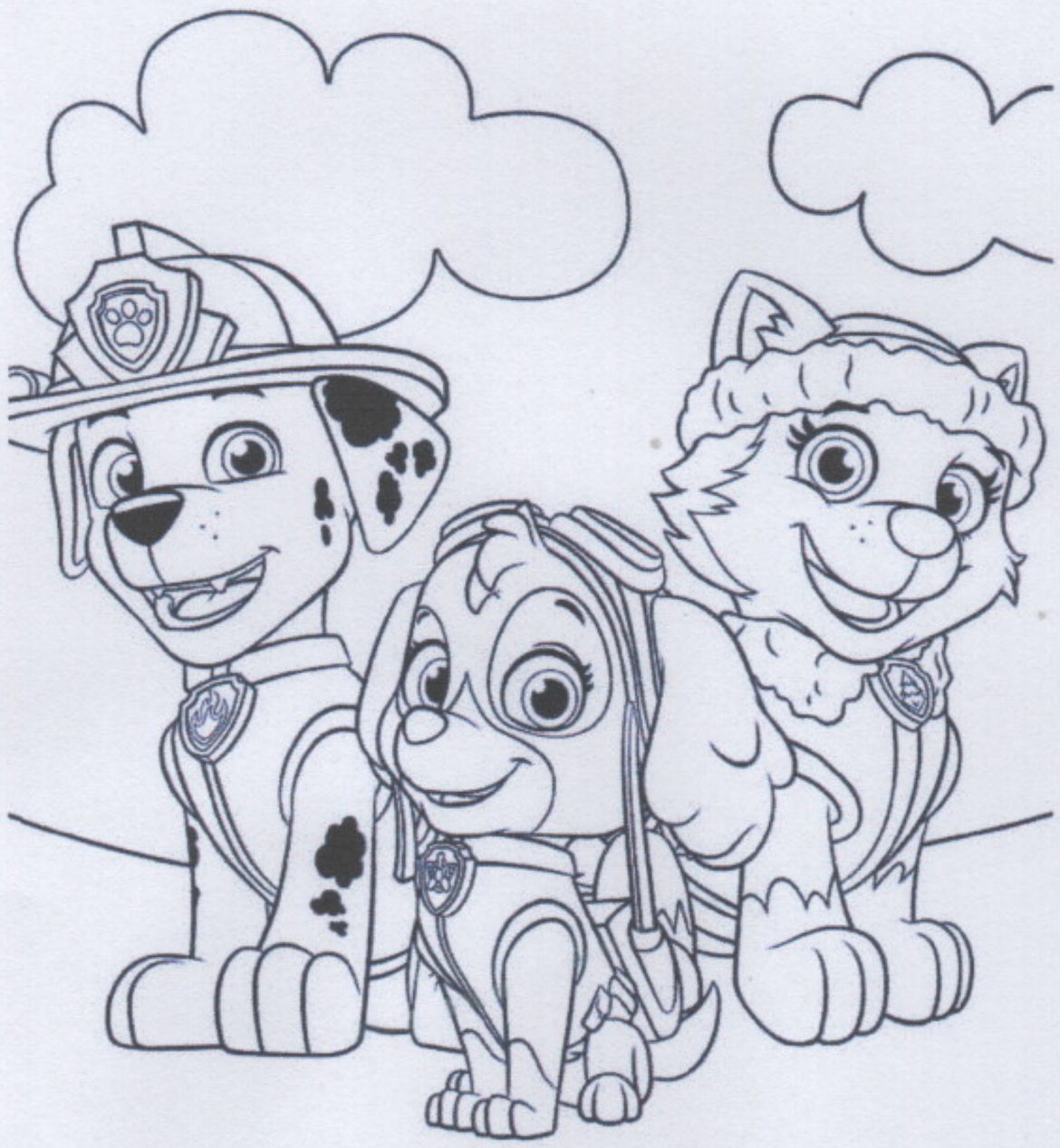

ALUNO(a):_____

DATA DE DEVOLUÇÃO 08/11/2021 SEGUNDA-FEIRA

PROFESSORA: MARCELA JUNI

2 ANO

ATIVIDADES PARA O DIA 18/10/2021

DIA DA SEMANA:_____

NOME:_____

LÍNGUA PORTUGUESA

PINTE CADA SÍLABA DAS PALAVRAS COM UMA COR DIFERENTE:

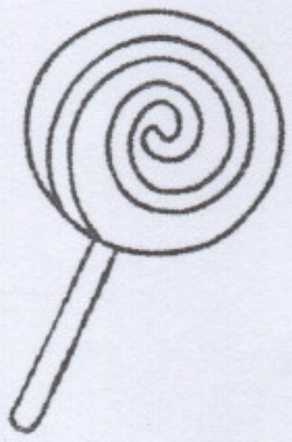

PIRULITO

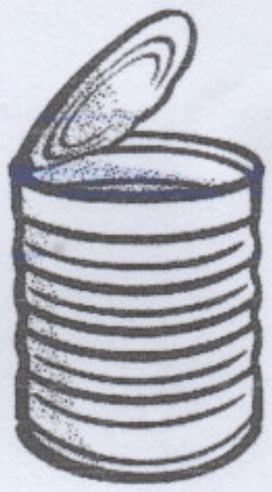

LATA

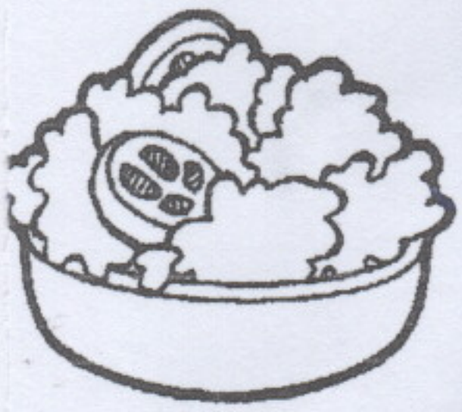

SALADA

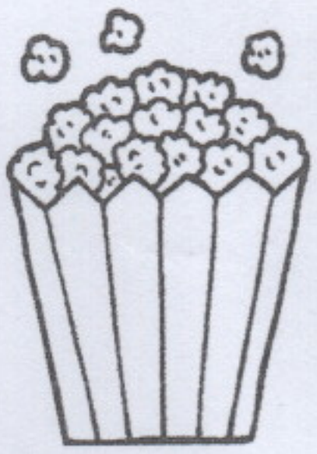

PIPOCA

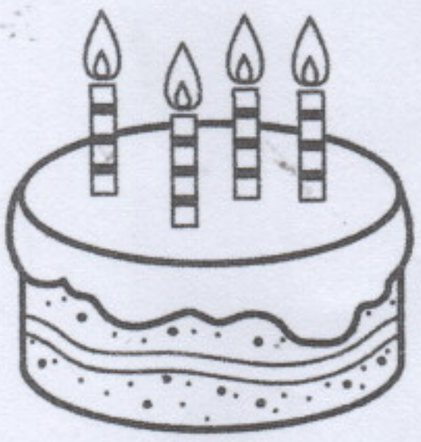

BOLO

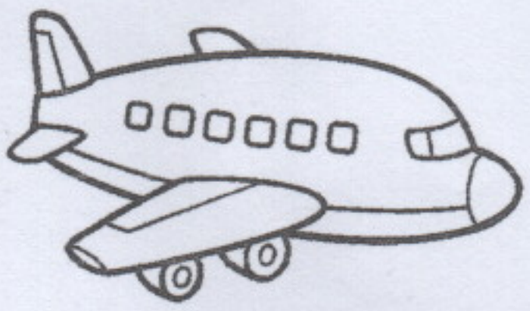

AVIÃO

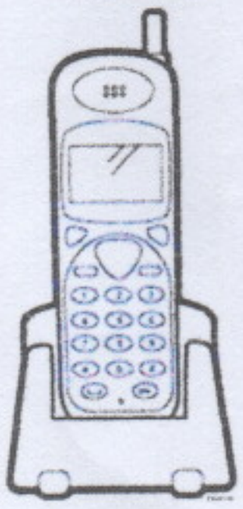

TELEFONE

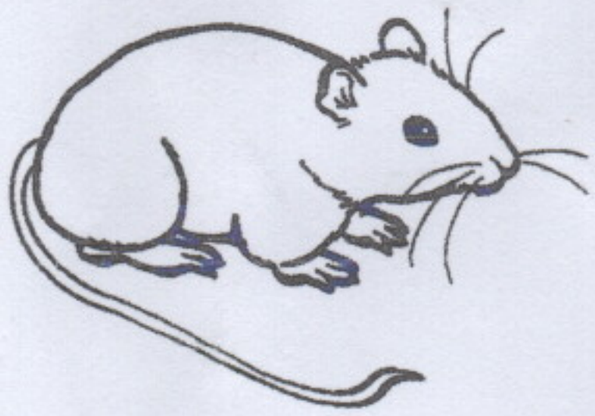

RATO

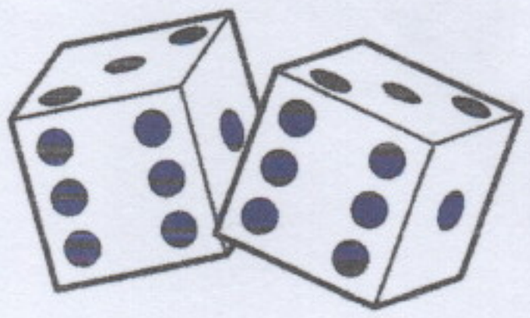

DADO

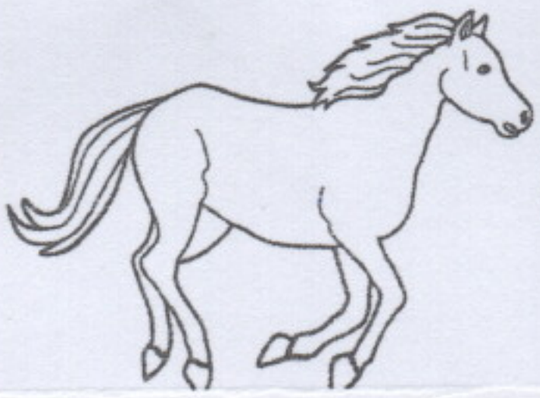

CAVALO

ATIVIDADES PARA O DIA 18/10/2021

DIA DA SEMANA:_____

NOME:_____

GEOGRAFIA

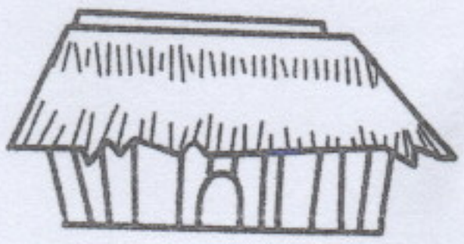

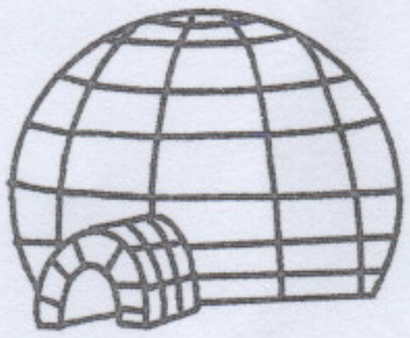

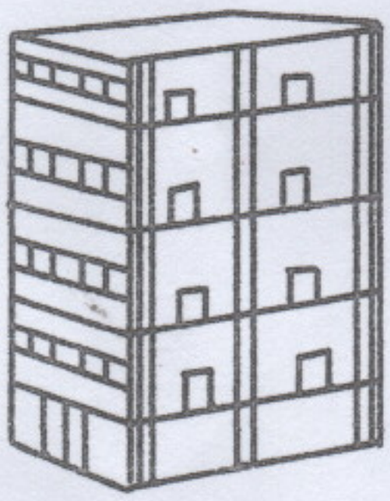

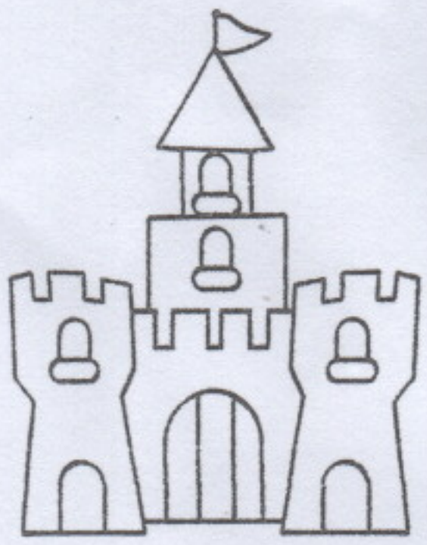

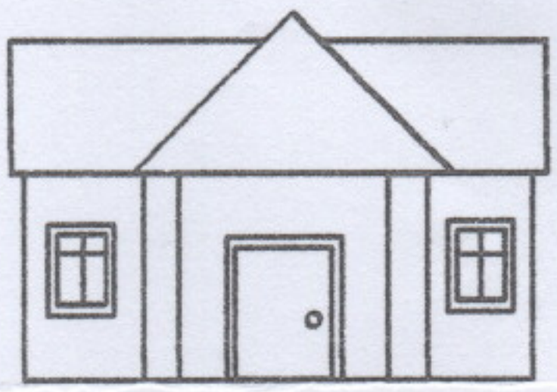

LIGUE CADA MORADIA AO SEU NOME.

- APARTAMENTO
- CASA
- OCA
- IGLU
- CASTELO

ATIVIDADES PARA O DIA 19/10/2021

DIA DA SEMANA:_____

NOME:_____

LÍNGUA PORTUGUESA

GALINHA CHOCA
COMEU MINHOCA
SAIU PULANDO
QUE NEM PIPOCA.

1.

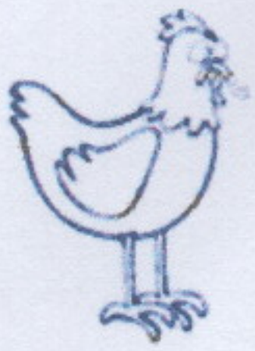

PROCURE NO TEXTO O NOME DA FIGURA ABAIXO, CIRCULE E DEPOIS ESCREVA NO ESPAÇO:

☐ ☐ ☐ ☐ ☐ ☐ ☐

2.CIRCULE O NOME DA FIGURA ACIMA:

minhoca pipoca galinha

galinha pulando comeu

3.

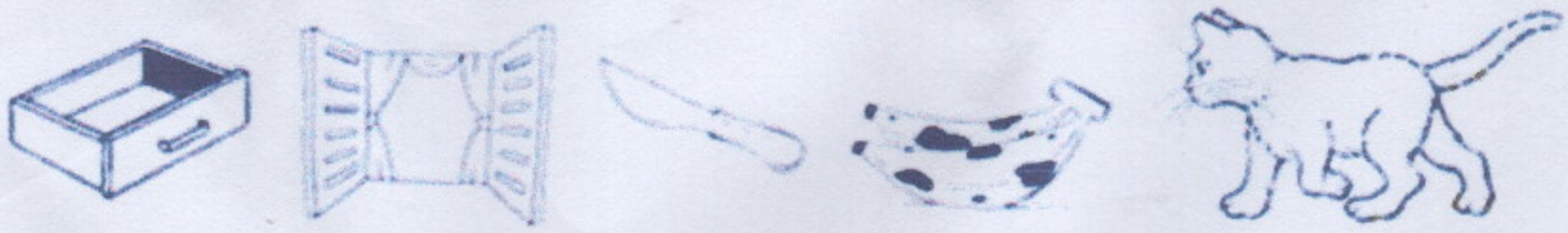

PINTE AS FIGURAS QUE COMEÇAM COM O MESMO SOM DA FIGURA DA ATIVIDADE NÚMERO 1:

4.COMPLETE A PARLENDA:

GALINHA CHOCA
COMEU _____
SAIU PULANDO
QUE NEM _____

ATIVIDADES PARA O DIA 19/10/2021

DIA DA SEMANA:_____

NOME:_____

MATEMÁTICA

1.

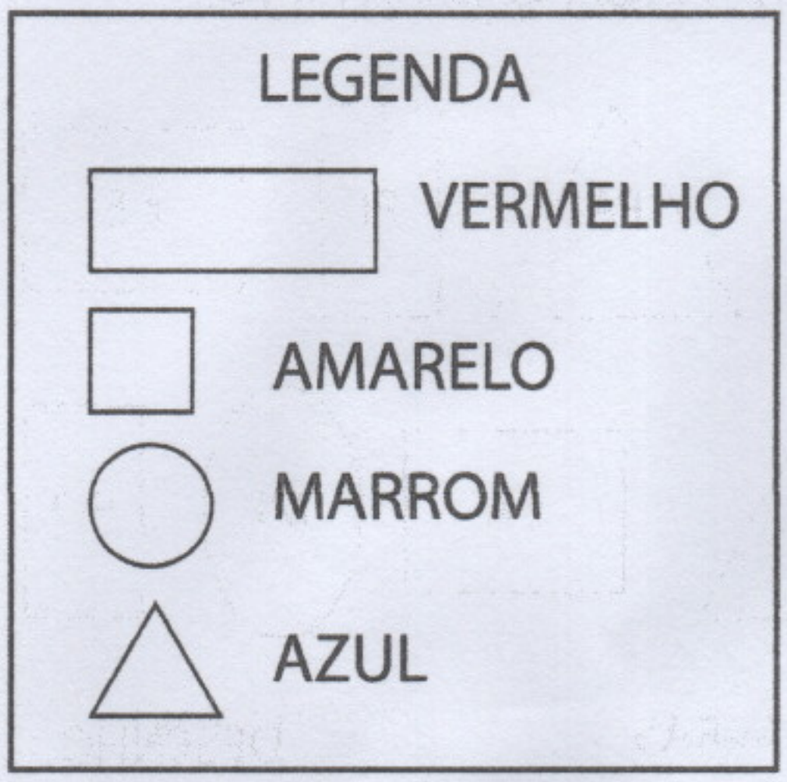

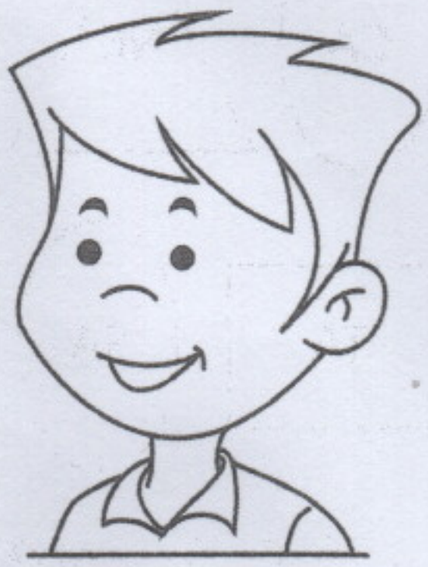

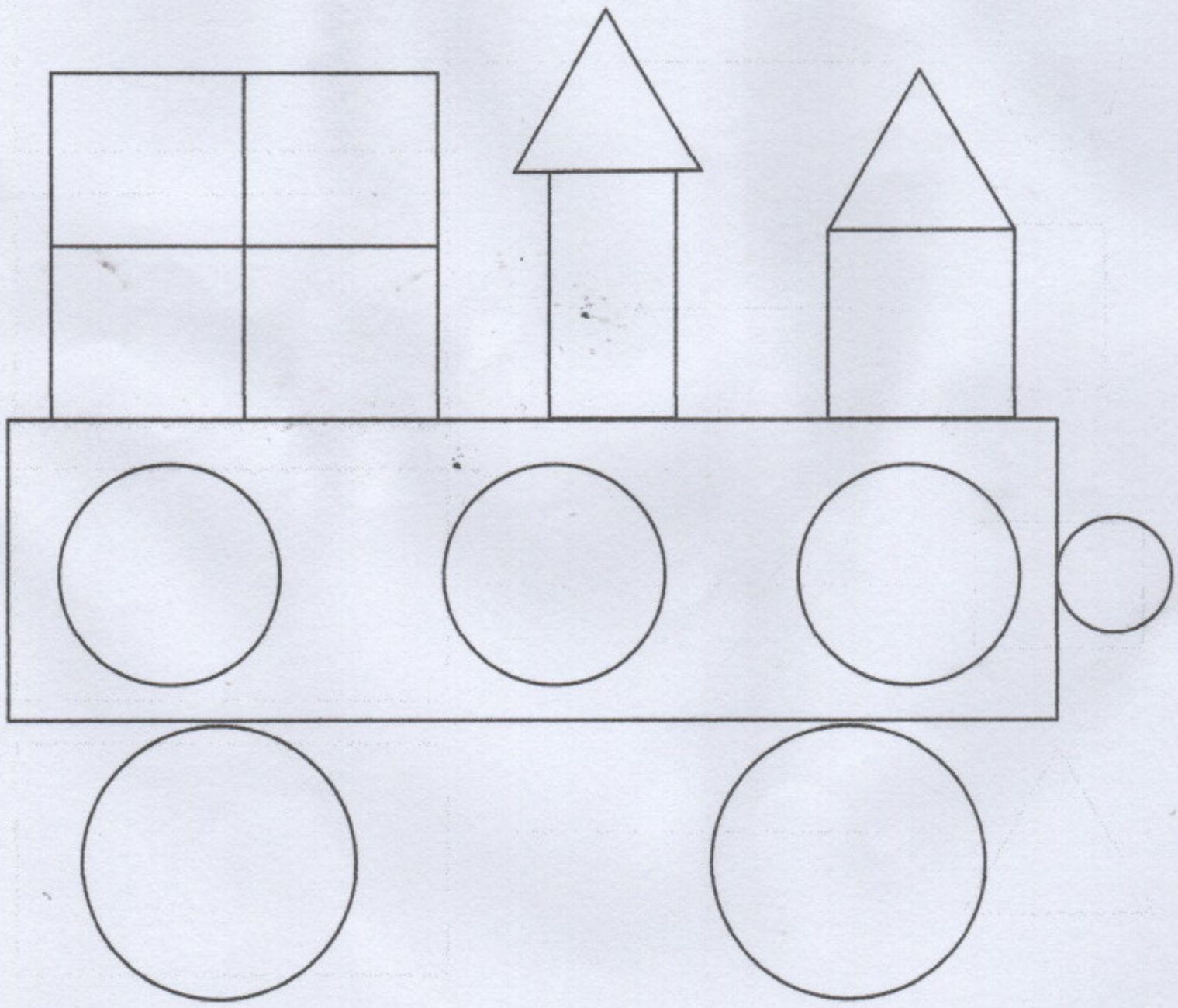

PINTE O DESENHO CONFORME A LEGENDA:

ATIVIDADES PARA O DIA 20/10/2021

DIA DA SEMANA:_____

NOME:_____

MATEMÁTICA

MARCANDO QUANTIDADES

1. Pinte a quantidade indicada de tijolos.

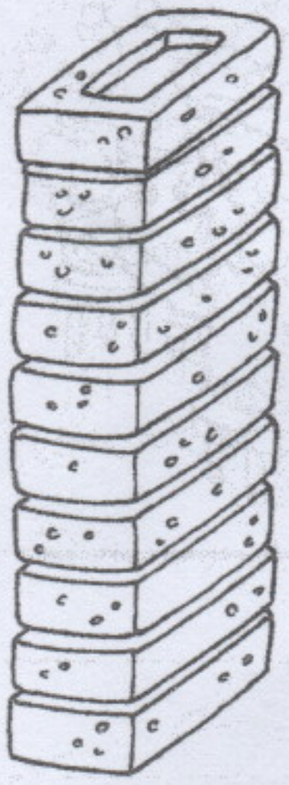

6 TIJOLOS

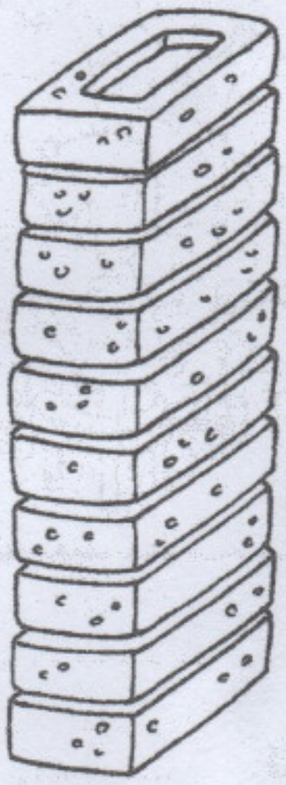

8 TIJOLOS

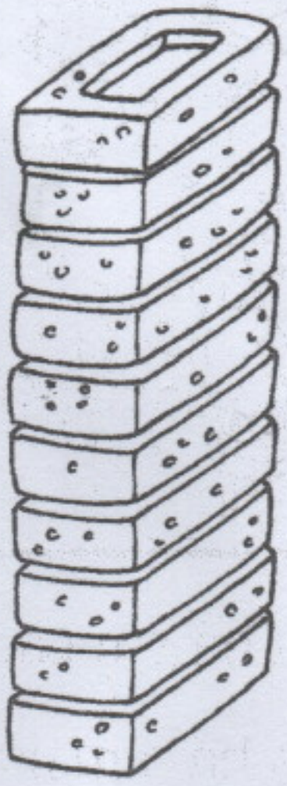

9 TIJOLOS

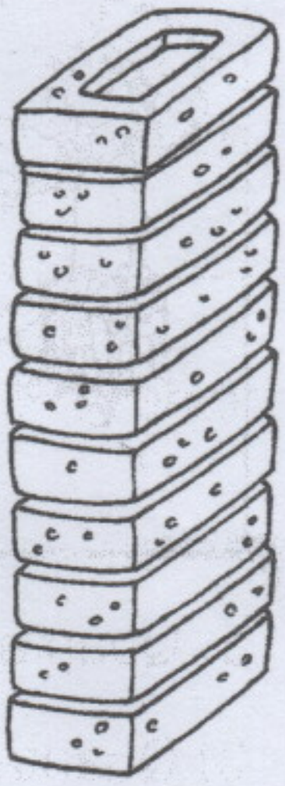

5 TIJOLOS

2. Pinte a quantidade indicada de velas.

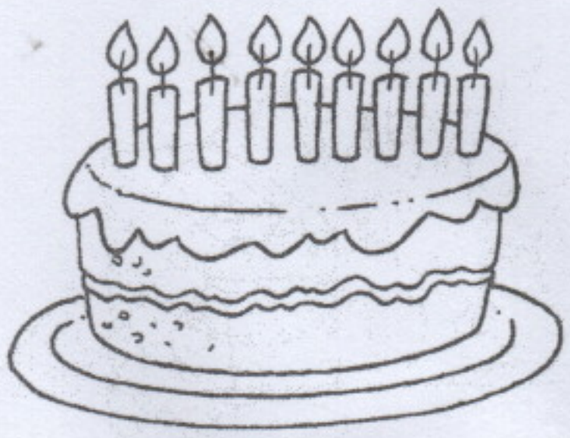

7 VELAS

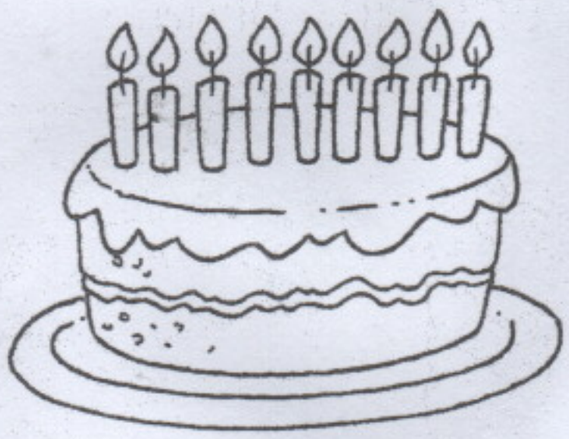

8 VELAS

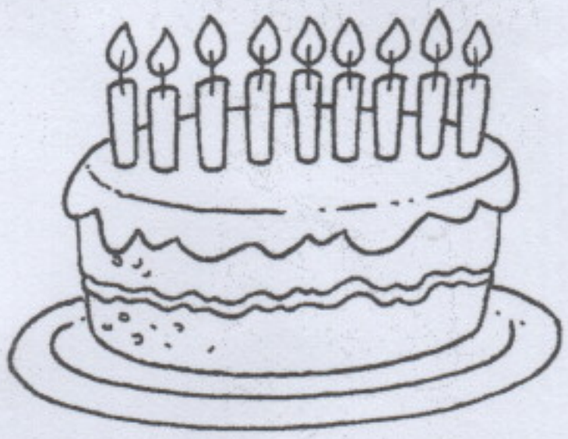

5 VELAS

3.

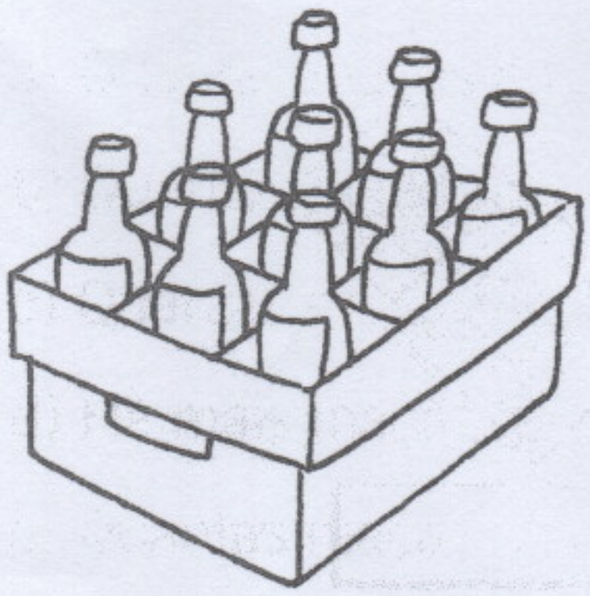

Observe esta caixa.

a) Quantas garrafas há na caixa? _____

b) Pinte 3 garrafas de verde, 3 de amarelo e 3 de vermelho.

ATIVIDADES PARA O DIA 20/10/2021

DIA DA SEMANA:_____

NOME:_____

LÍNGUA PORTUGUESA

COMPLETE AS PALAVRAS COM AS VOGAIS:

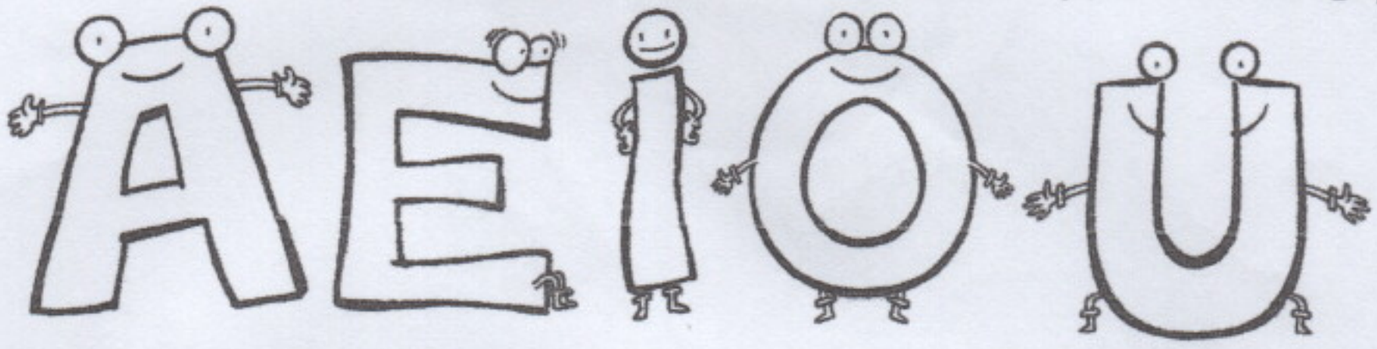

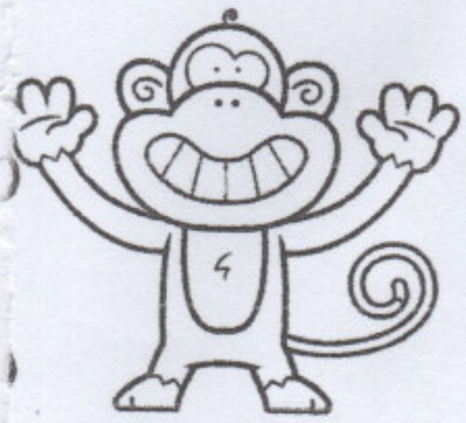

M_C_C_

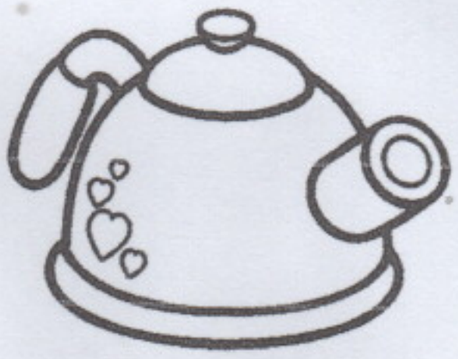

B_L_

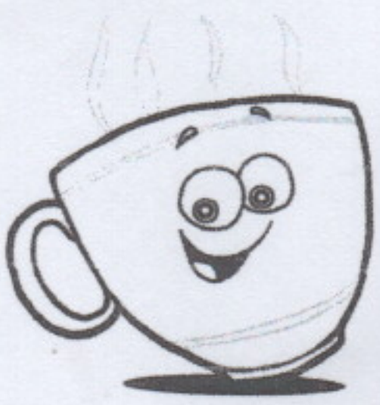

X_C_R_

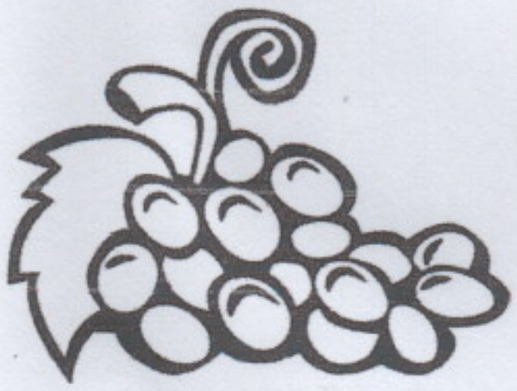

_V_

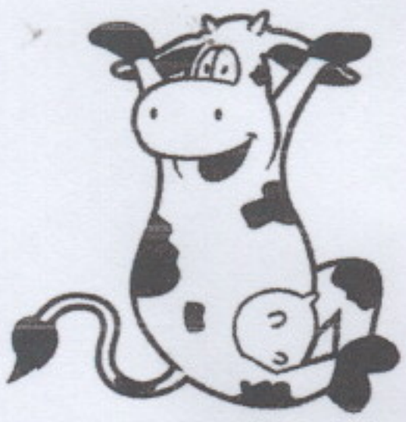

V_C_

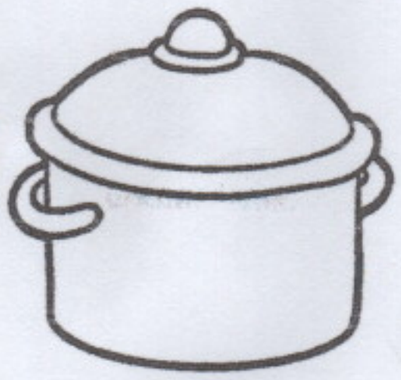

P_N_L_

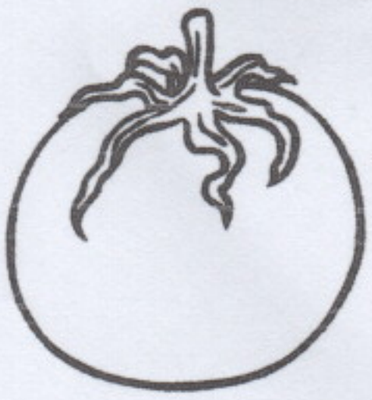

T_M_T_

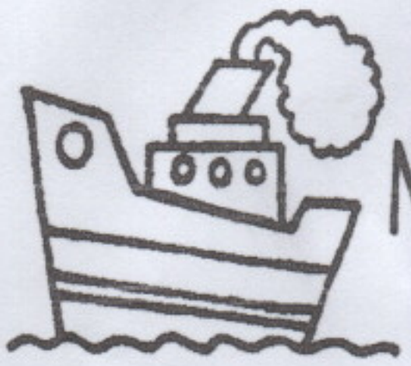

N_V_ _

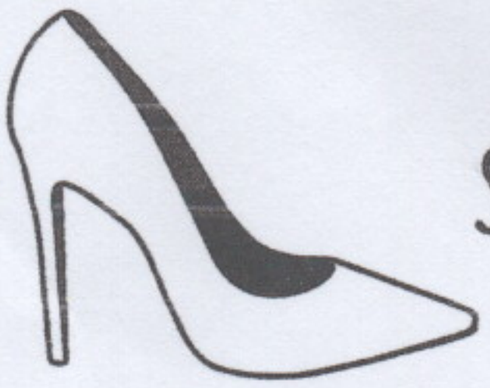

S_P_T_

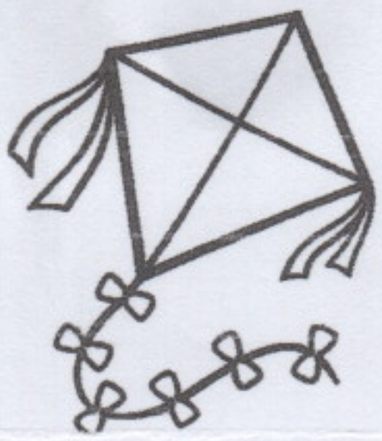

P_P_

ATIVIDADES PARA O DIA 21/10/2021

DIA DA SEMANA:_____

NOME:_____

MATEMÁTICA

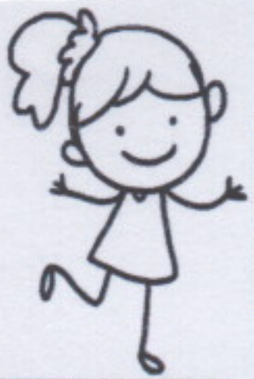

VAMOS SOMAR

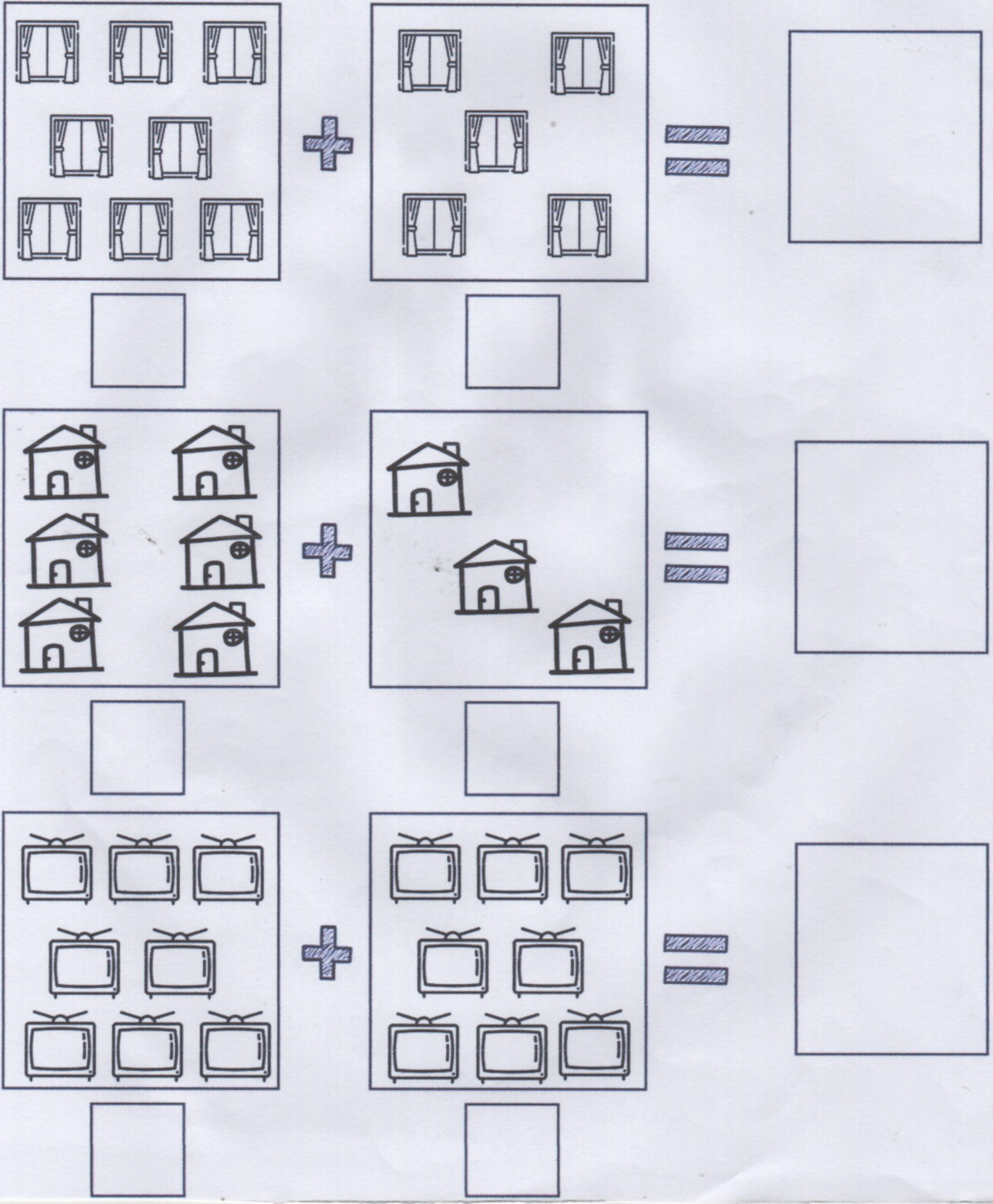

ATIVIDADES PARA O DIA 21/10/2021

DIA DA SEMANA:_____

NOME:_____

CIÊNCIAS

AINDA SOBRE SERES VIVOS E NÃO VIVOS

1.

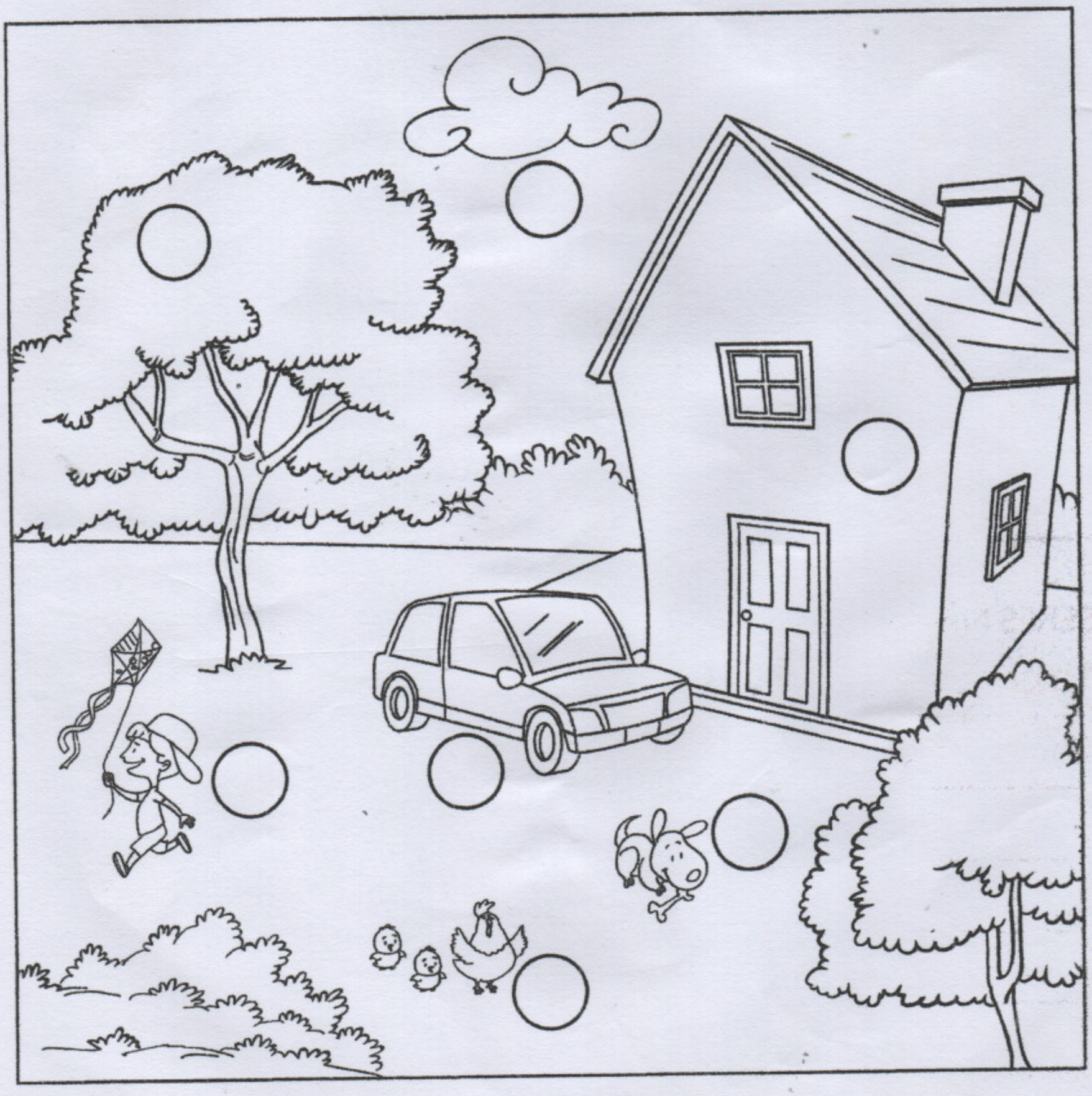

NUMERE CORRETAMENTE OS SERES NÃO VIVOS E VIVOS DE ACORDO COM A LEGENDA:

(1) SERES NÃO VIVOS	(2) SERES VIVOS

ATIVIDADES PARA O DIA 22/10/2021

DIA DA SEMANA:_____

NOME:_____

MATEMÁTICA

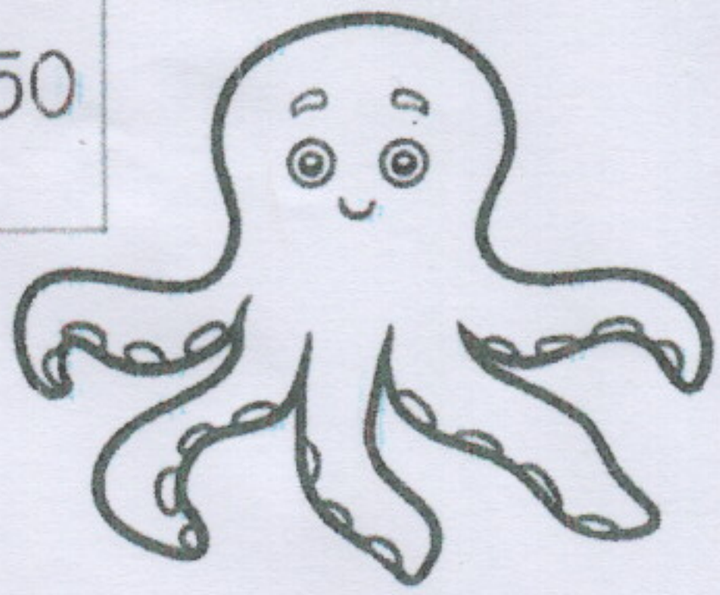

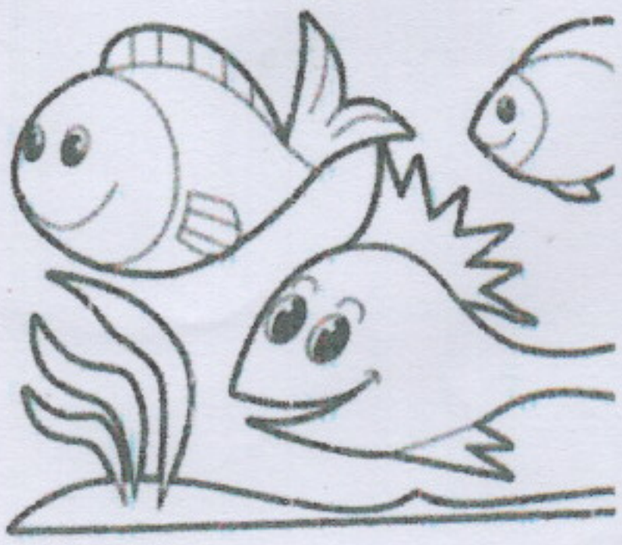

ESCREVA OS NÚMEROS ATÉ 50:

0	1	2						
10								
20								
30								
40								
50								

ATIVIDADES PARA O DIA 22/10/2021

DIA DA SEMANA:_____

NOME:_____

CIÊNCIAS

2.

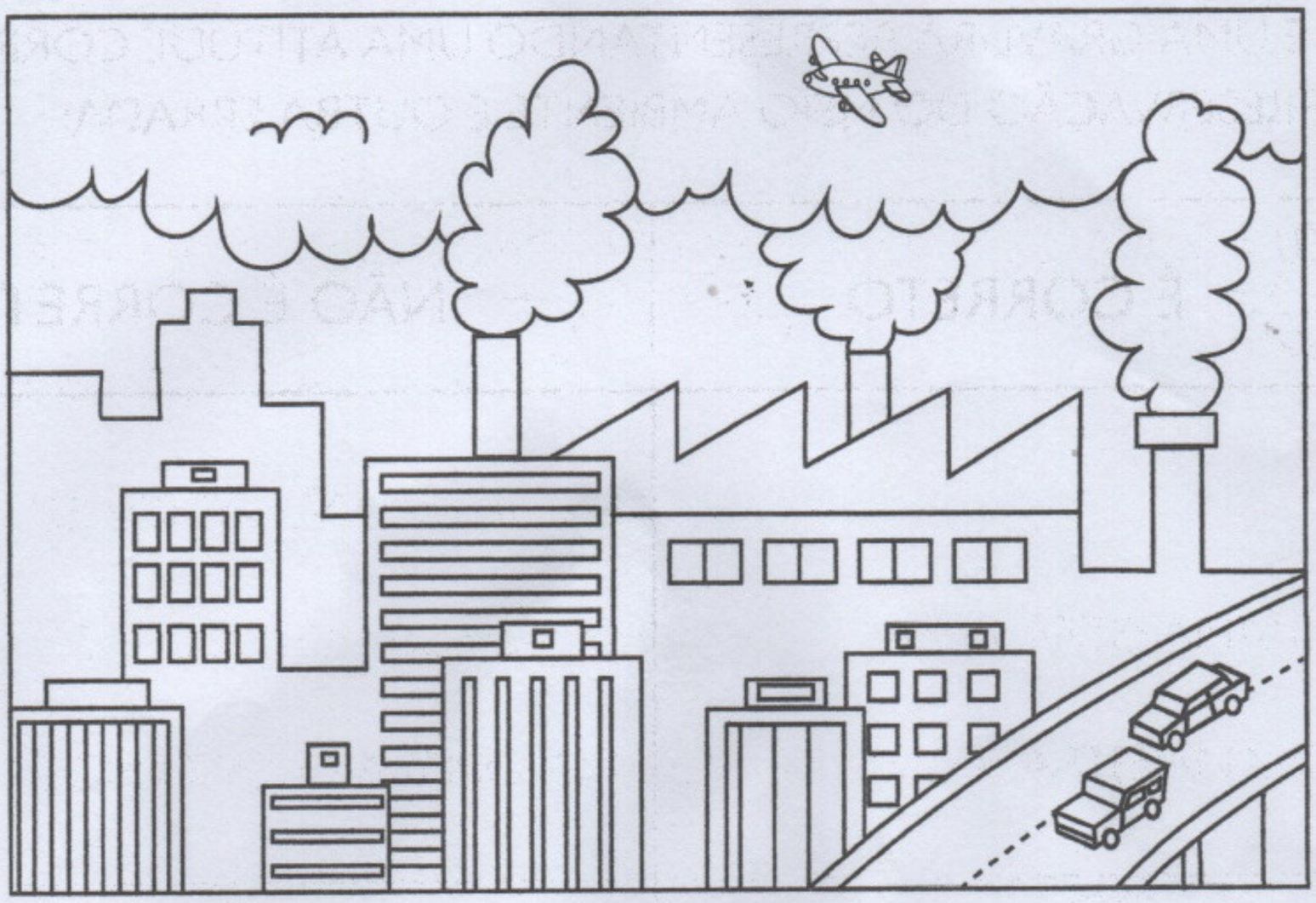

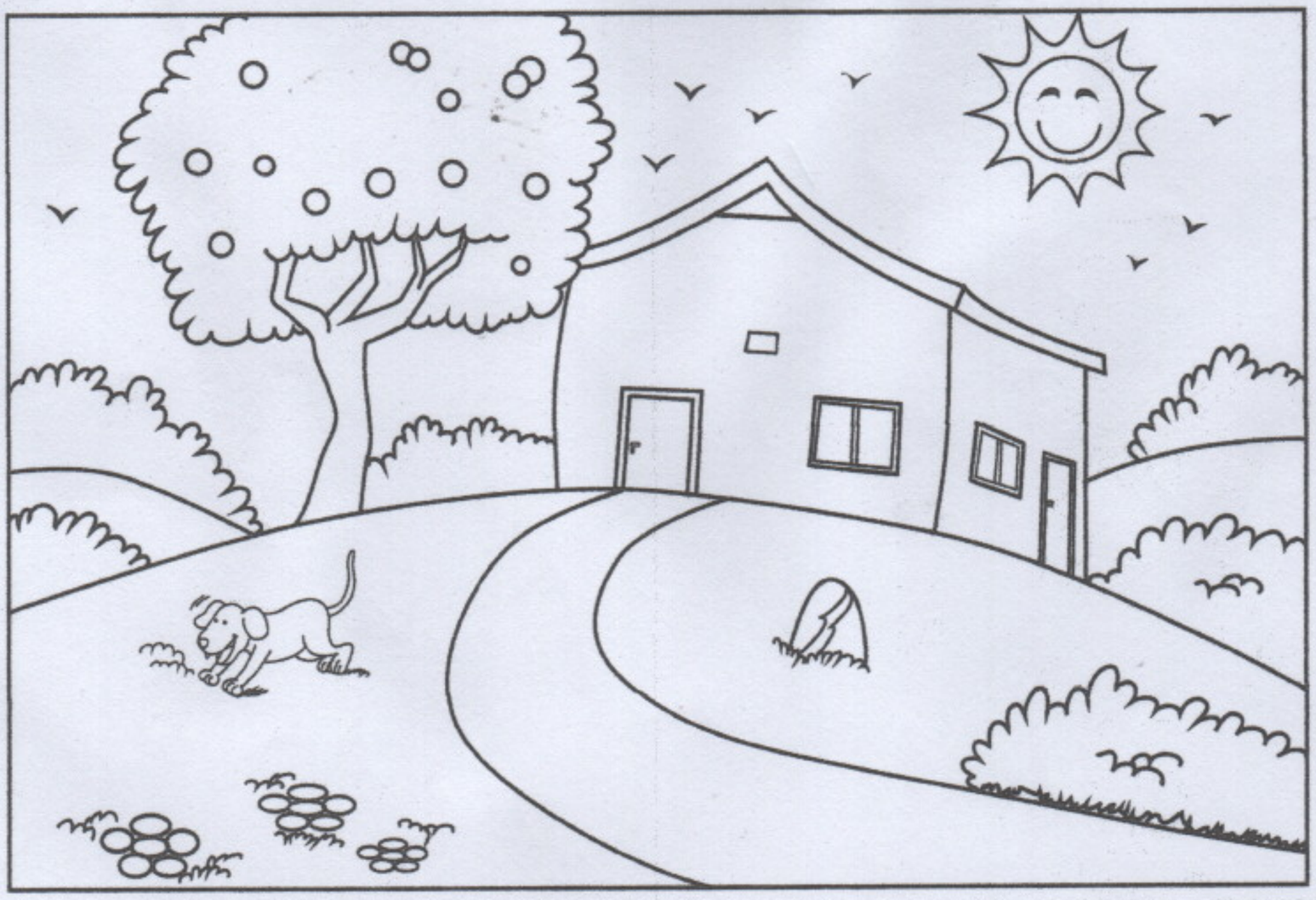

PINTE O AMBIENTE SAUDÁVEL PARA SE VIVER:

ATIVIDADES PARA O DIA 25/10/2021

DIA DA SEMANA:_____

NOME:_____

MATEMÁTICA

6.

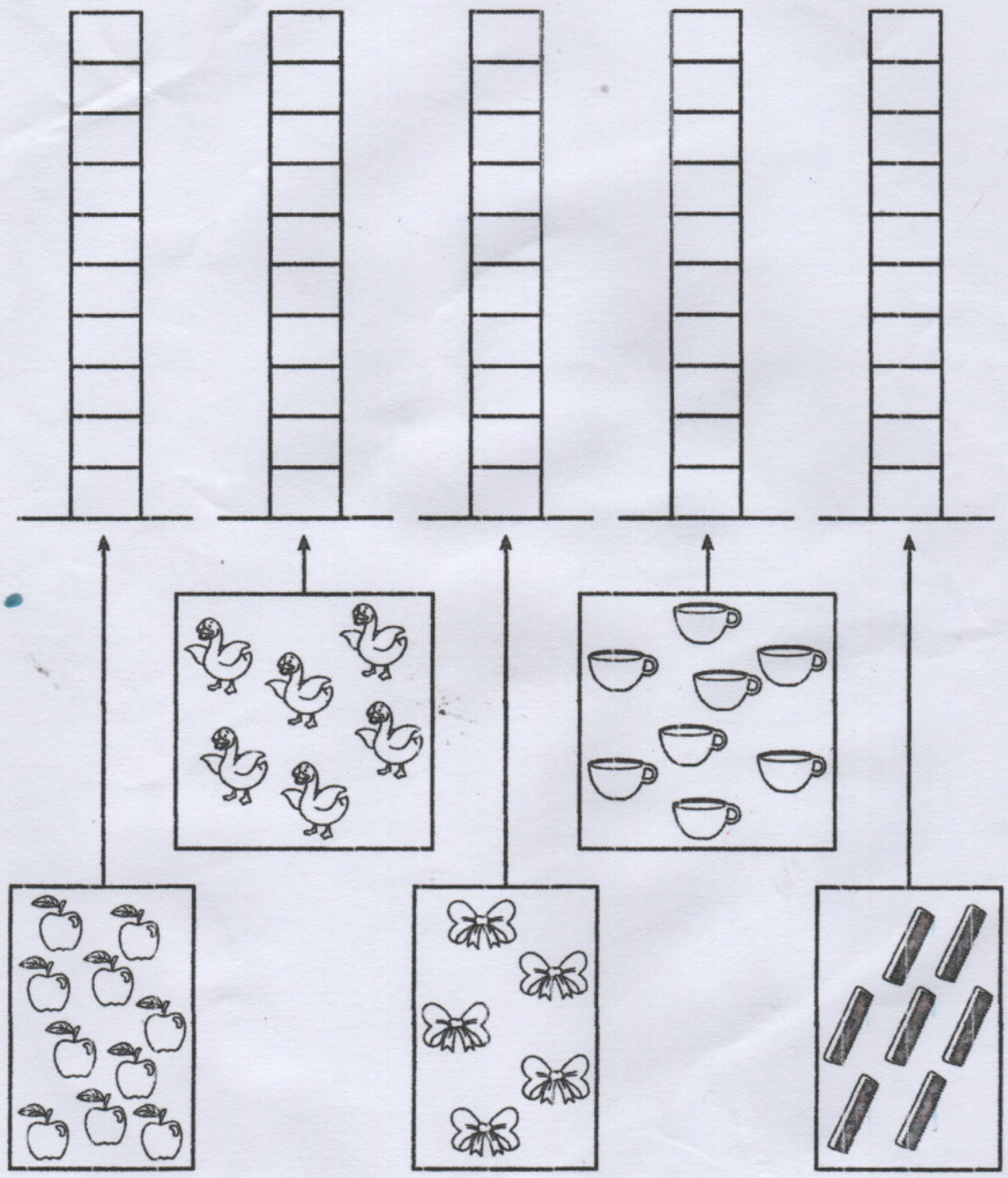

PINTE CONFORME A QUANTIDADE:

ATIVIDADES PARA O DIA 25/10/2021

DIA DA SEMANA:_____

NOME:_____

LÍNGUA PORTUGUESA

VAMOS TRABALHAR COM AS SÍLABAS?

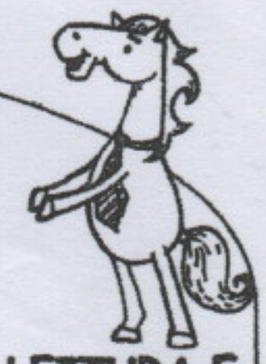

LEITURA E ESCRITA

LEIA AS PALAVRAS E SEPARE-AS EM SÍLABAS NOS QUADRINHOS.

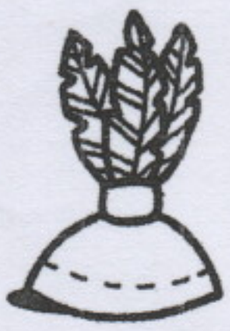

PETECA

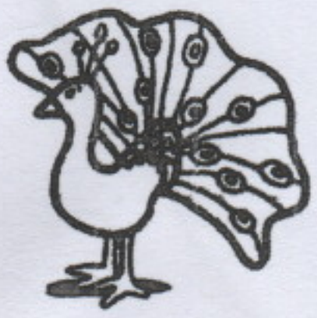

PAVÃO

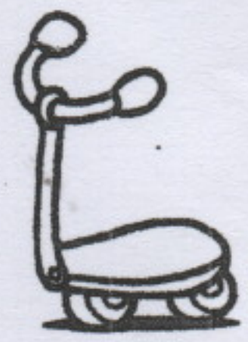

PATINETE

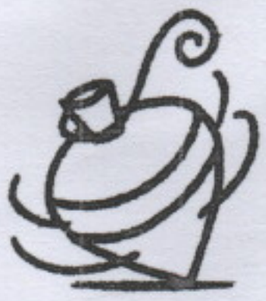

PIÃO

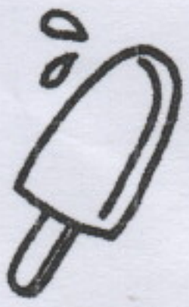

PICOLÉ

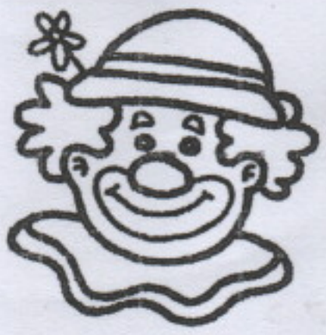

PALHAÇO

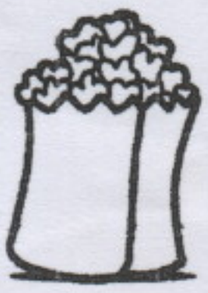

PIPOCA

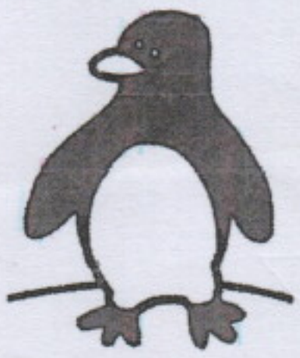

PINGÜIM

ATIVIDADES PARA O DIA 26/10/2021

DIA DA SEMANA:_____

NOME:_____

MATEMÁTICA

LIGANDO FORMAS GEOMÉTRICAS

1)

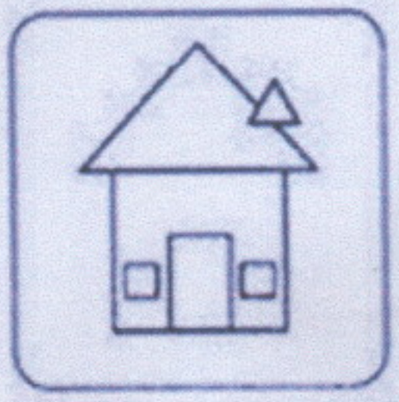

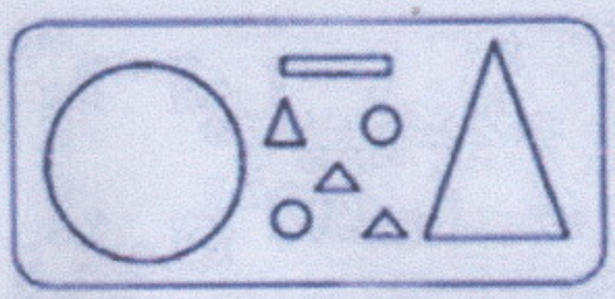

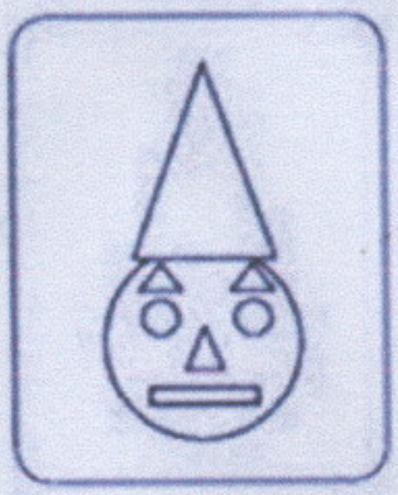

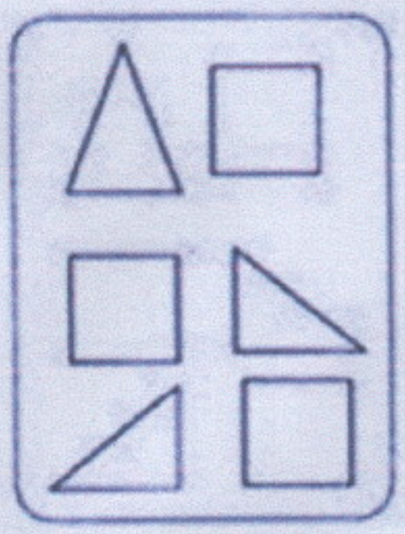

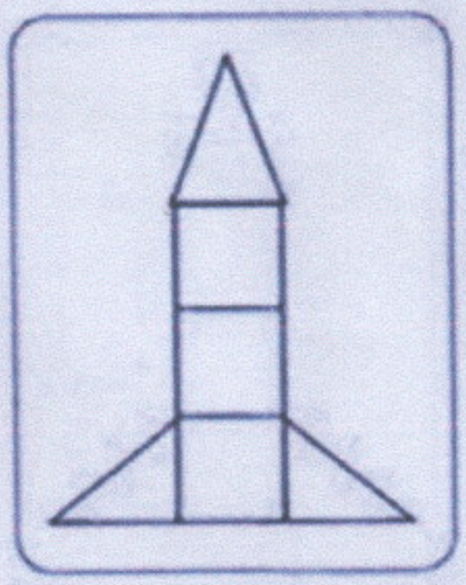

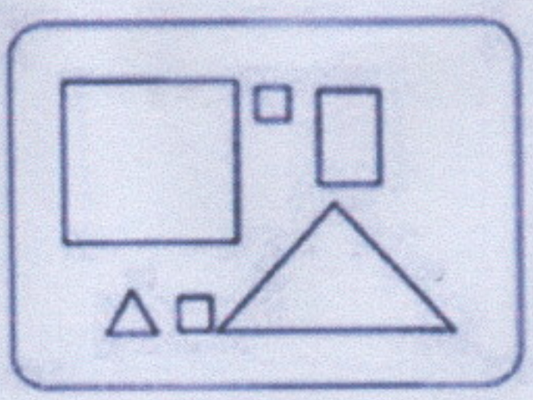

OBSERVE AS FORMAS GEOMÉTRICAS DAS FIGURAS E LIGUE CADA DESENHO ÀS SUAS PEÇAS.

ATIVIDADES PARA O DIA 26/10/2021

DIA DA SEMANA:_____

NOME:_____

CIÊNCIAS

O TEMPO E A ÁGUA

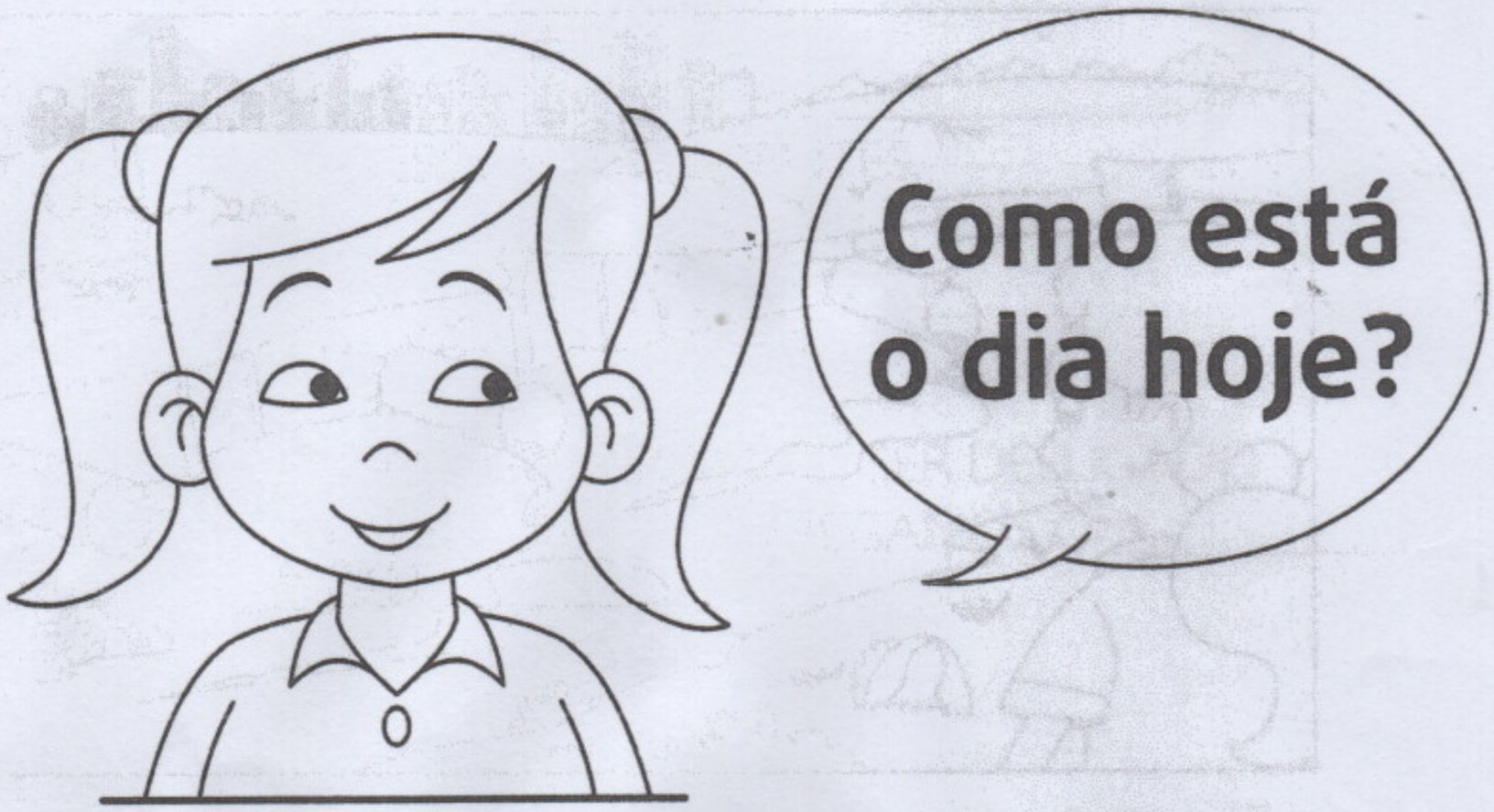

1.

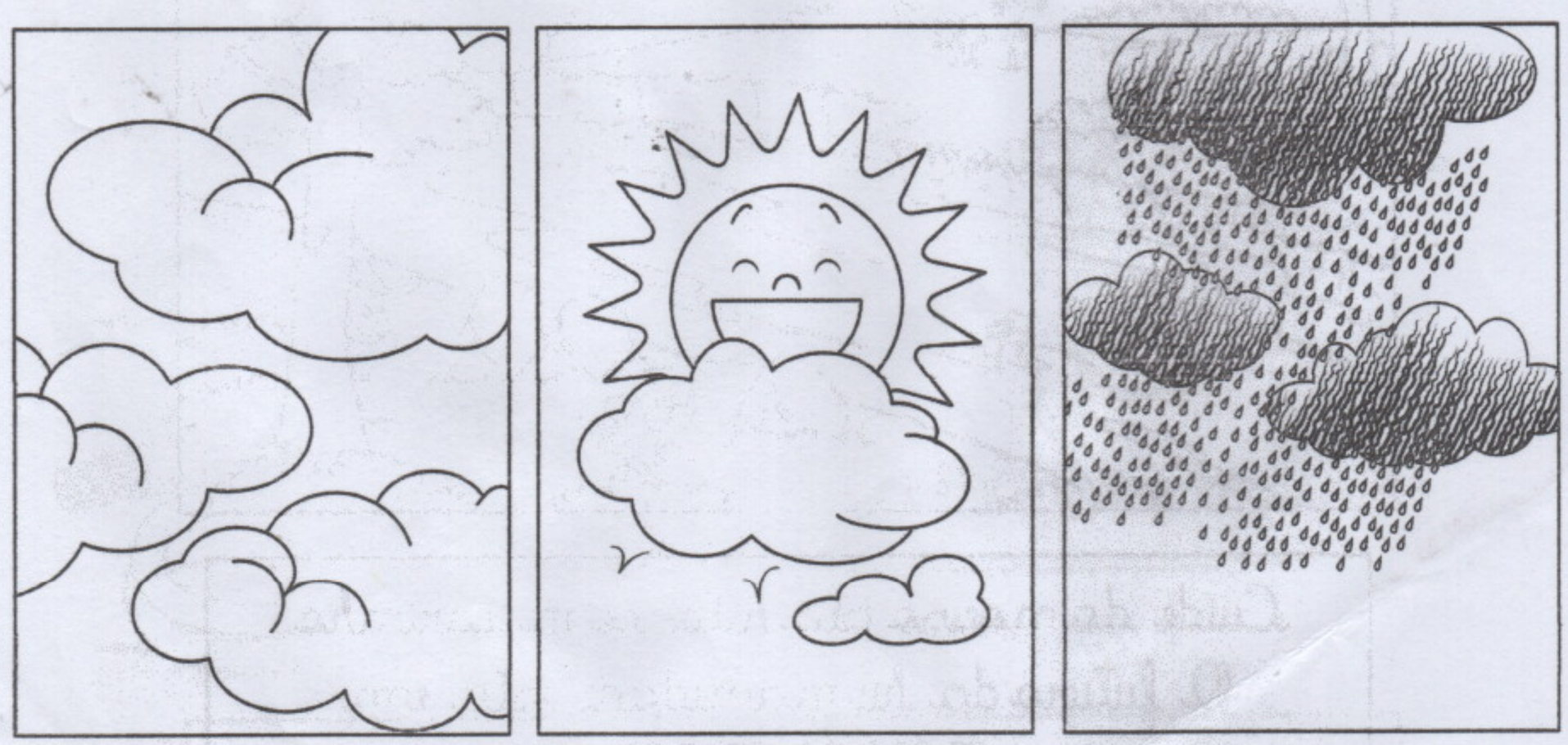

PINTE A CENA QUE REPRESENTA O DIA DE HOJE:

ATIVIDADES PARA O DIA 27/10/2021

DIA DA SEMANA:_____

NOME:_____

LÍNGUA PORTUGUESA

COMPLETE AS PALAVRAS E DEPOIS COPIE ABAIXO:

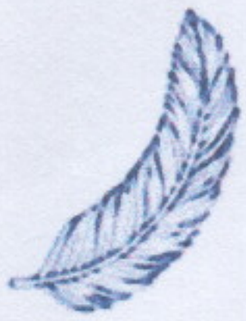

	NA

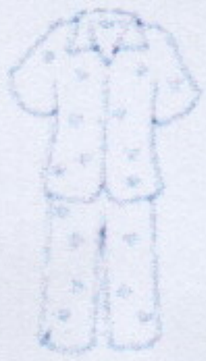

	JA	MA

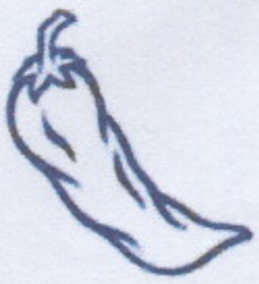

	MEN	TA

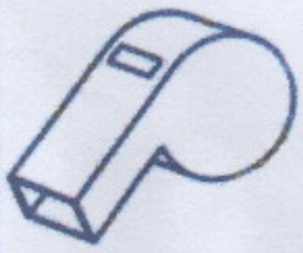

A		TO

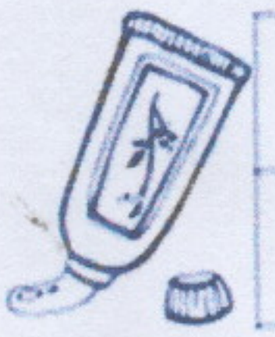

	MA	DA

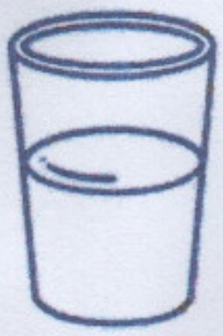

CO	

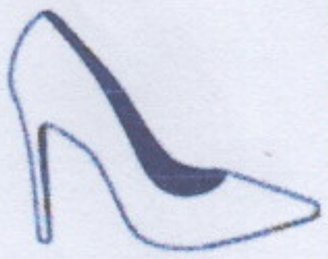

SA		TO

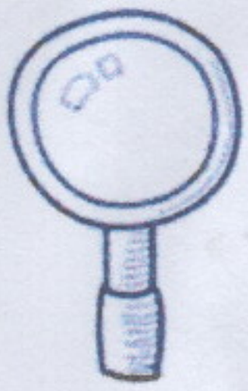

LU	

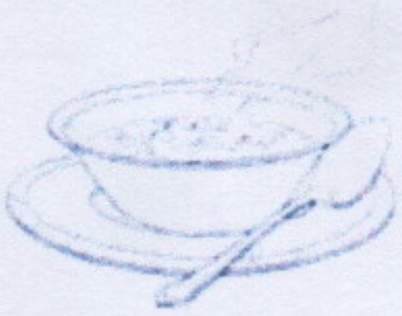

SO	

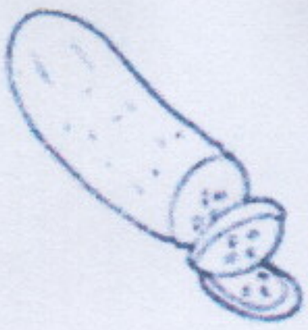

		NO

ATIVIDADES PARA O DIA 27/10/2021

DIA DA SEMANA:_____

NOME:_____

MATEMÁTICA

IGUAL OU DIFERENTE

1. Marque **igual** [=] ou **diferente** [≠].

a) 4 [ ] 4

b) 9 [ ] 9

c) 2 [ ] 2

d) 4 [ ] 5

e) 7 [ ] 7

f) 8 [ ] 18

g) 11 [ ] 22

h) 13 [ ] 13

2. Em relação à quantidade, marque **igual** [=] ou **diferente** [≠].

a)

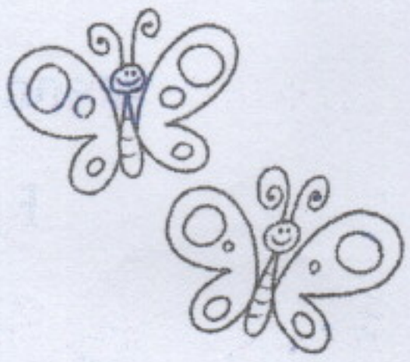

[ ]

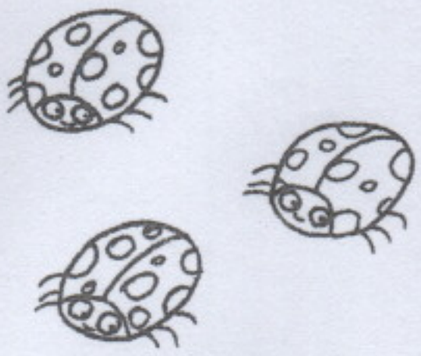

b)

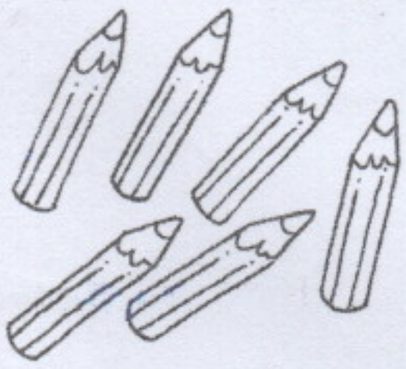

[ ]

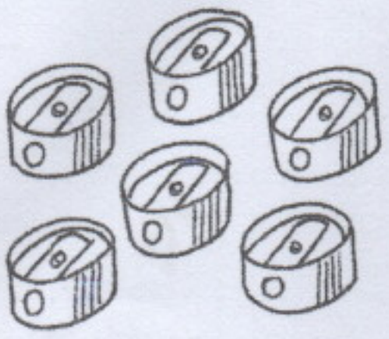

c)

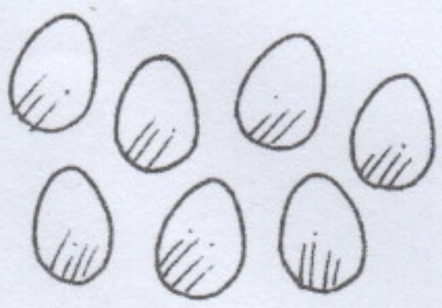

[ ]

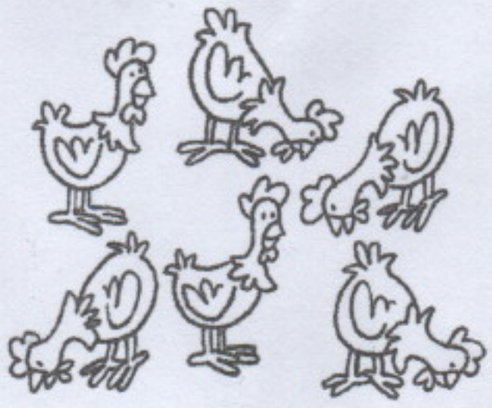

d)

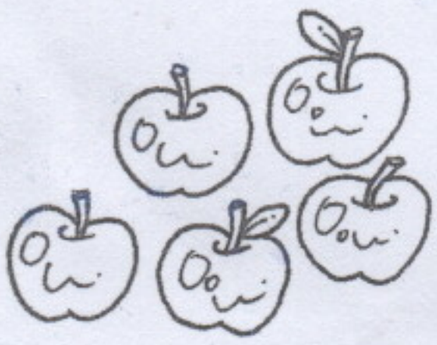

[ ]

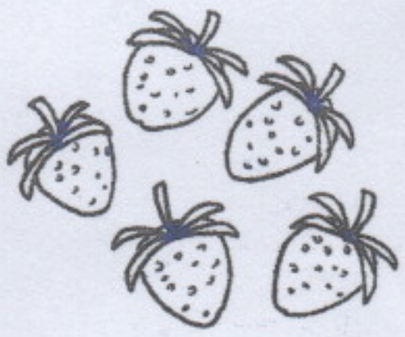

ATIVIDADES PARA O DIA 28/10/2021

DIA DA SEMANA:_____

NOME:_____

MATEMÁTICA

Atividade

RESOLVA:

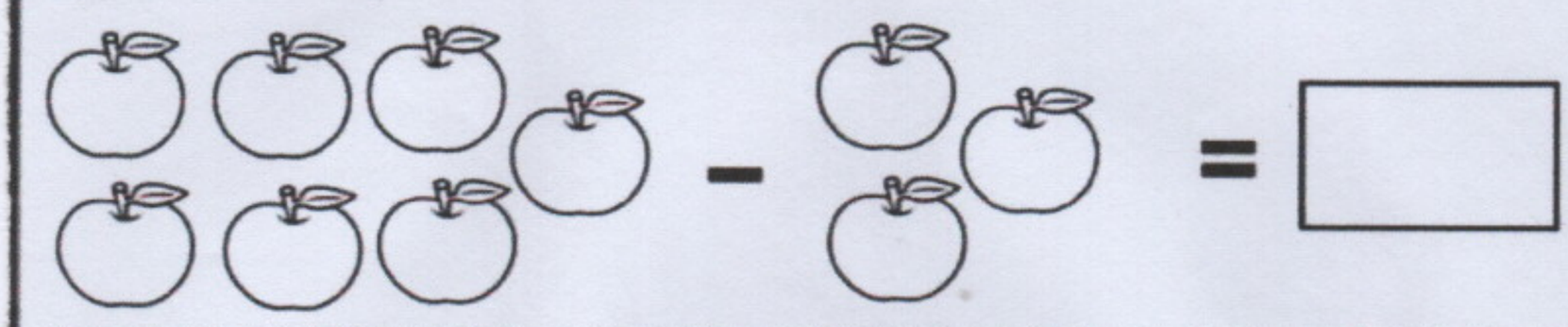

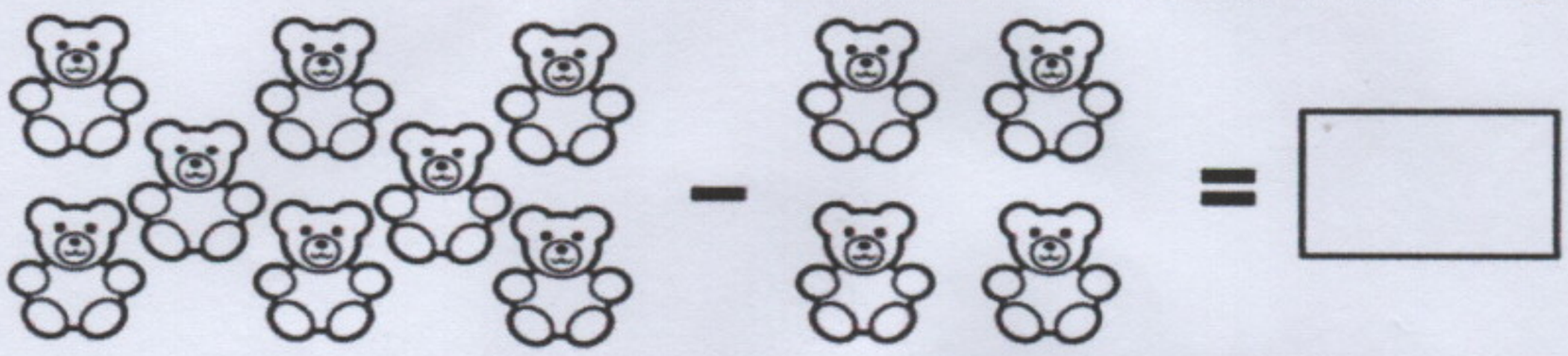

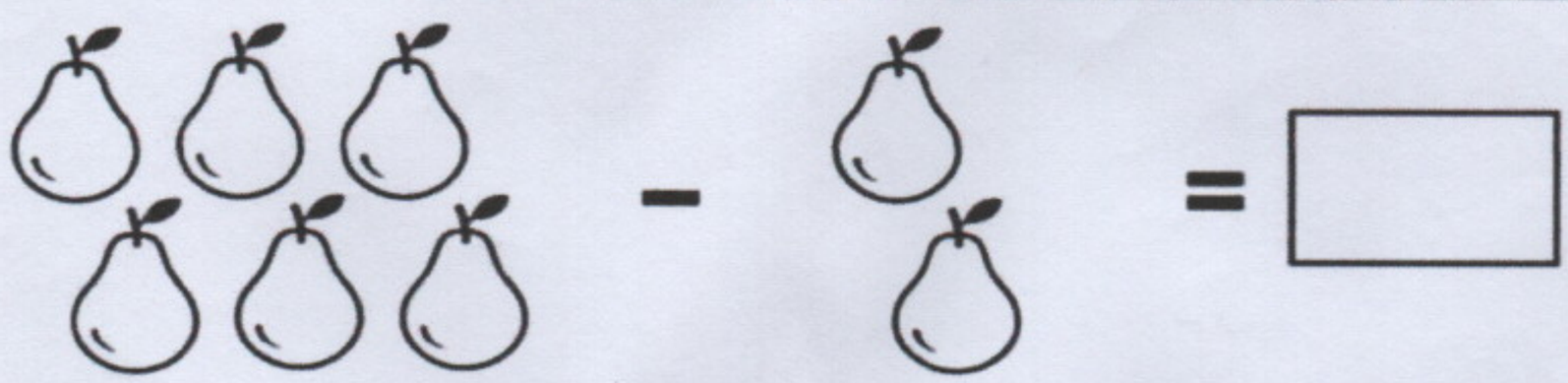

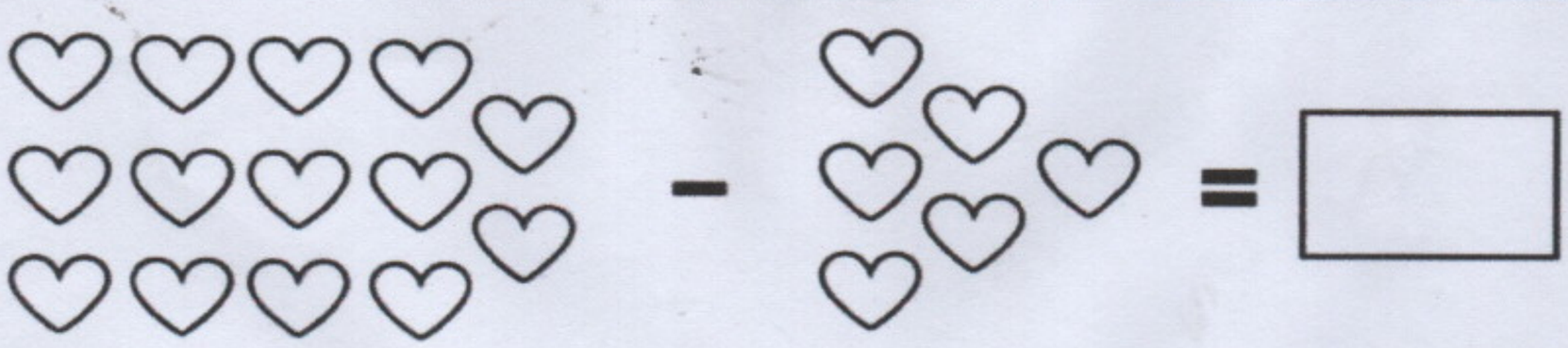

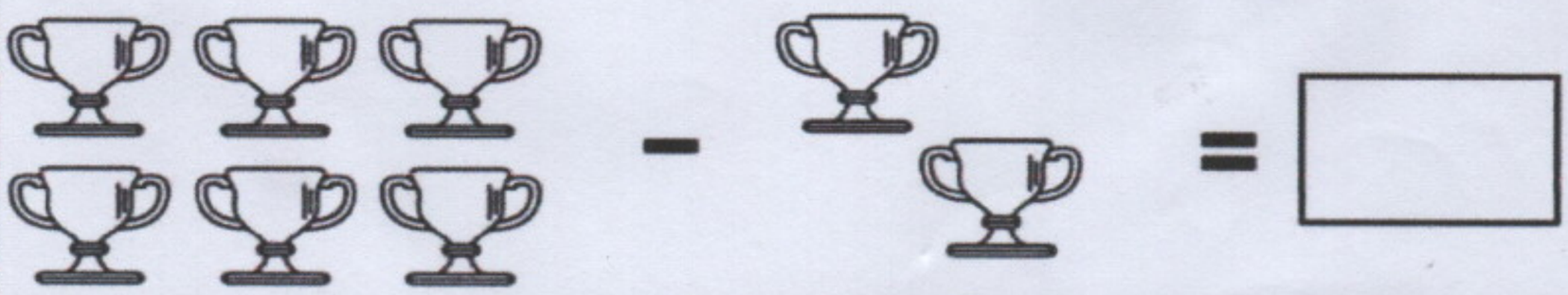

ATIVIDADES PARA O DIA 28/10/2021

DIA DA SEMANA:_____

NOME:_____

LÍNGUA PORTUGUESA

CIRCULE AS SÍLABAS QUE FORMAM OS NOMES DE CADA FIGURA E COPIE:

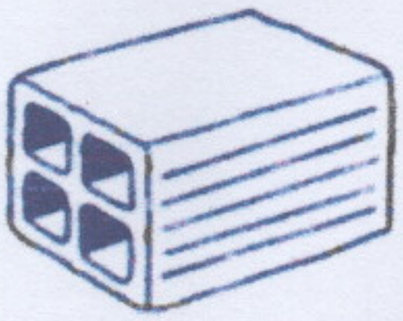

TI	MA	LO
RA	JO	DI

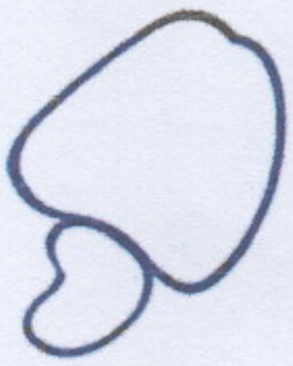

RU	CA	LU
GU	JU	SA

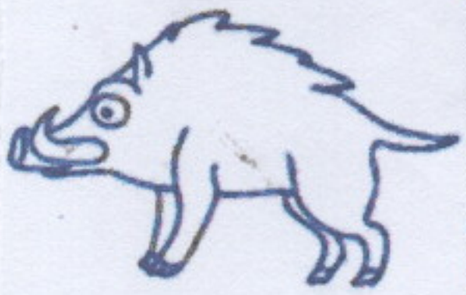

GA	TA	LI
JA	VA	LI

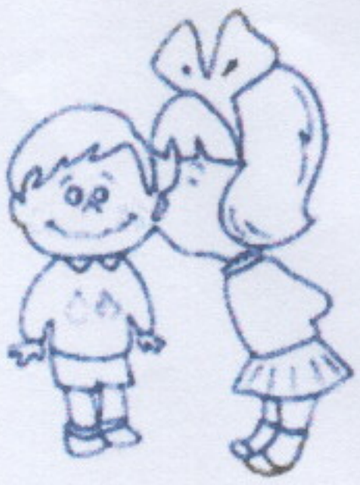

BE	I	LU
GO	TU	JO

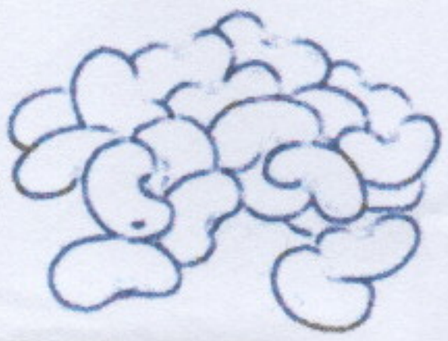

FE	PI	JÃO
VE	I	GU

ATIVIDADES PARA O DIA 29/10/2021

DIA DA SEMANA:_____

NOME:_____

LÍNGUA PORTUGUESA

FORME AS PALAVRAS SEGUINDO AS SETAS E DEPOIS CIRCULE O NOME DA FIGURA EM DESTAQUE:

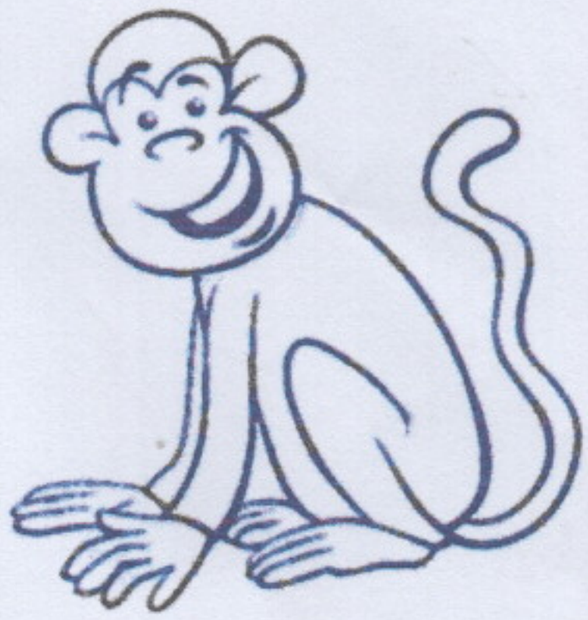

MA → CACO _____
MA → TO _____
MA → PA _____

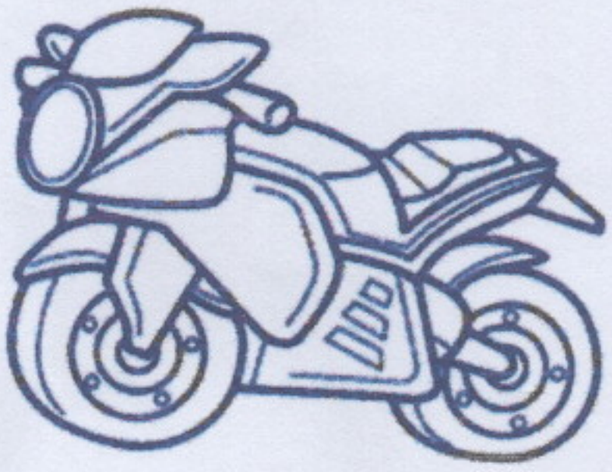

MO → TO _____
MO → EDA _____
MO → LA _____

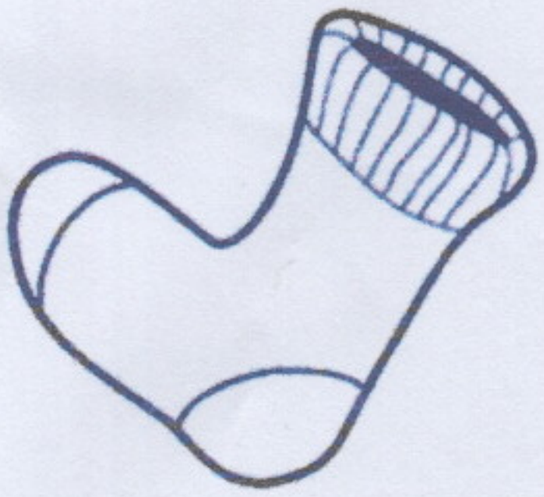

ME → NINO _____
ME → IA _____
ME → LÃO _____

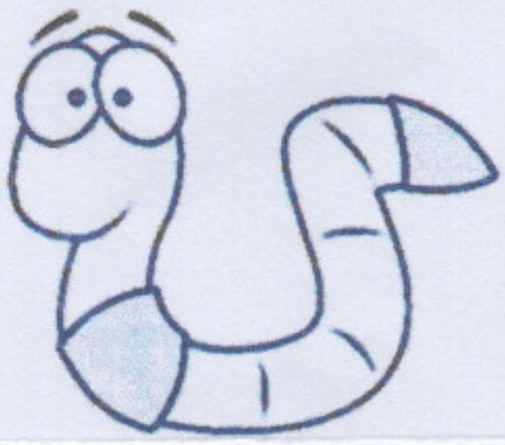

MI → LHO _____
MI → NHOCA _____
MI → CO _____

ATIVIDADES PARA O DIA 29/10/2021

DIA DA SEMANA:_____

NOME:_____

LÍNGUA PORTUGUESA

CIRCULE AS SÍLABAS QUE FORMAM OS NOMES DE CADA FIGURA E COPIE:

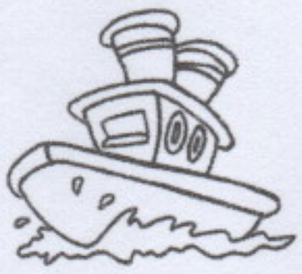

PA	NA	RI	VI	O

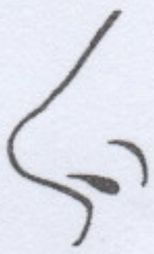

NA	TA	RIZ	MI	PO

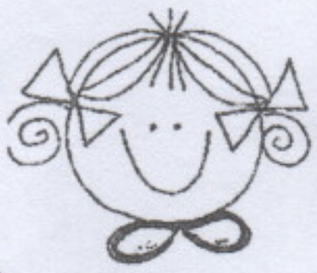

ME	TO	NI	SA	NA

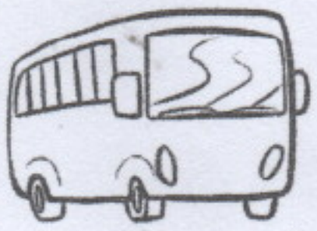

PE	Ô	NI	JA	BUS

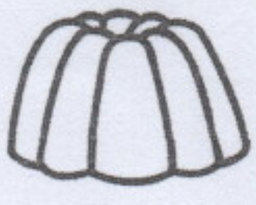

GE	LA	MO	TI	NA

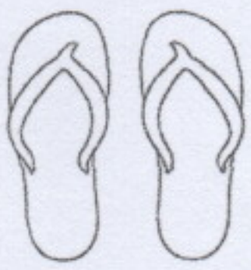

CHI	SI	NE	LA	LO

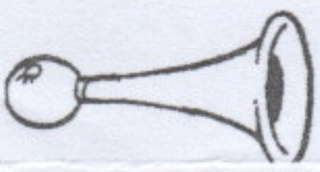

SE	BU	ZI	NA	NE

ATIVIDADES PARA O DIA 03/11/2021

NOME:_____

DIA DA SEMANA:_____

MATEMÁTICA

Nome:_____

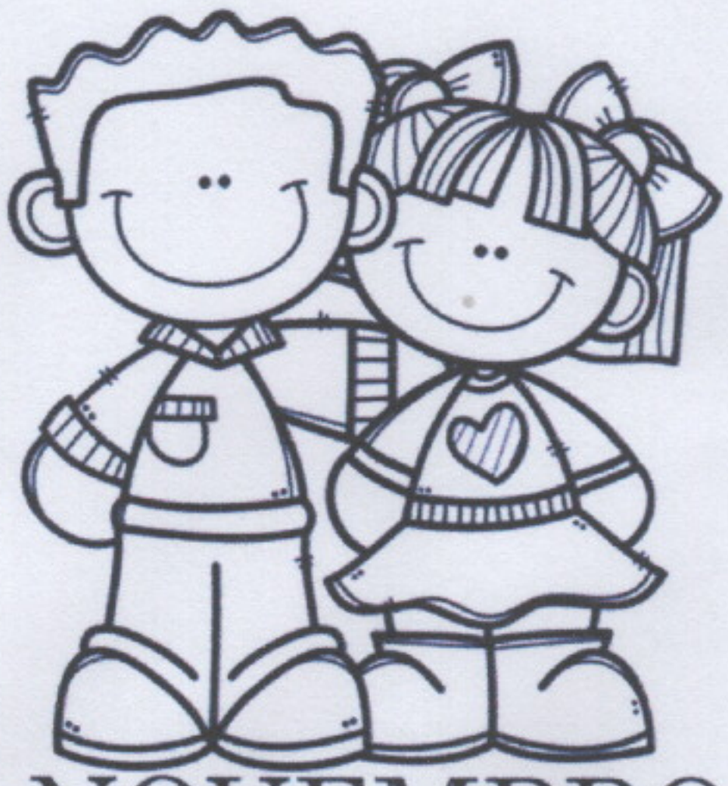

Consciência Negra

NOVEMBRO

DOMINGO	SEGUNDA	TERÇA	QUARTA	QUINTA	SEXTA	SÁBADO

@atividades.compartilhadas

15-Proclamação da República
19-Dia da Bandeira
20-Consciência Negra

ATIVIDADES PARA O DIA 03/11/2021

NOME:_____

DIA DA SEMANA:_____

LÍNGUA PORTUGUESA

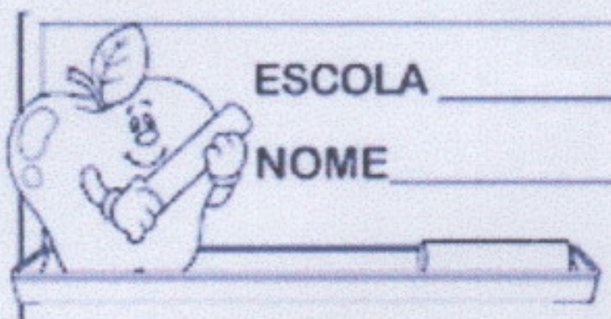

ESCOLA _____

NOME_____

DATA ___/___/____.

1.PINTE O RETÂNGULO QUE MOSTRA O NOME DA FIGURA:

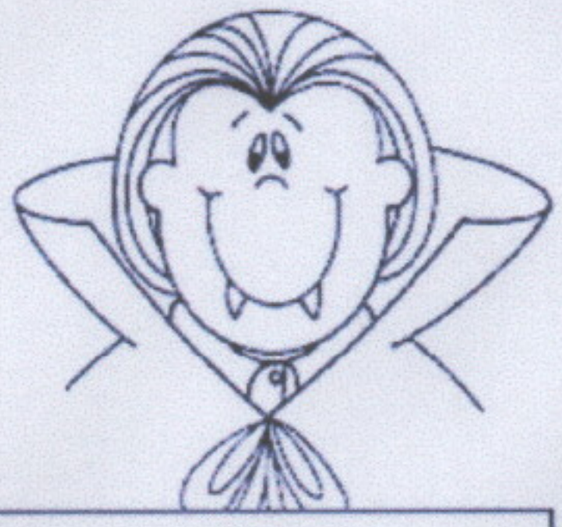

VAMPIRO	MÚMIA
BRUXA	BRUXA

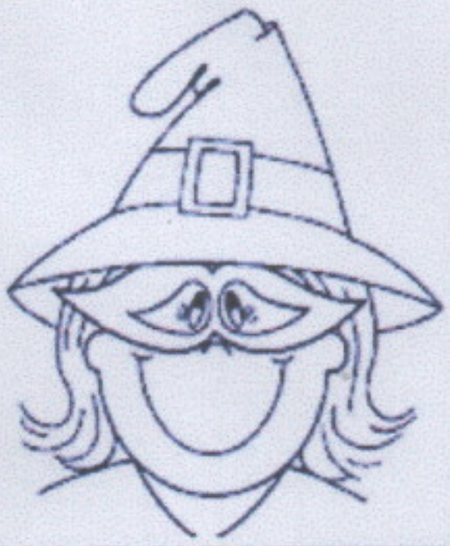

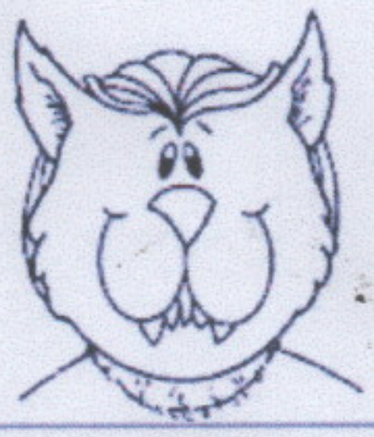

LOBISOMEM	MÚMIA
VAMPIRO	LOBISOMEM

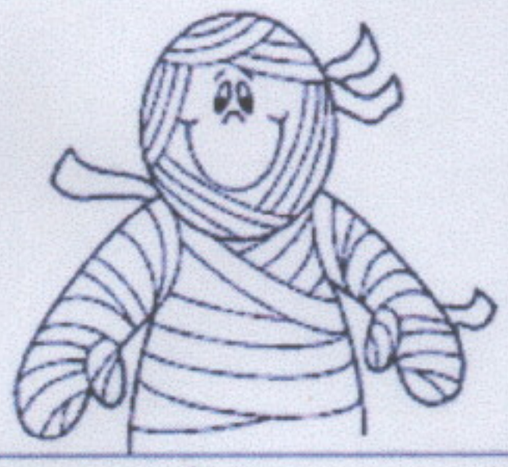

IDEIA CRIATIVA

ATIVIDADES PARA O DIA 04/11/2021

NOME:_____

DIA DA SEMANA:_____

LÍNGUA PORTUGUESA

Escola: _____

Data: _____ Turma: _____ SOESCOLA.COM

Aluno: _____

COMPLETE AS LACUNAS DAS PALAVRAS COM AS CONSOANTES.

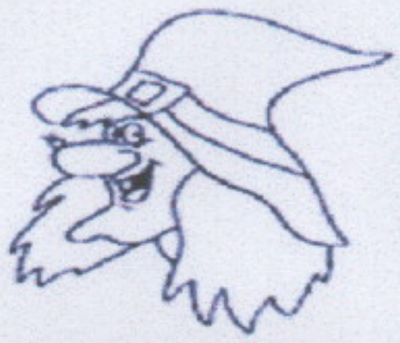	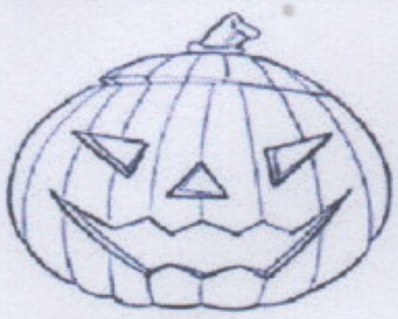	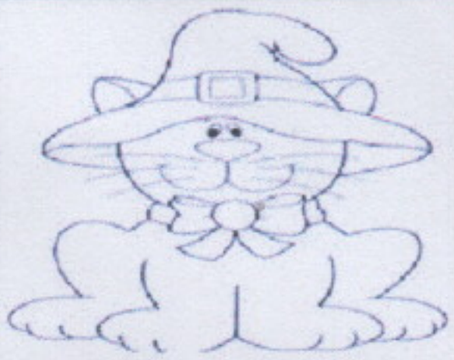
___RU___A	A___Ó___O___A	___A___O
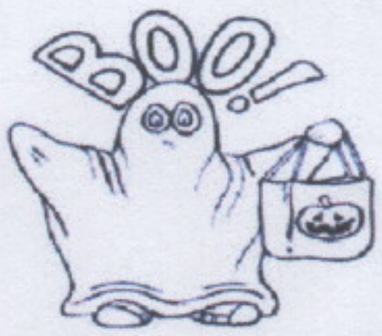	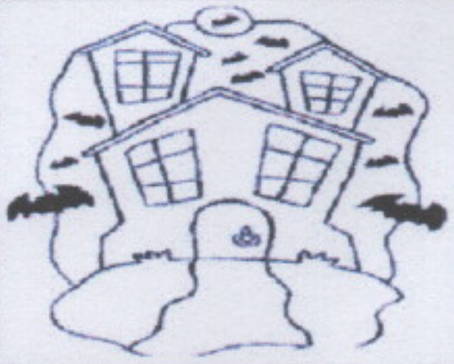	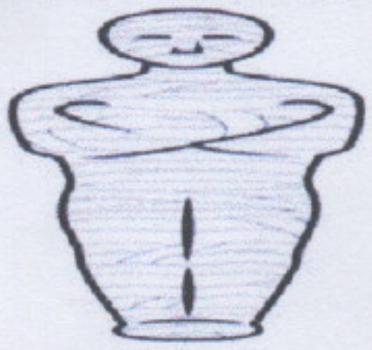
___A___TAS__A	__AS___E___O	___Ú___IA
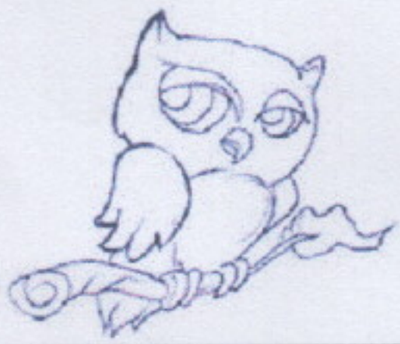	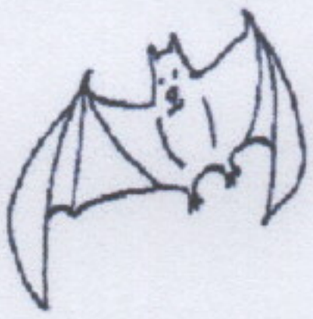	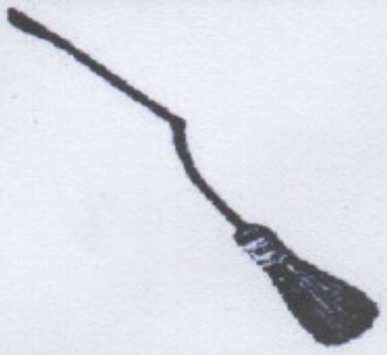
___O___U___A	___O___CE___O	___ASSOU___A

Desenvolvido Por: Blog Cantinho do Saber - http://cantinhodosaber.buscasulfluminense.com/

ATIVIDADES PARA O DIA 04/11/2021

NOME:_____

DIA DA SEMANA:_____

LÍNGUA PORTUGUESA

Escola:

Data: Turma: EducacaoeTransformacao.com.br

Aluno:

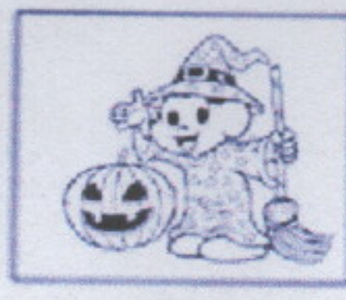

PARA ESTUDARMOS SOBRE BRUXAS DEVEMOS DECOBRIR TUDO QUE FAZ PARTE DELA. ENTÃO CIRCULE SOMENTE OS NOMES CORRETOS DAS FIGURAS

BUCHA
BONECA
BRUXA

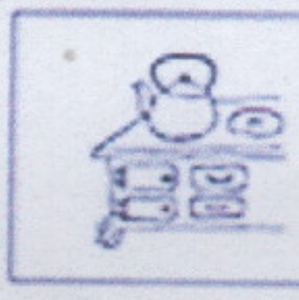

FORNO
FOGÃO
FOME

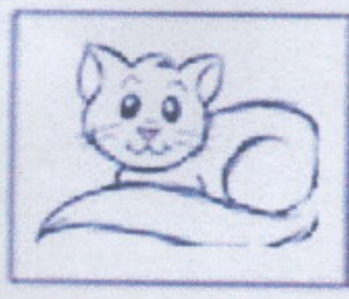

MATO
SAPO
GATO

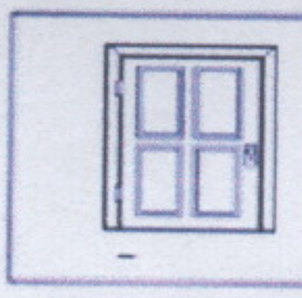

PORTA
POTE
PORCA

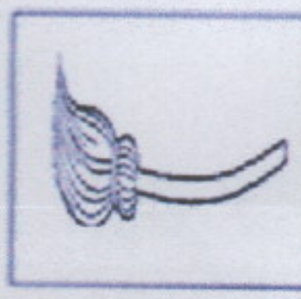

VARA
VASSOURA
VACA

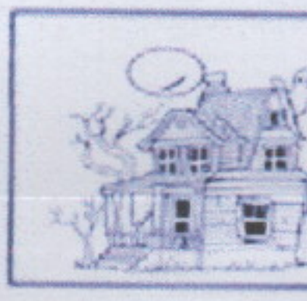

CALA
CASA
CAMA

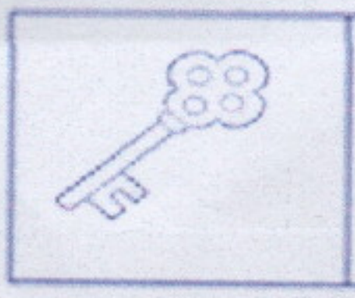

XALE
CHAVE
CHAMA

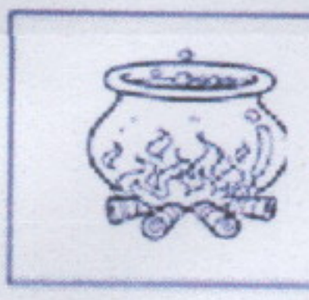

BUCHA
BONECA
BRUXA

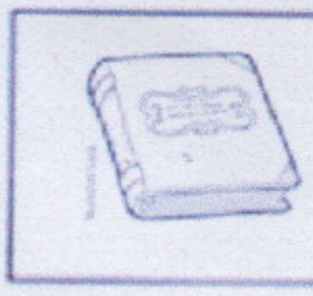

BUCHA
BONECA
BRUXA

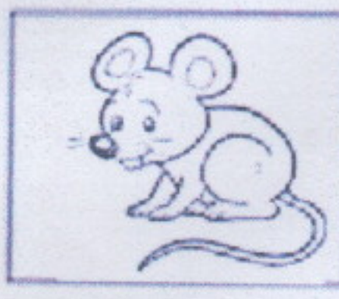

RATO
CATO
RÁDIO

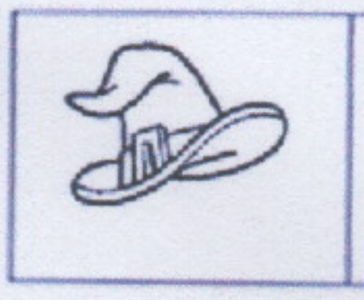

CHAPÉU
PAPEL
CHANEL

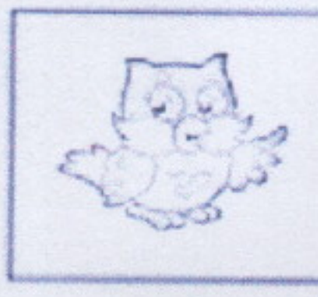

COMIDA
CORUJA
COLEGA

ATIVIDADES PARA O DIA 05/11/2021

NOME:_____

DIA DA SEMANA:_____

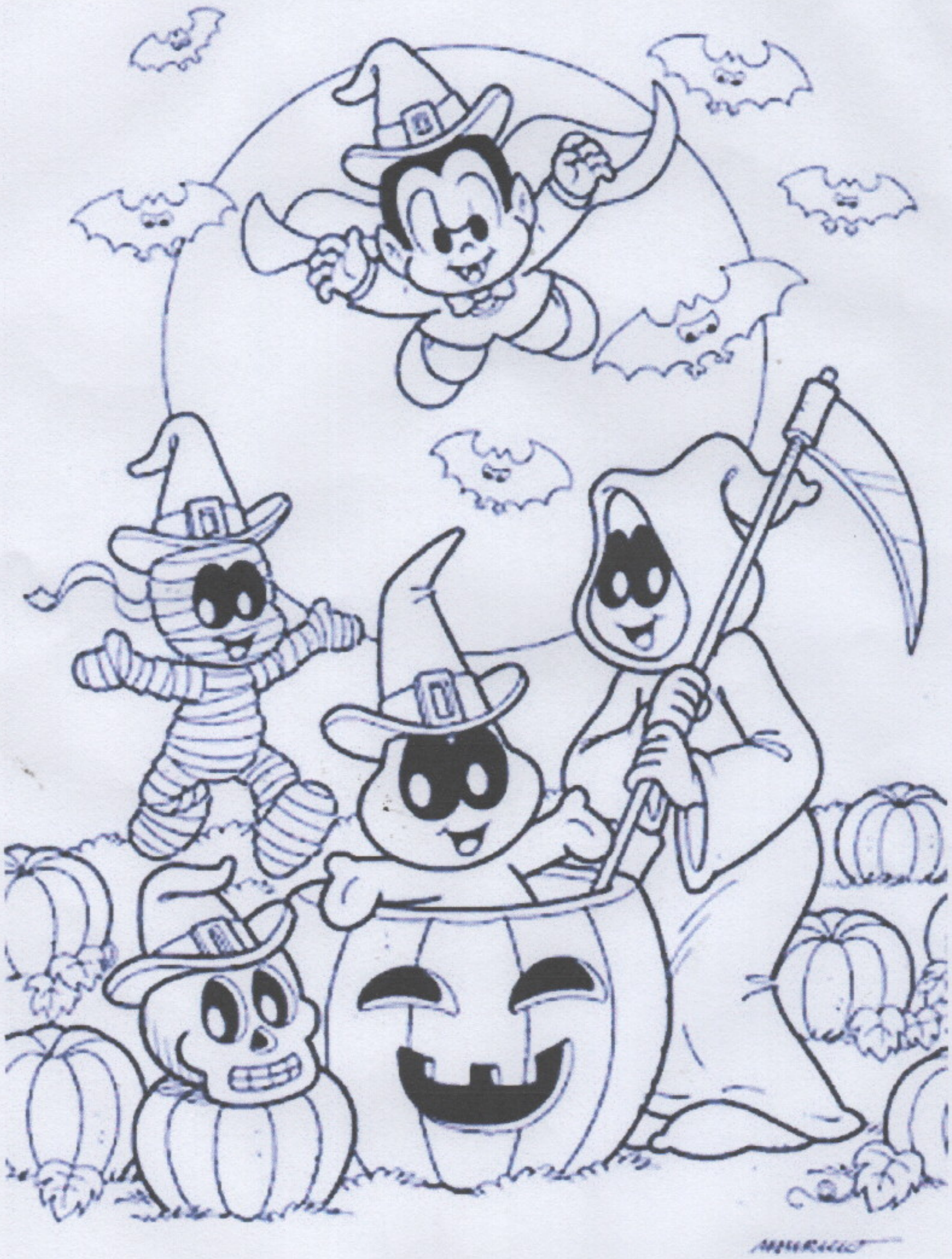

ARTE

ATIVIDADES PARA O DIA 05/11/2021

NOME:_____

DIA DA SEMANA:_____

LÍNGUA PORTUGUESA

Escola: _____

Data: _____ Turma: _____ ESCOLAEDUCACAO.COM.BR

Aluno: _____

CAÇA-PALAVRAS

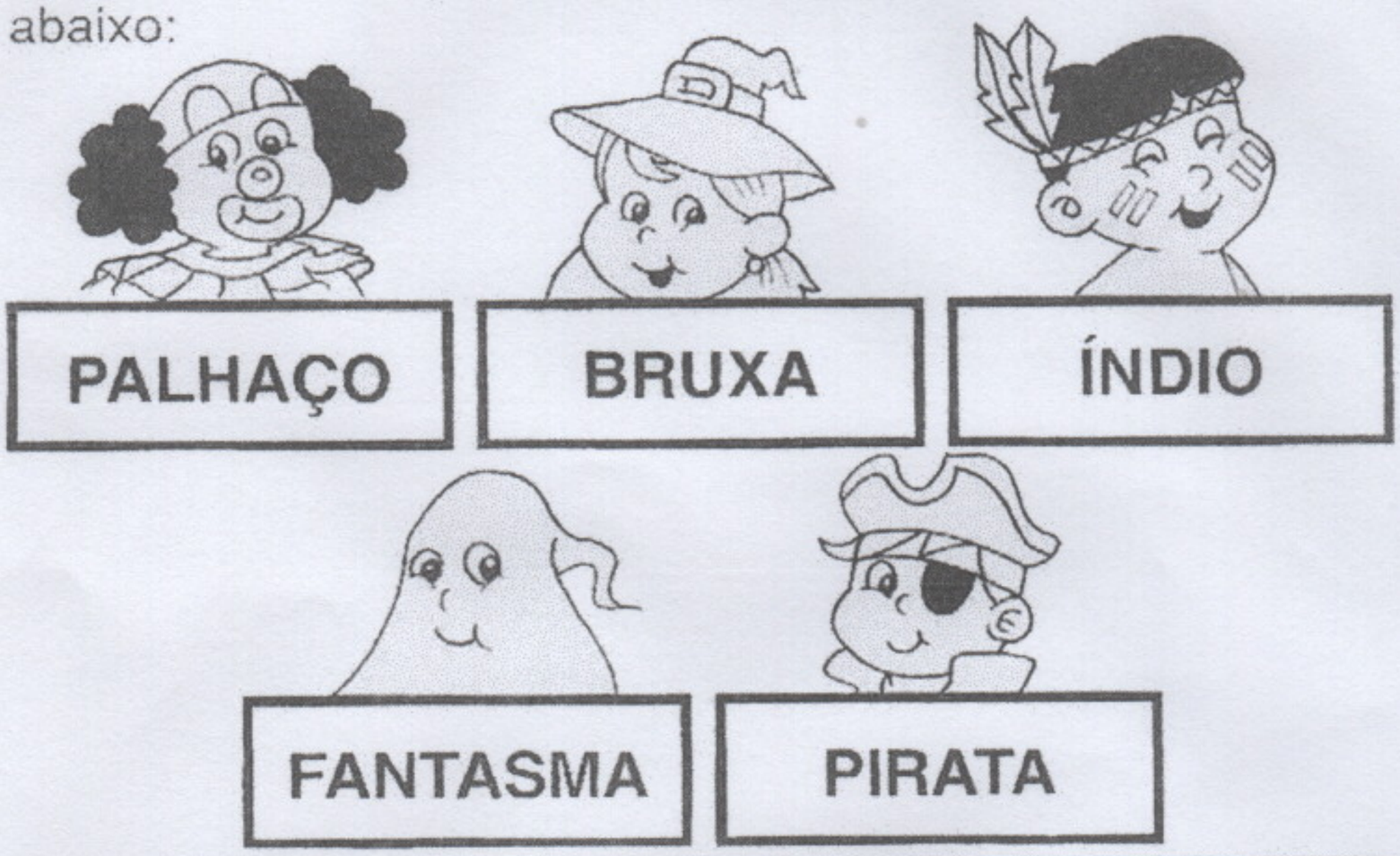

- Procurar no caça-palavras os nomes das 5 fantasias abaixo:

P	B	C	D	F	G	H	J	K	L
I	M	N	O	P	Q	R	S	T	V
R	X	Z	Í	N	D	I	O	R	S
A	T	U	V	B	R	U	X	A	Z
T	A	B	F	A	P	I	R	R	O
A	L	P	A	L	H	A	Ç	O	W
D	Y	F	A	N	T	A	S	M	A

ATIVIDADES PARA O DIA 08/11/2021

NOME:_____

DIA DA SEMANA:_____

ENCONTRE AS DIFERENÇAS

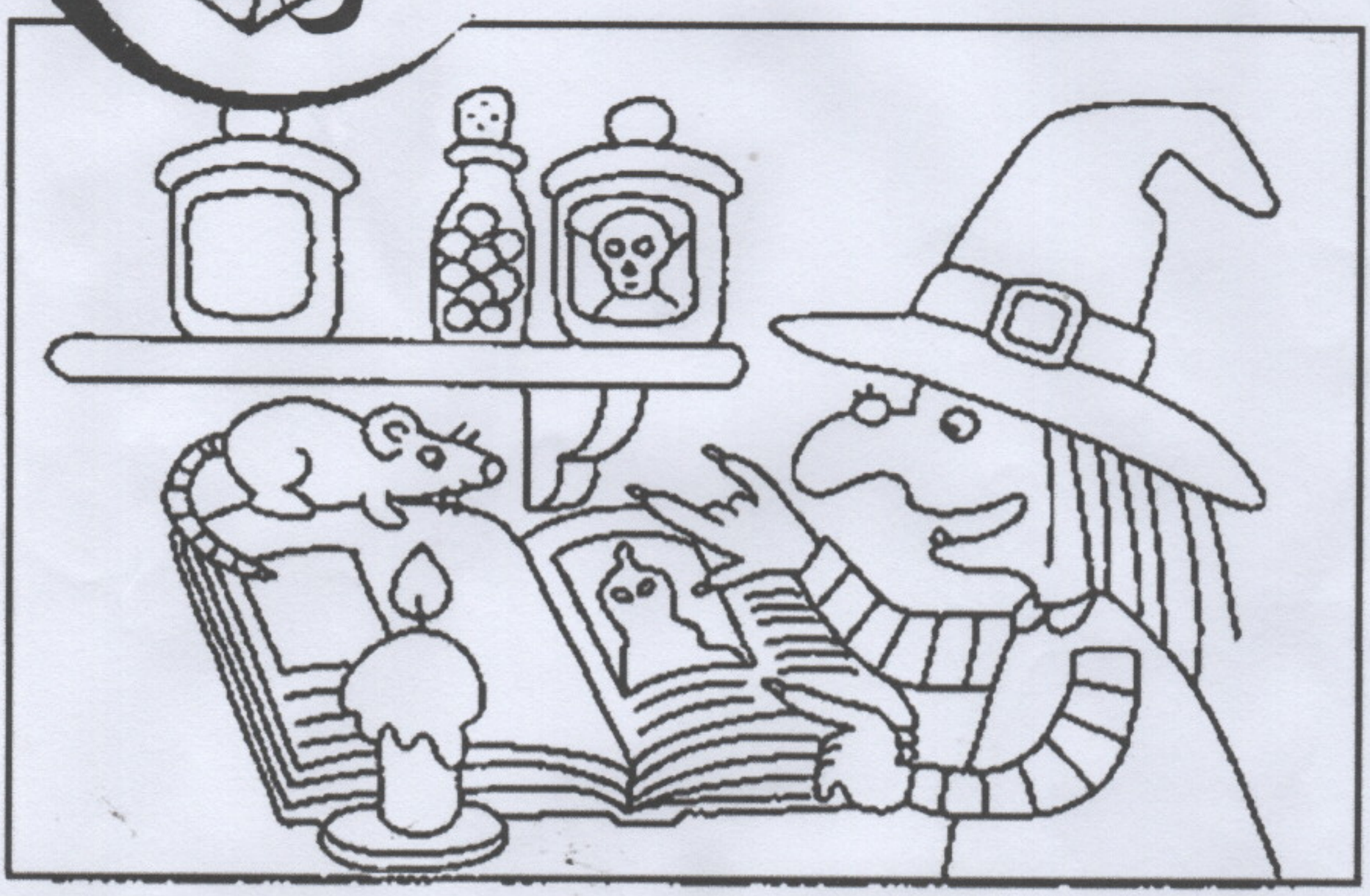

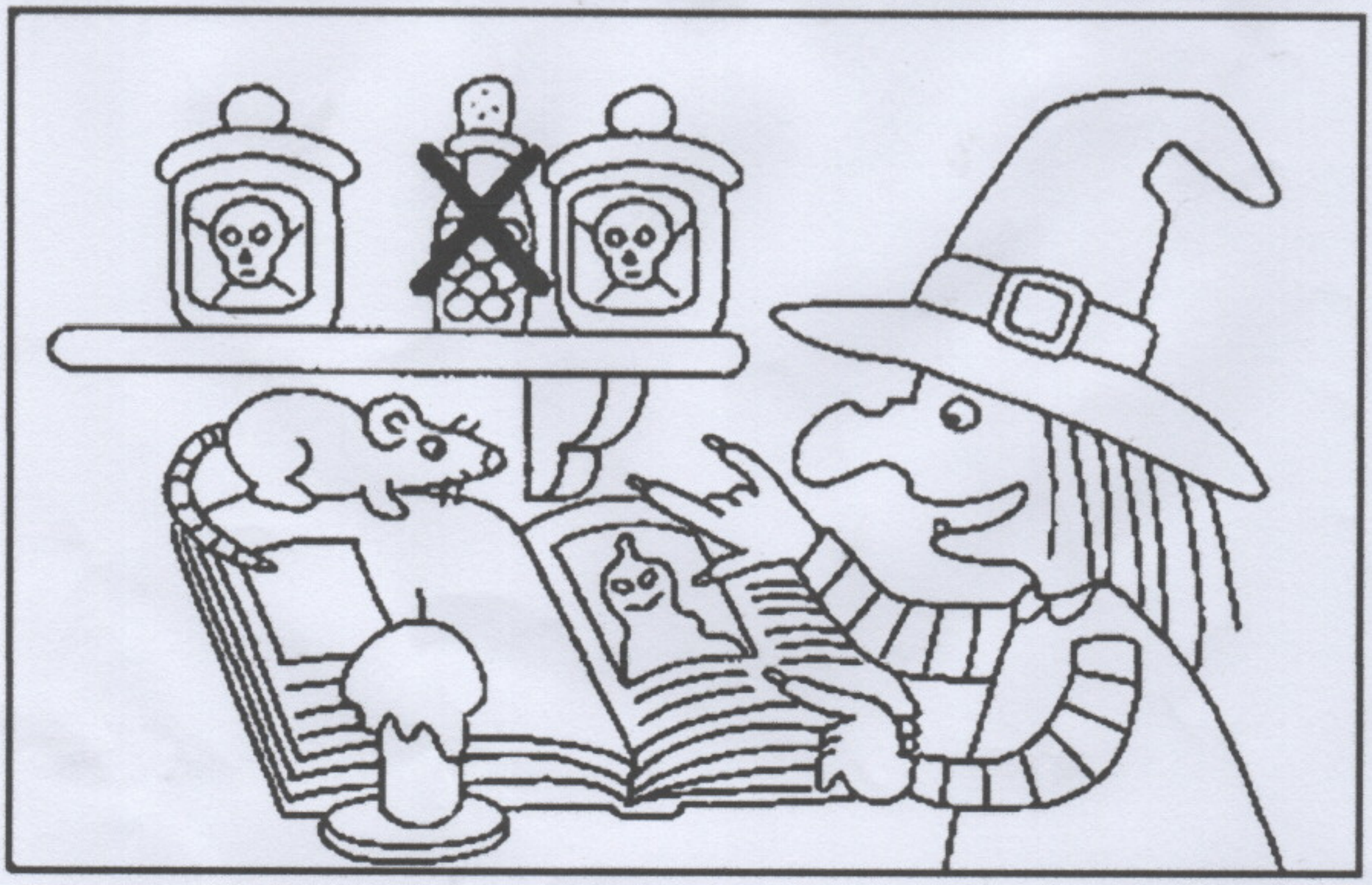

5

@ROTINADESALADEAULA

ATIVIDADES PARA O DIA 08/11/2021

NOME:_____

DIA DA SEMANA:_____

MATEMÁTICA

NOME: _____DATA: _____

QUANTIDADE

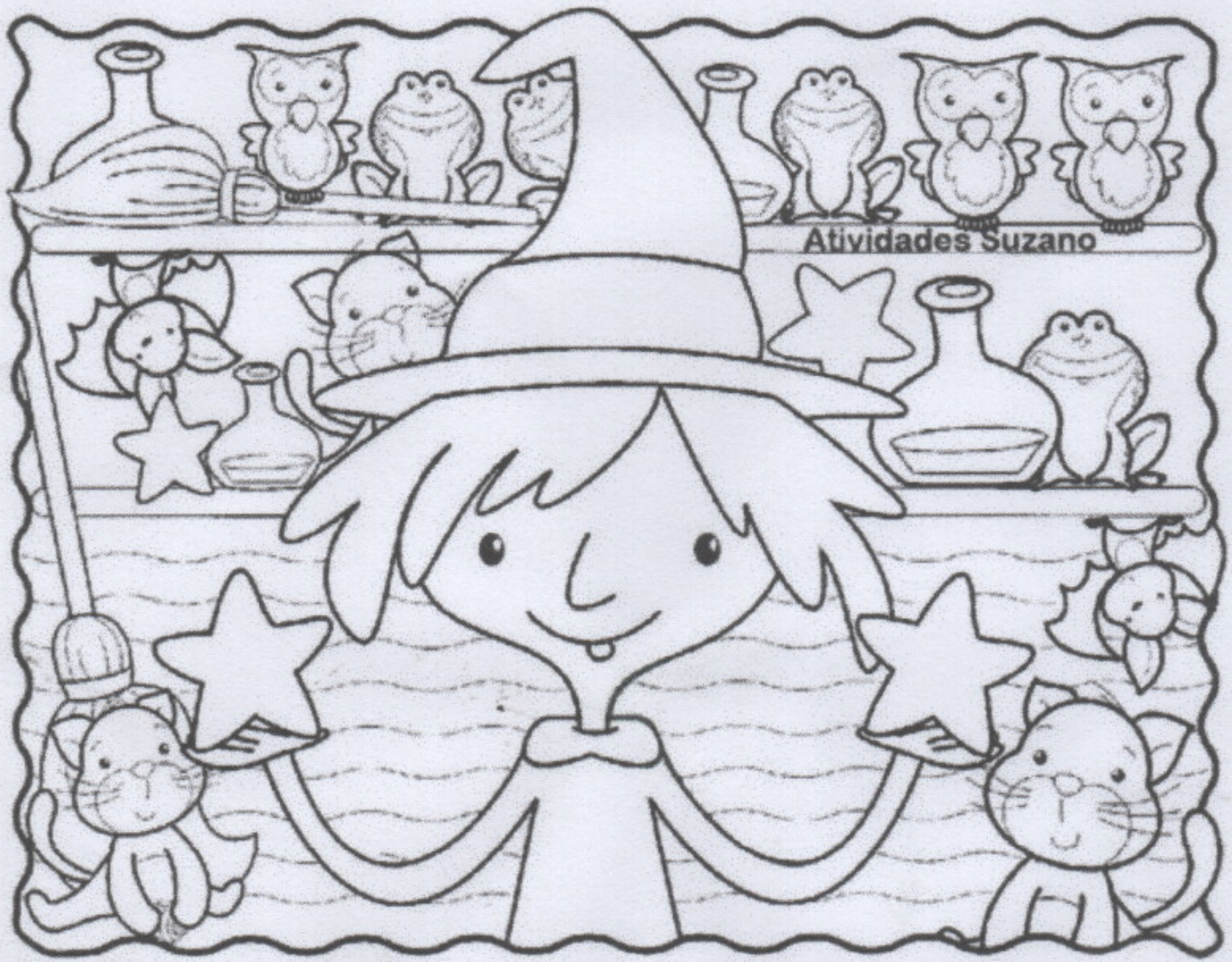

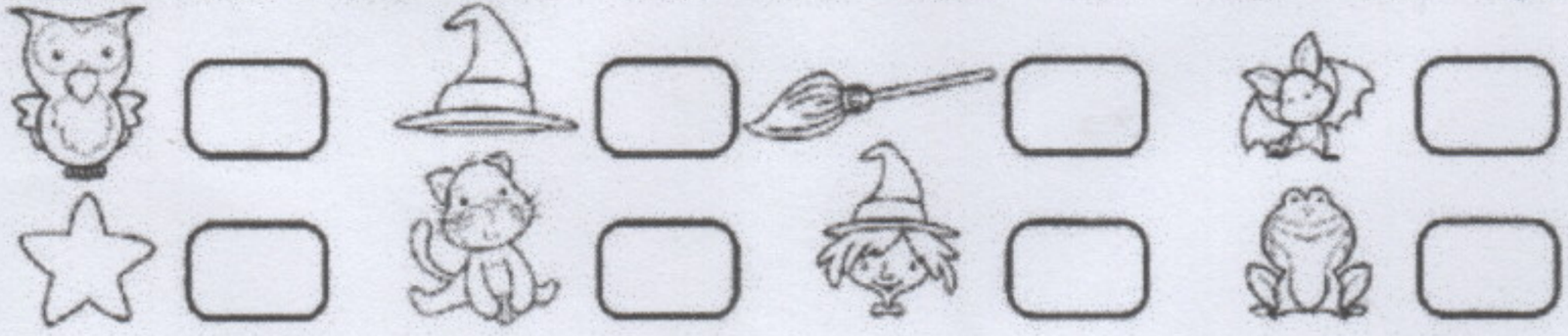

PINTE O DESENHO E DEPOIS REGISTRE A QUANTIDADE DE CADA ITEM REPRESENTADO.