PREFEITURA DA ESTÂNCIA TURÍSTICA DE
IBIÚNA
Por uma Ibiúna próspera. Investindo no presente, gerando o futuro.
SECRETARIA DE EDUCAÇÃO
Rua Raimundo Santiago, nº 27 - Centro
Telefone: (15) 3248-1292/e-mail: apoiopedagogicosmeibiuna@hotmail.com

E.M. “HORA ALEGRE”
PROFESSORA: MITHYLENE DE ALMEIDA BATISTA
TURMA: FASE II E - TARDE
4º BIMESTRE: 13ª APOSTILA/2021

ATIVIDADES REFERENTES: 18, 19, 20, 21, 22, 25, 26, 27, 28 e 29/10.

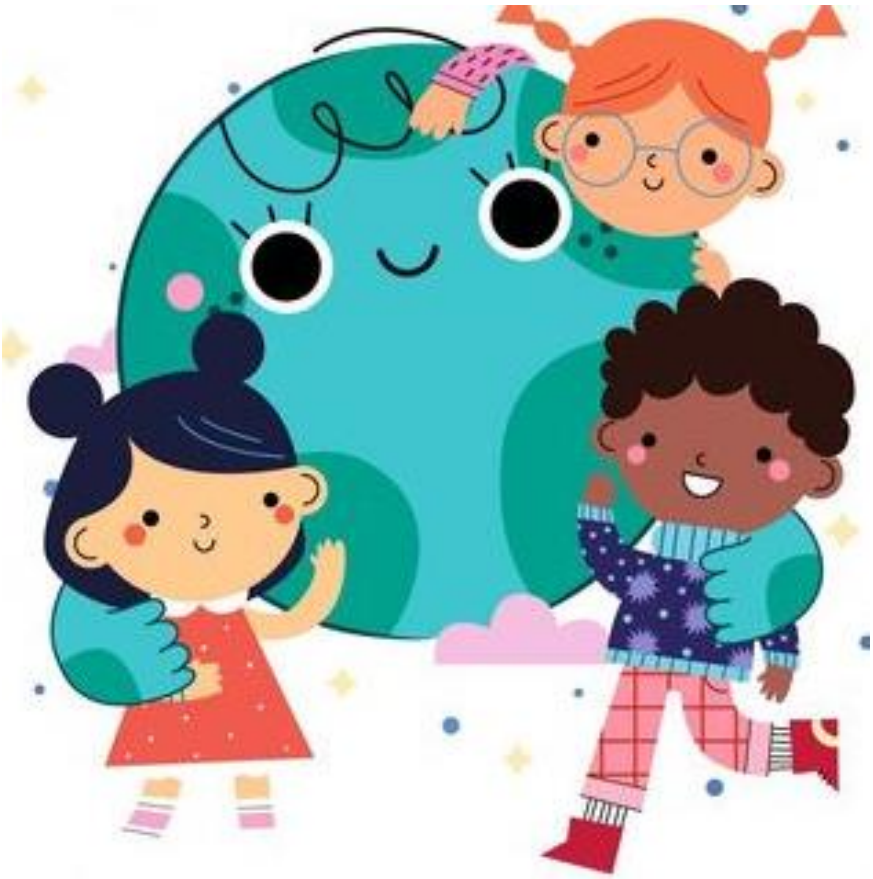

Nome:

NOME: _____ DATA: _____

ESCOLA: _____ PROF.(A): _____

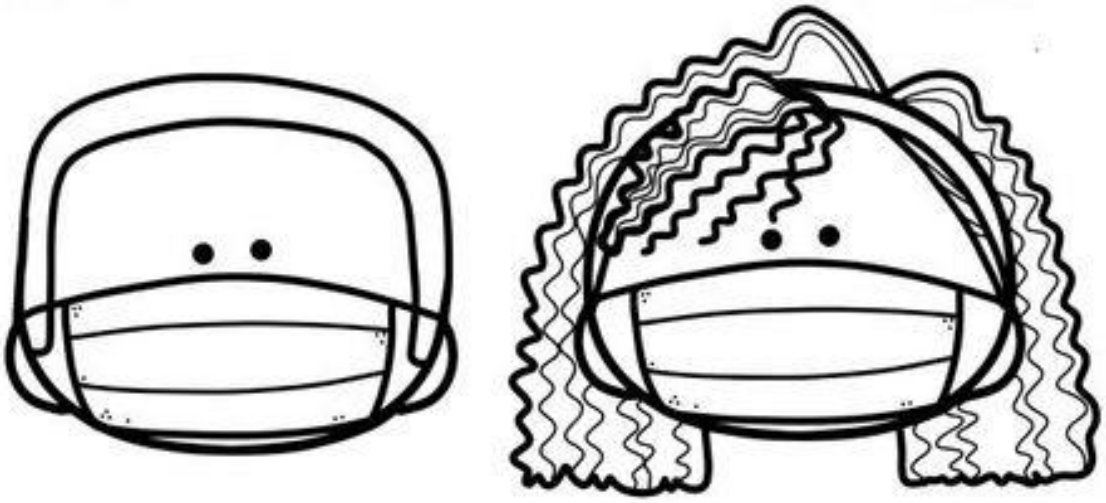

QUAL É O SEU NOME?

LETRA INICIAL DO NOME:

LETRA FINAL DO NOME:

TOTAL DE LETRAS DO SEU NOME:

www.oespacoeducar.com.br

NOME:_____

DATA:_____

www.mestredosaber.com.br

OBSERVE A ORDEM ALFABÉTICA.

A	B	C	D	E	F	G
H	I	J	K	L	M	N
O	P	Q	R	S	T	U
V	W	X	Y	Z		

COMPLETE COM AS LETRAS QUE FALTAM.

A		C		E		G
	I		K		M	
O		Q		S		U
	W		Y			

1-

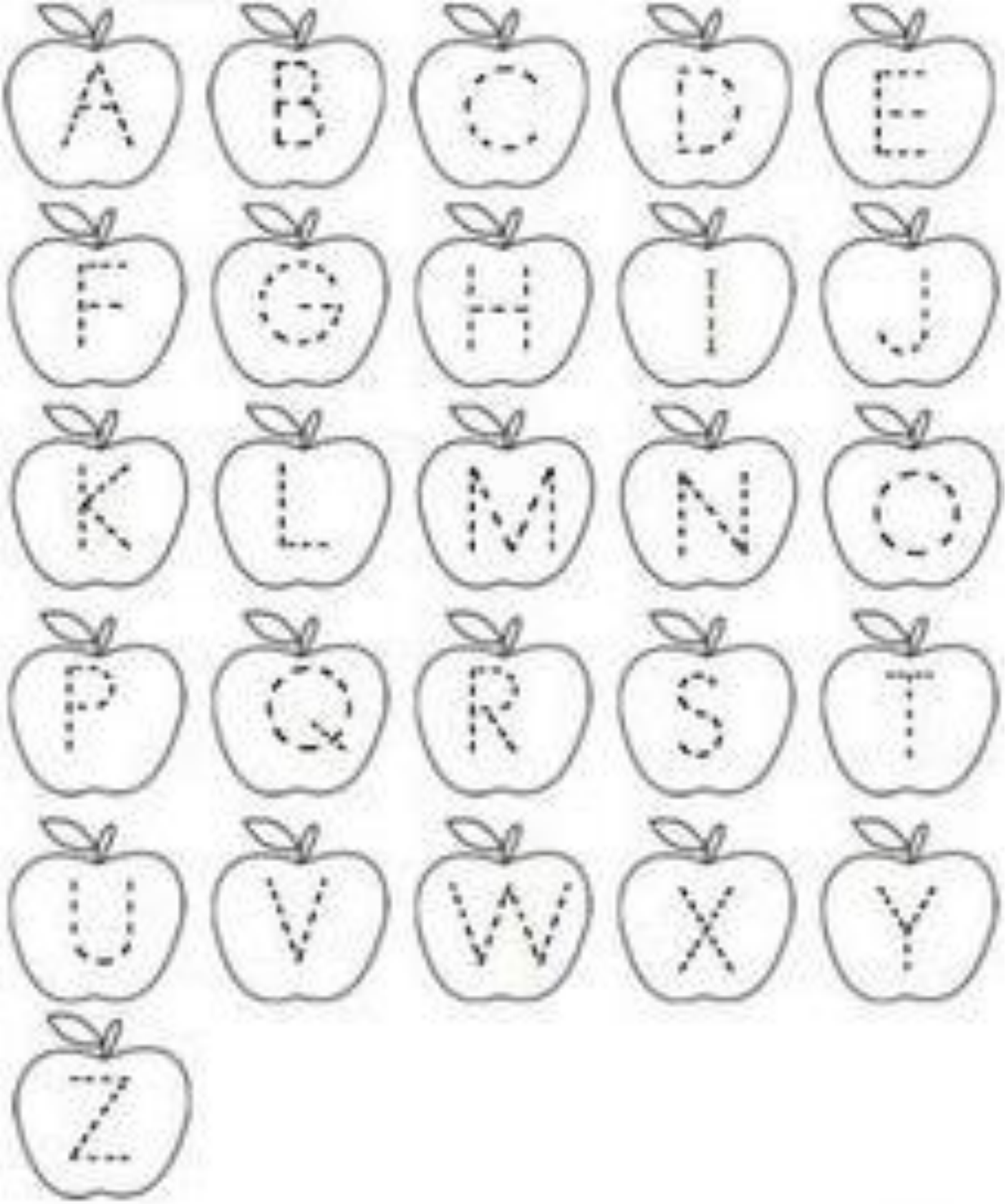

TRACEJE AS LETRAS:

1-

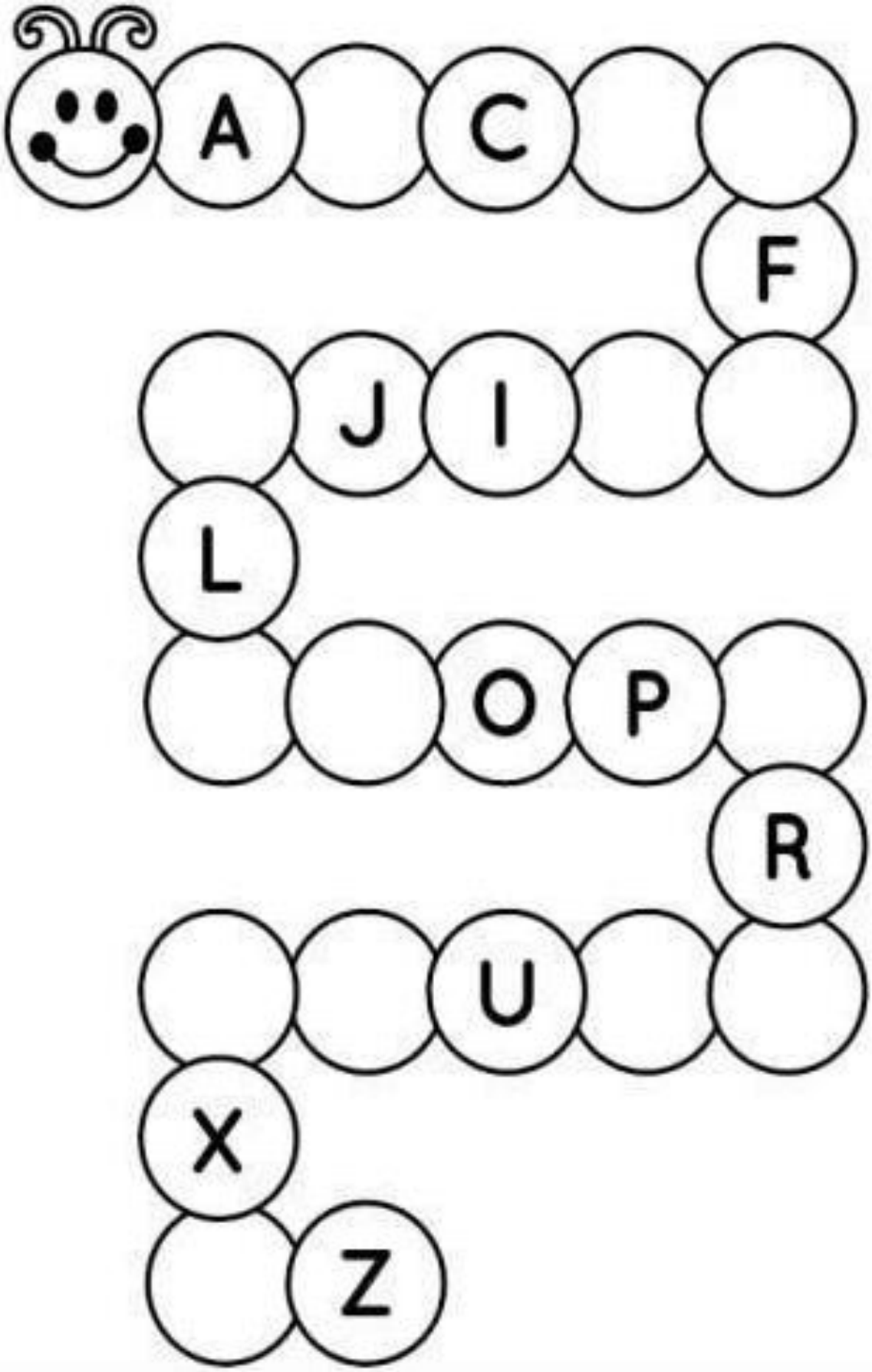

VAMOS COMPLETAR O ALFABETO:

1-

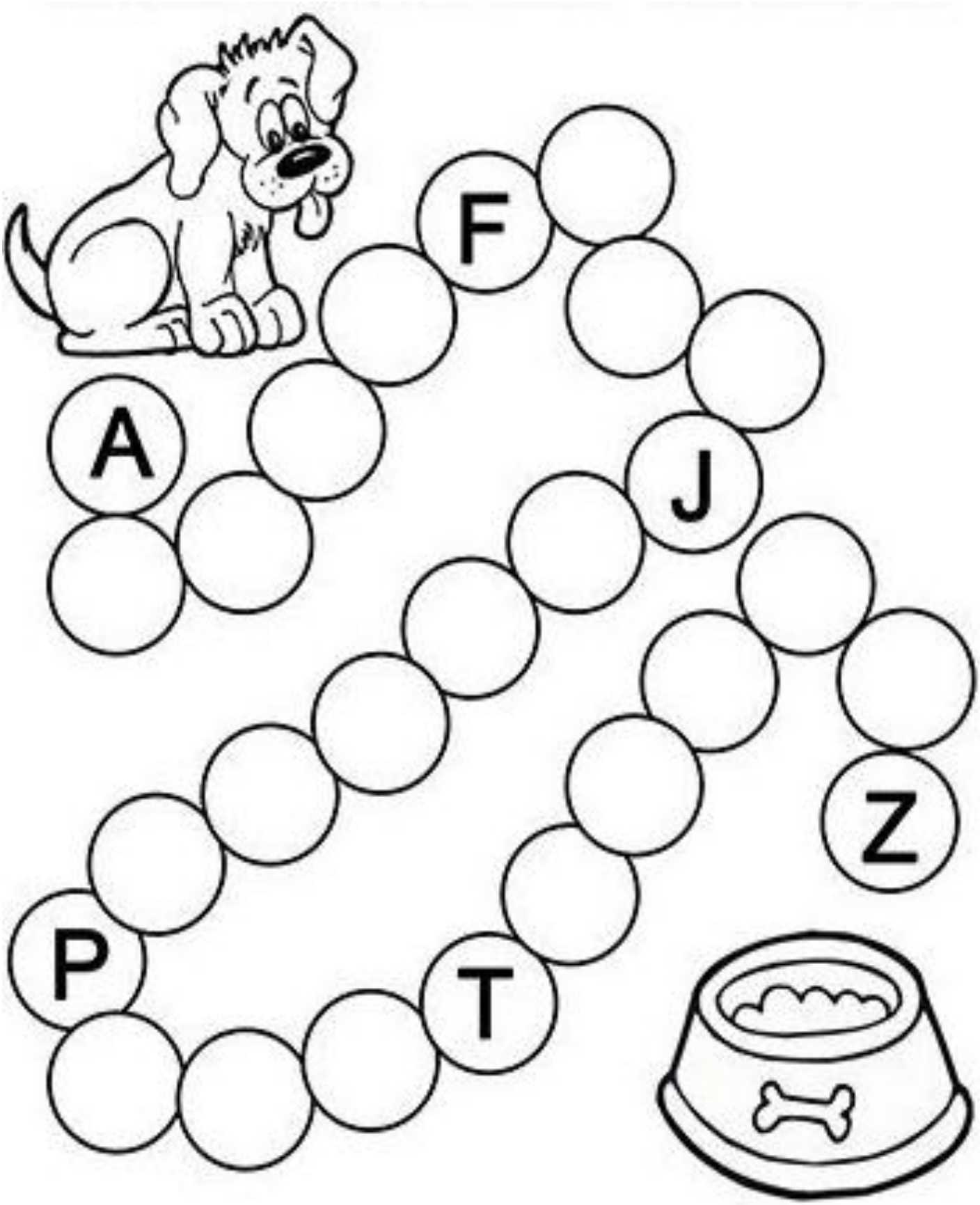

VAMOS COMPLETAR O ALFABETO:

1-

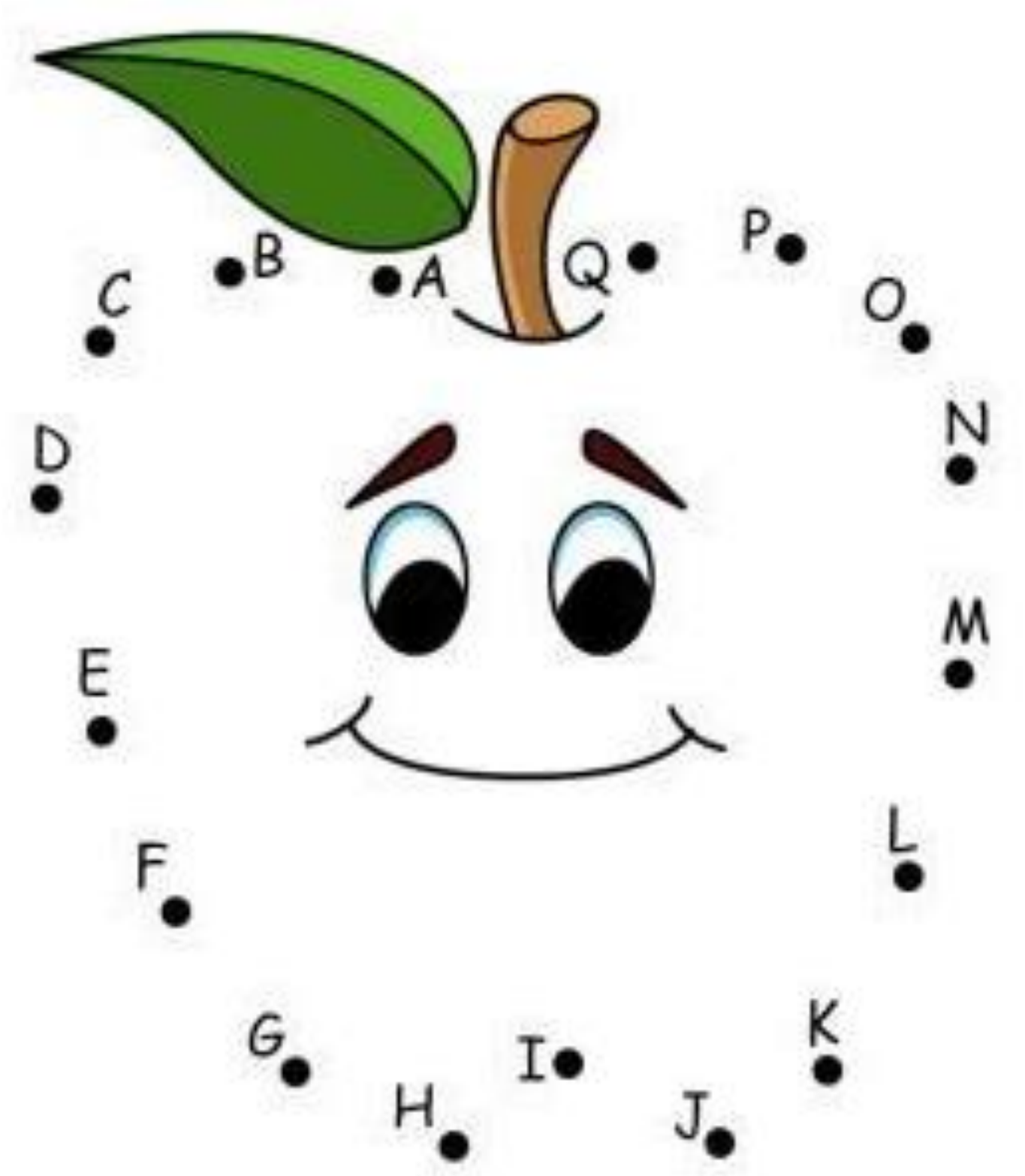

COMPLETE A MAÇA E DEPOIS PINTE ELA COM CAPRICHO:

1-

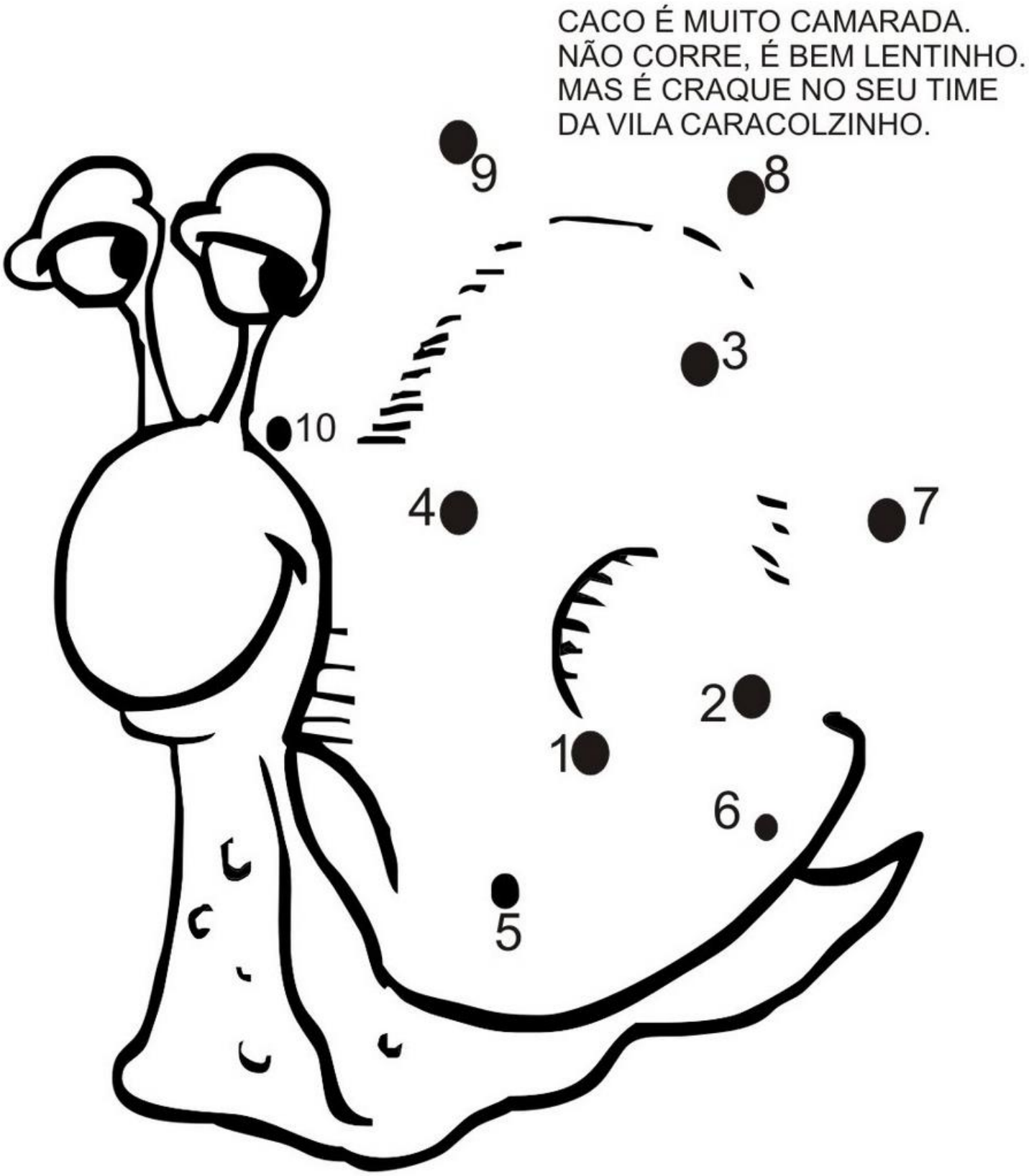

COMPLETE O CASCO DO CARACOL E DEPOIS PINTE:

1-

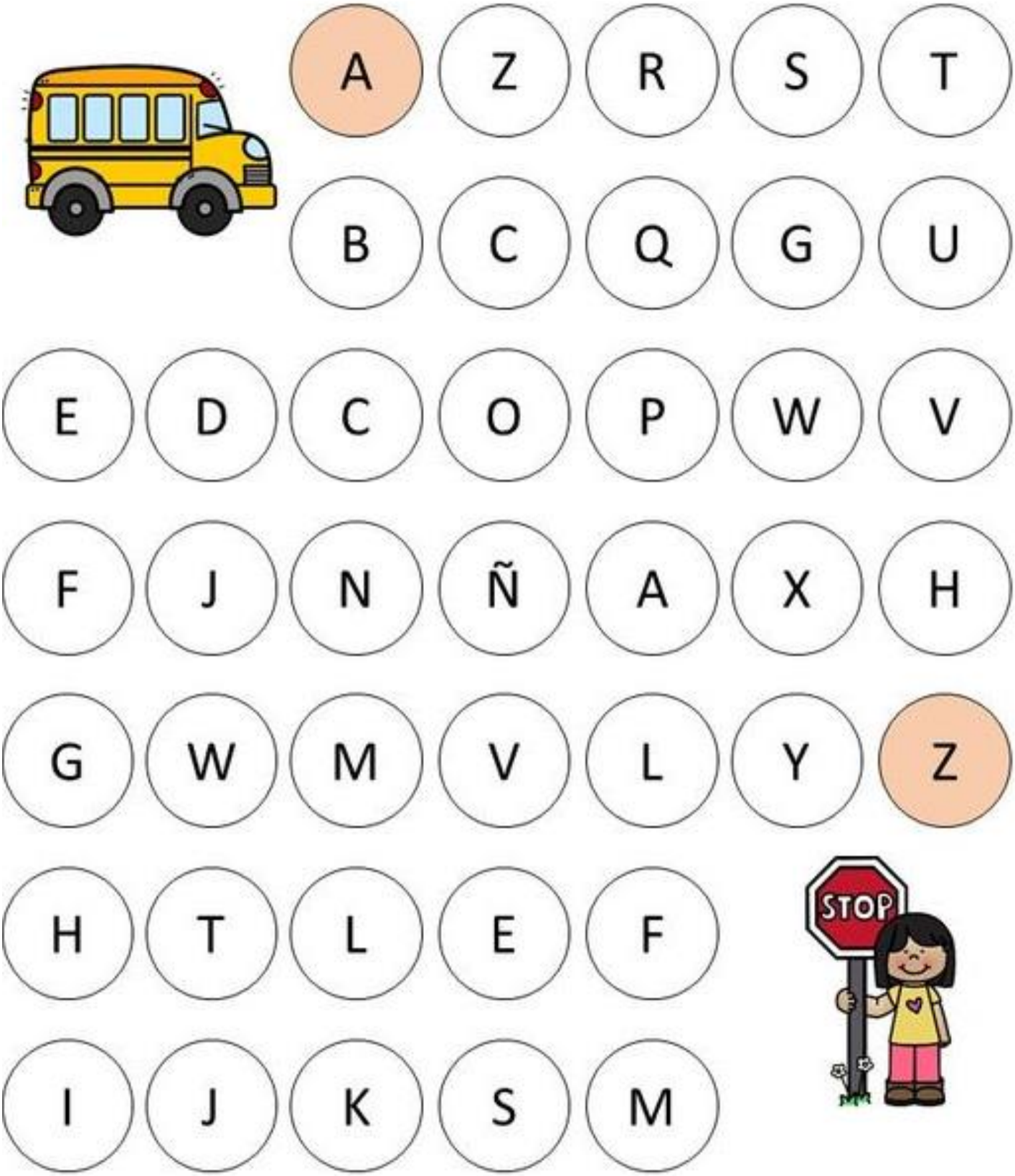

RESOLVA O LABIRINTO SEGUINDO O CABEÇARIO:

ATIVIDADE

EU SOU:_____

1- CONTE E PINTE O NUMERAL QUE INDICA A QUANTIDADE DE BOLINHAS REPRESENTADA PELOS DADOS.

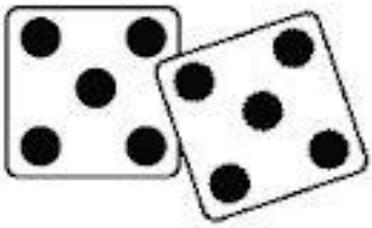

9 10 6

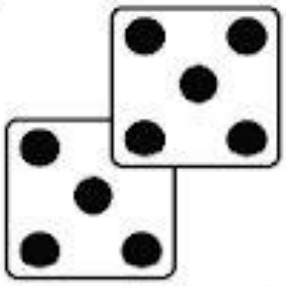

7 9 11

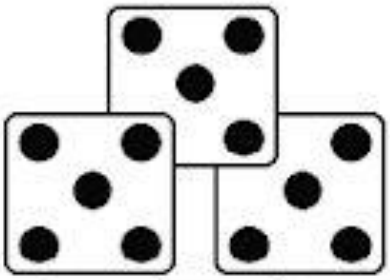

18 12 13

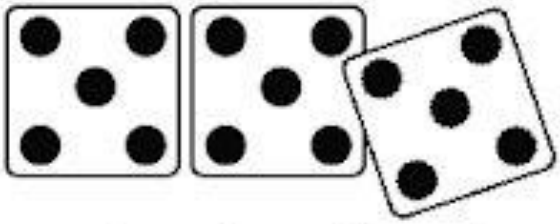

15 13 8

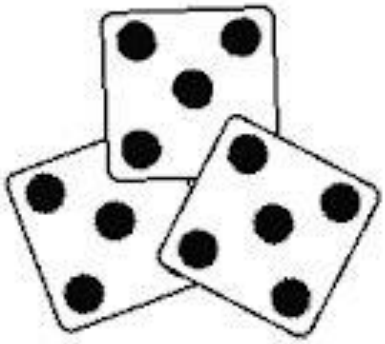

12 10 16

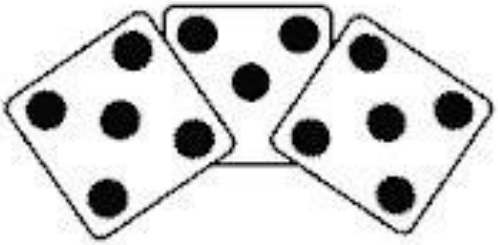

9 11 13

www.aartedeensinareaprender.com

NOME _____

DATA ____ / ____ / _____

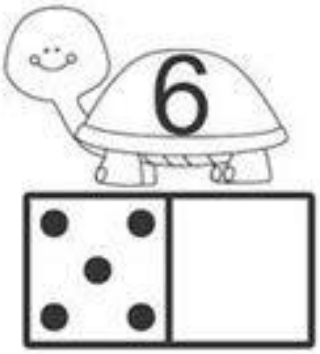

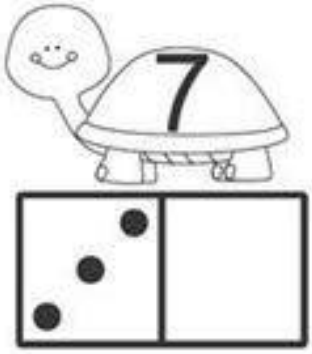

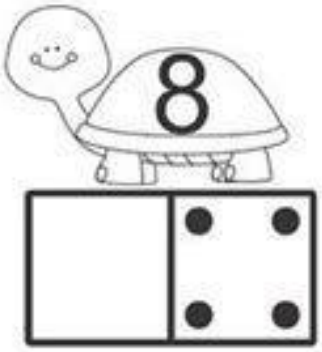

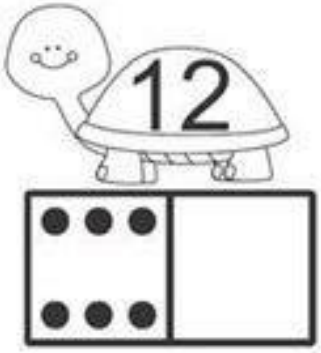

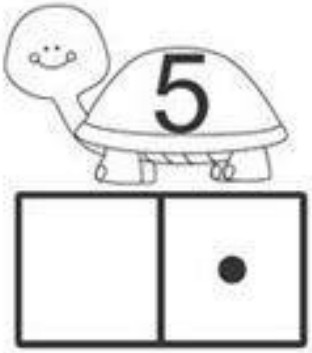

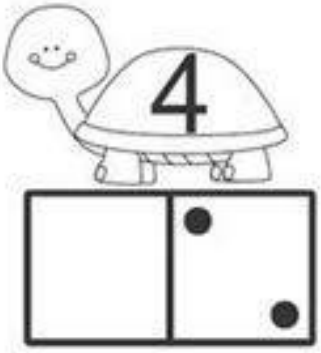

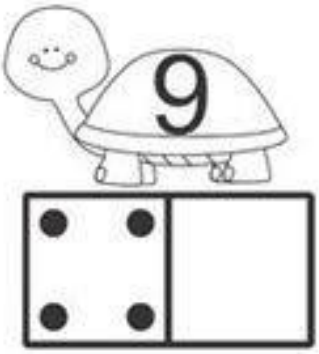

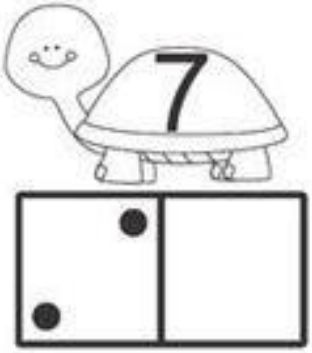

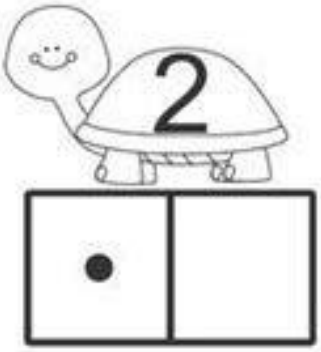

COMPLETE AS PEÇAS DE DOMINÓ DE MODO QUE A SOMA TOTAL SEJA A MESMA QUE APARECE NO CASCO DA TARTARUGA.

Ideia Criativa

Atividade produzida por http://www.ideiacriativa.org Imagens de http://www.mycutegraphics.com/

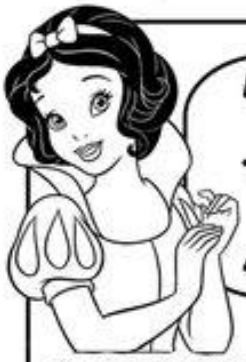

ESCOLA: _____

TURMA: _____ **PROFESSOR(A):** _____

ALUNO(A): _____

1-

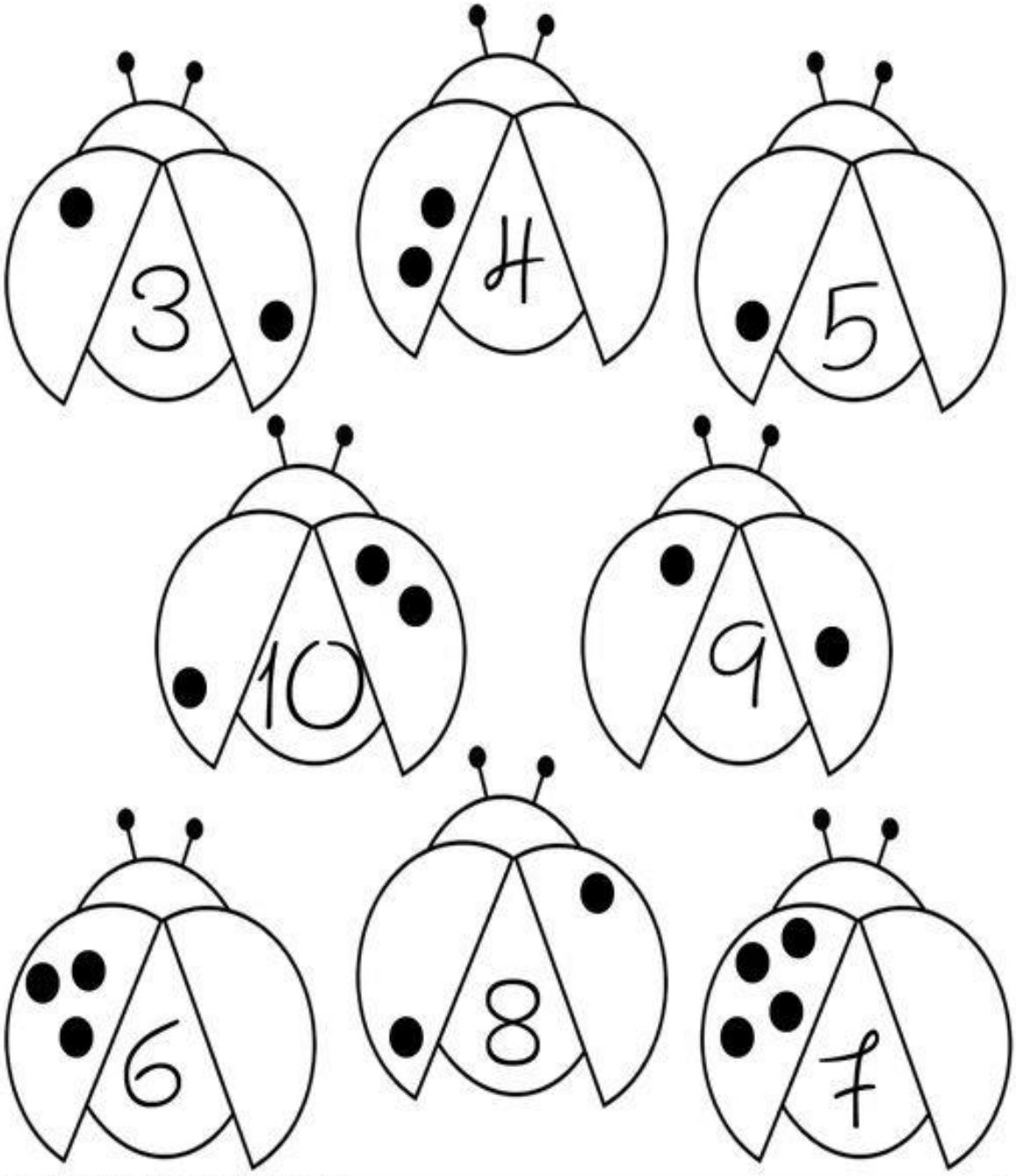

CONTINUE FAZENDO BOLINHAS NAS JOANINHAS DE ACORDO COM A QUANTIDADE INDICADA.:

1-

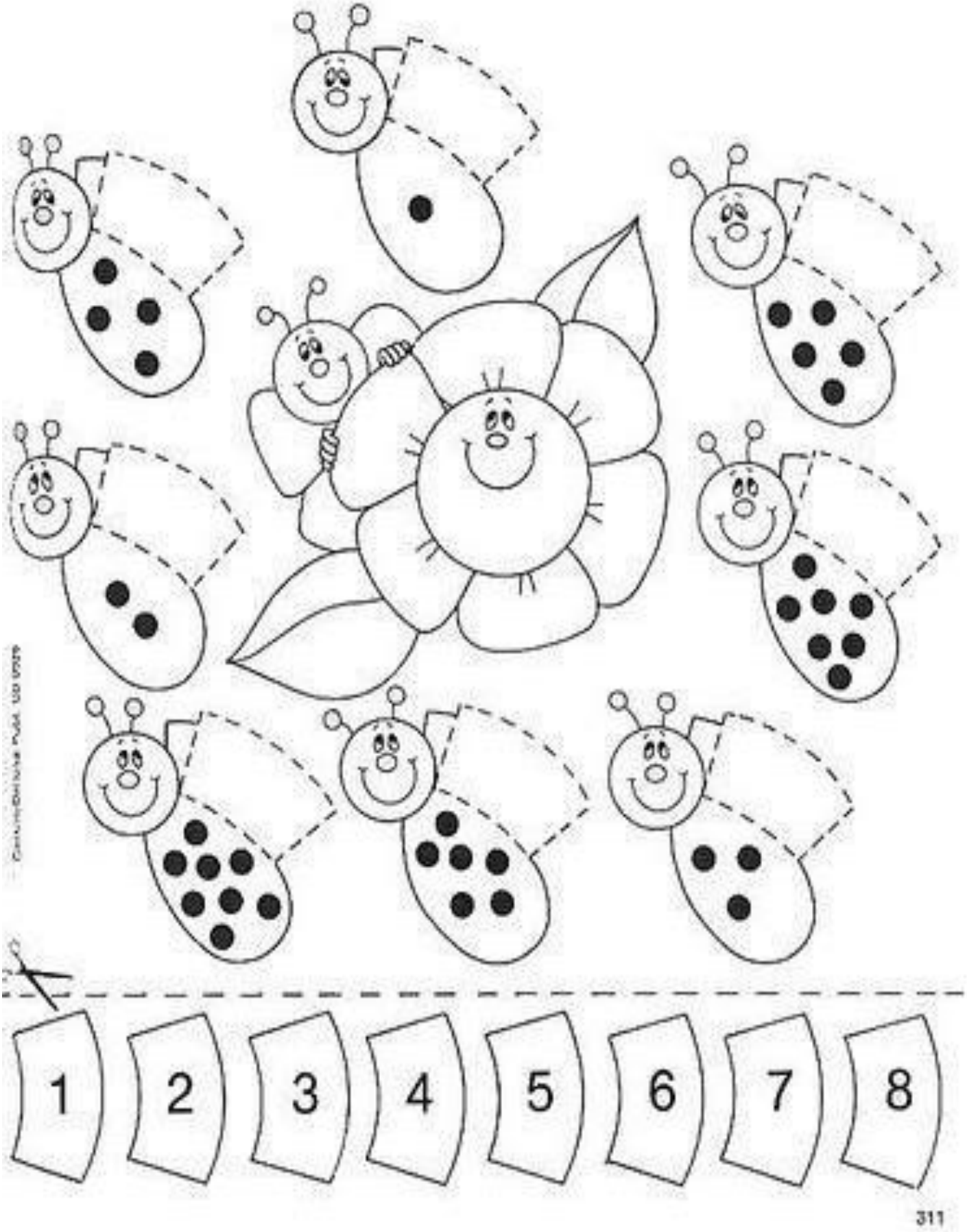

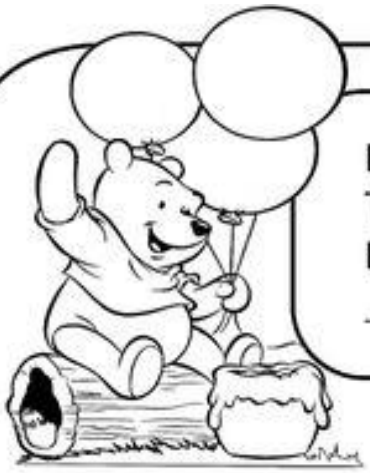

CONTE, RECORTE E COLE NA BORBOLETA A QUANTIDADE CORRESPONDENTE AO NUMERAL:

ESCOLA:_____

TURMA: _____PROFESSOR(A):_____

EU SOU:_____

_____

ATIVIDADE

1- CONTE, RECORTE E COLE NO BALÃO A METADE COM O NUMERAL QUE INDICA A QUANTIDADE CORRESPONDENTE.

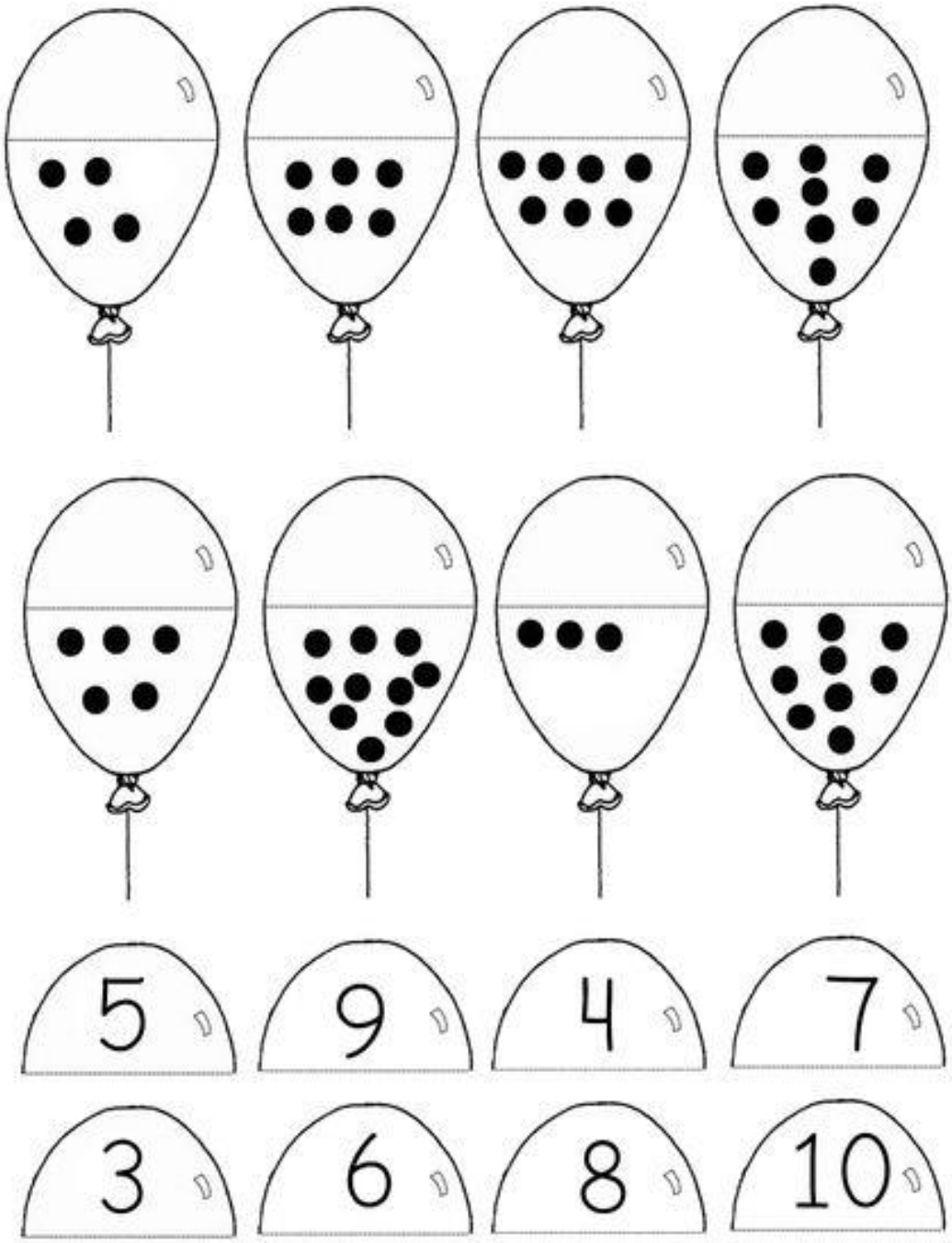

A ARTE DE ENSINAR E APRENDER

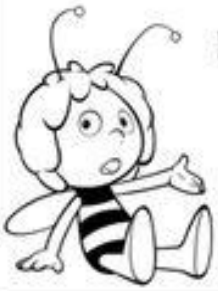

NOME_____

DATA ___ / ___/___.

ATIVIDADE ( ) SALA ( ) CASA

MATEMÁTICA

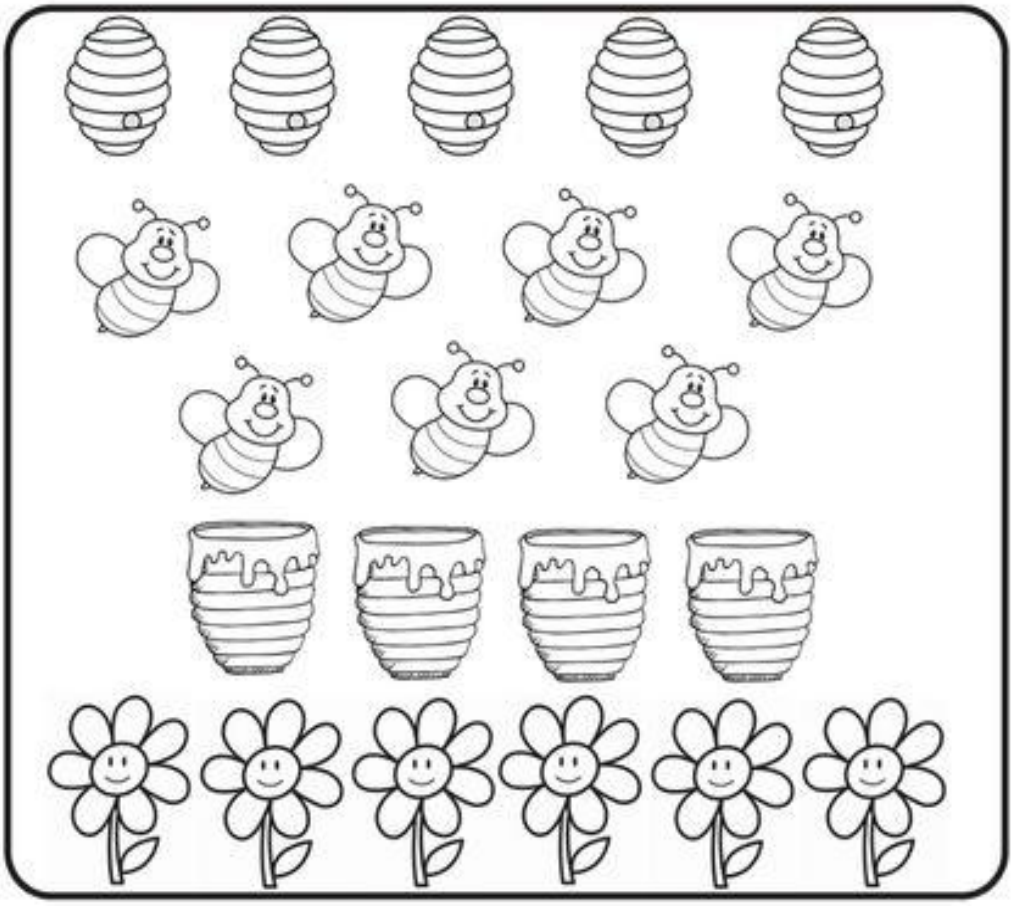

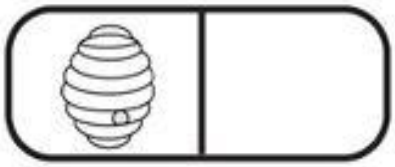

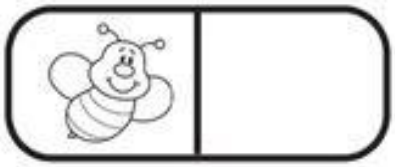

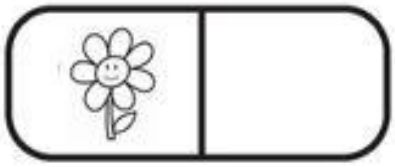

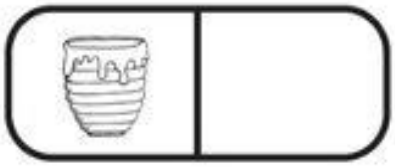

CONTE E ANOTE:

1-

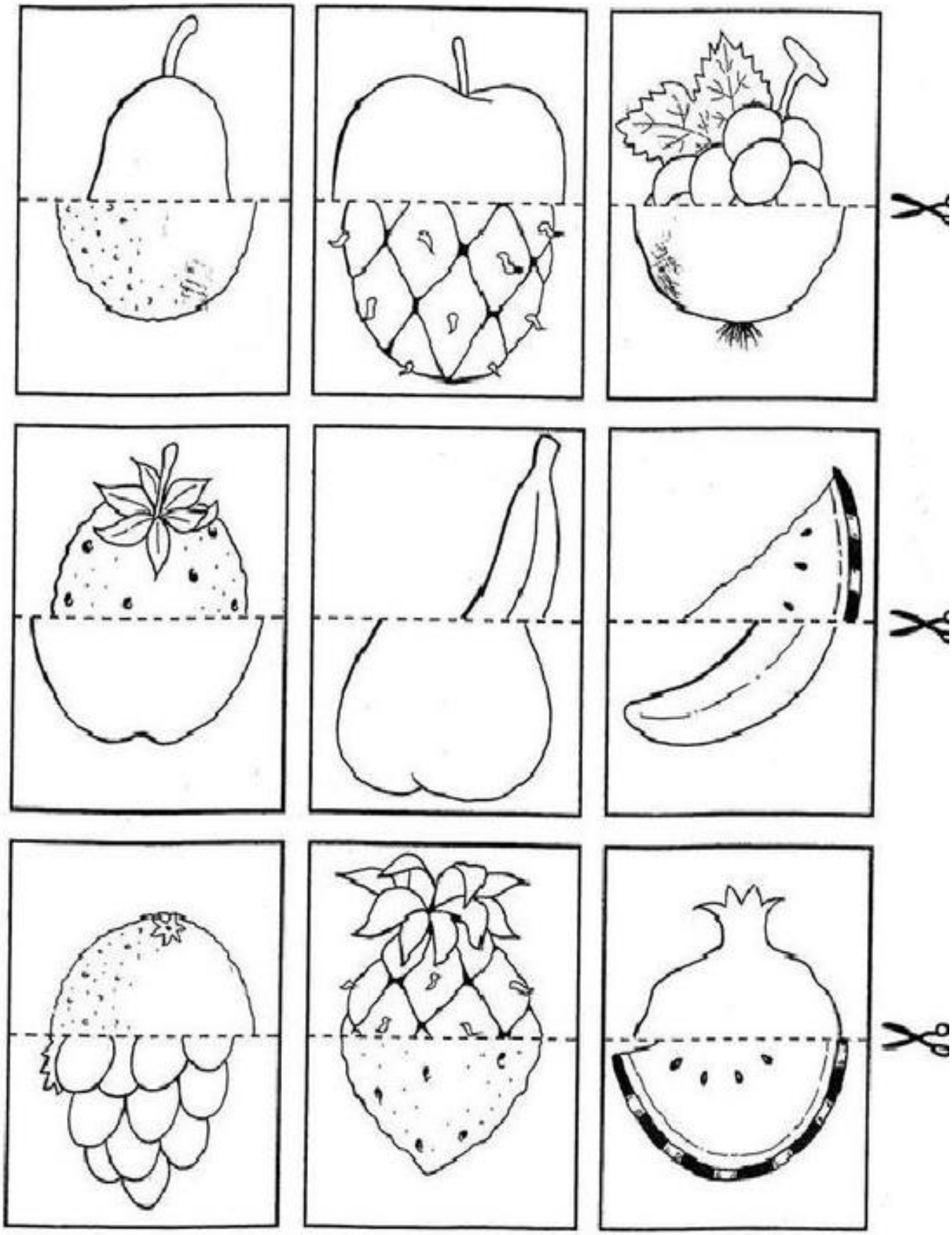

RECORTE E COLE AS FRUTAS:

1- CONTE E COLE O NÚMERO NO POTE CORRETO:

2-

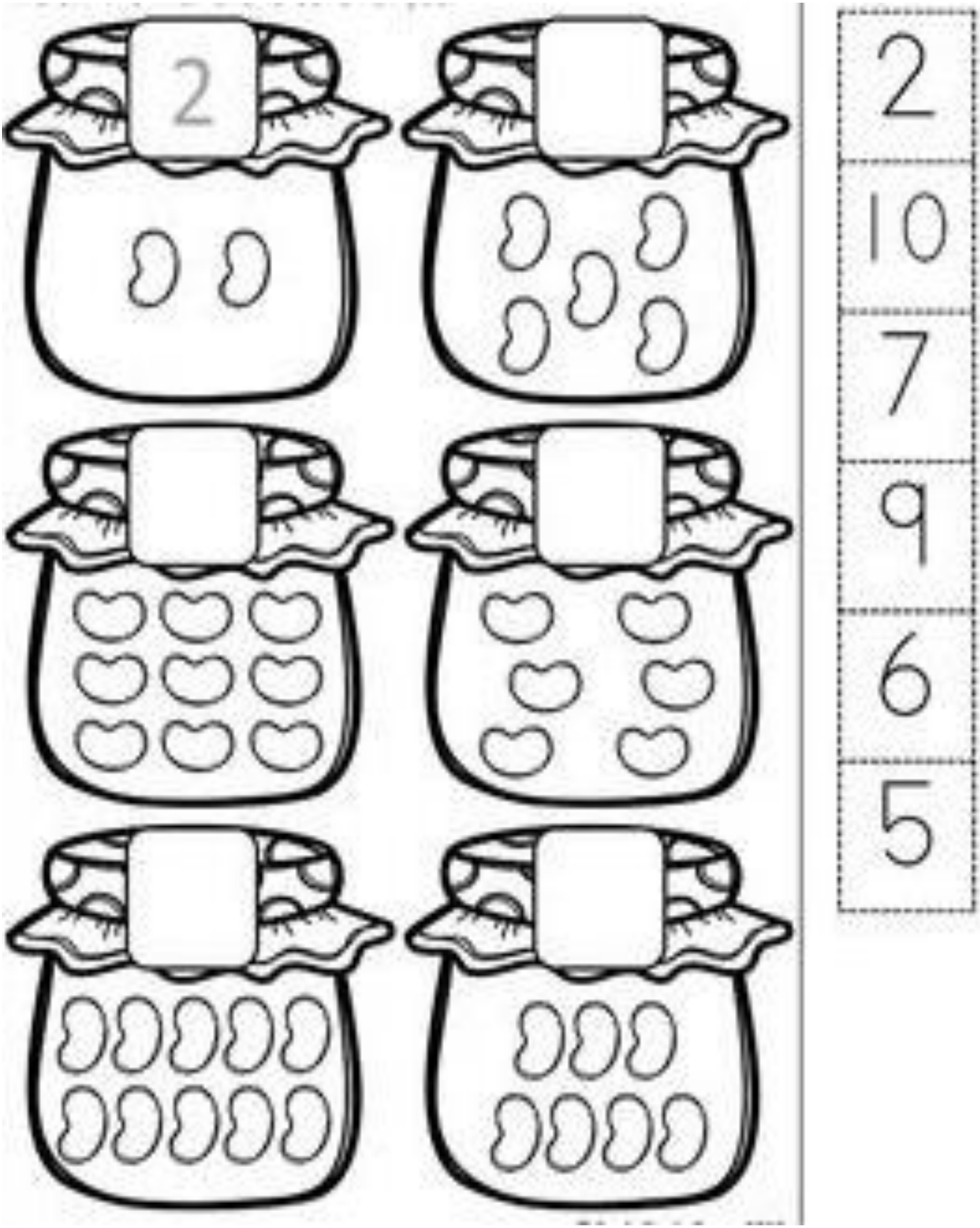

1-

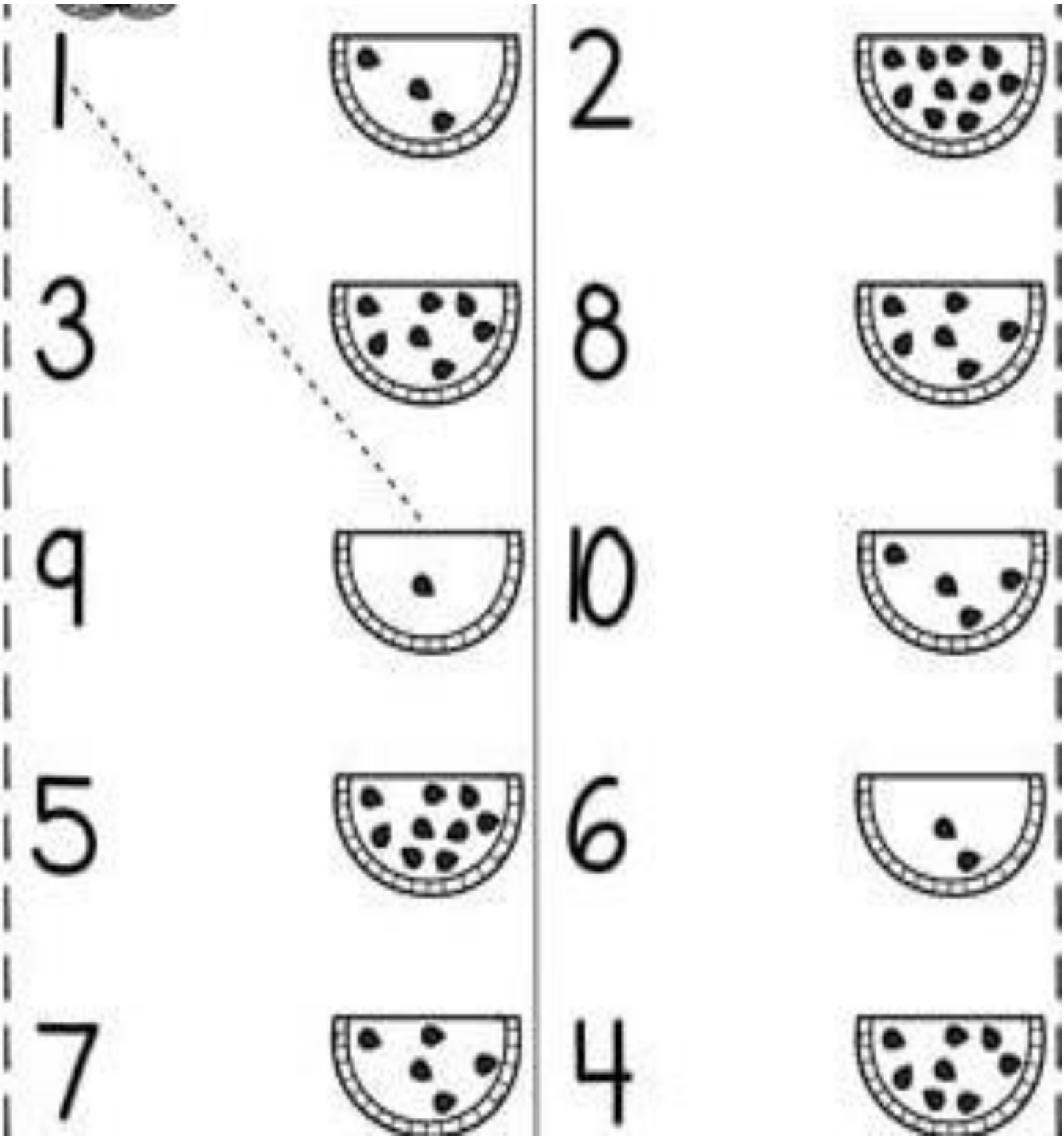

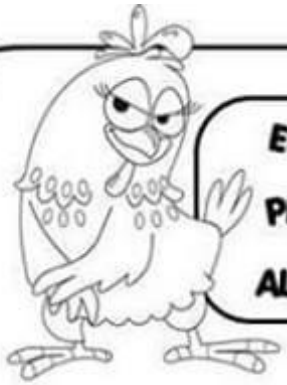

LIGUE OS NÚMEROS A QUANTIDADE CORRETA:

ESCOLA:_____

PROFESSOR(A):_____ TURMA:_____

ALUNO(A):_____

1-

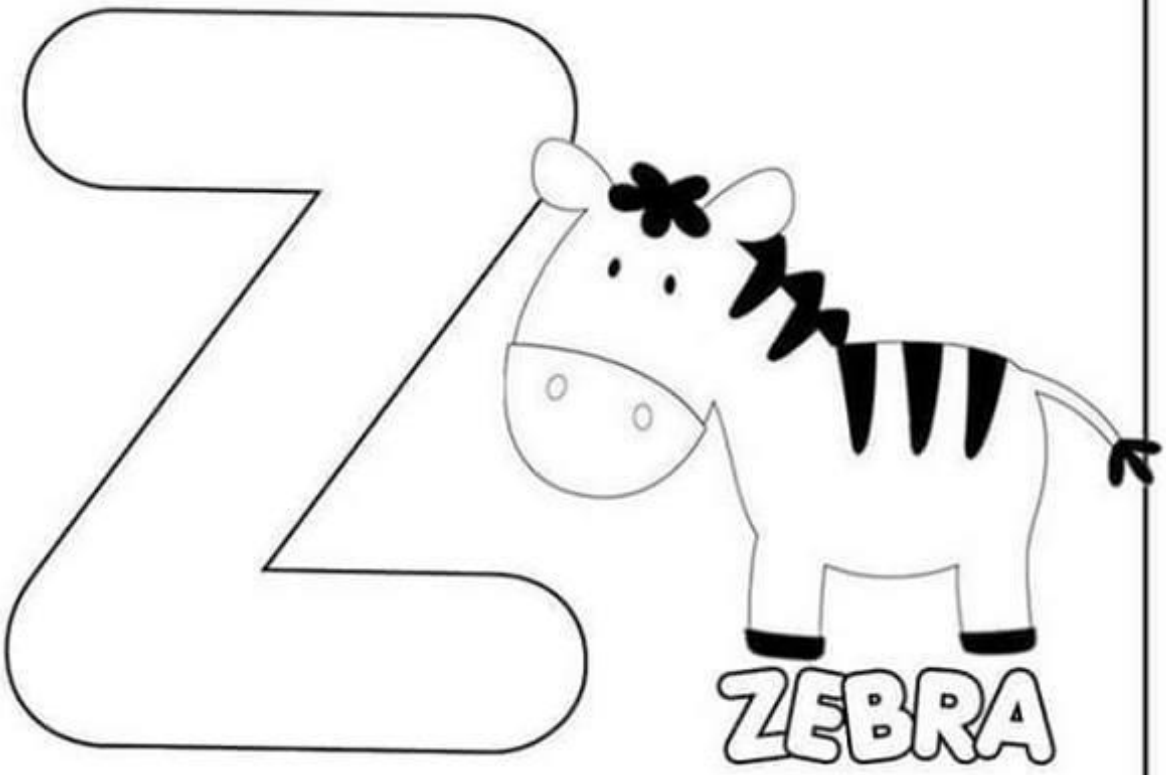

PINTE A LETRA Z DE ZEBRA COM A COR VERDE A DEDO SEGUINDO O CONTORNO DA LETRA.

VAMOS TREINAR?

ESCOLA:_____

TURMA:_____ DATA:_____ /_____ /_____

ALUNO:_____

1-

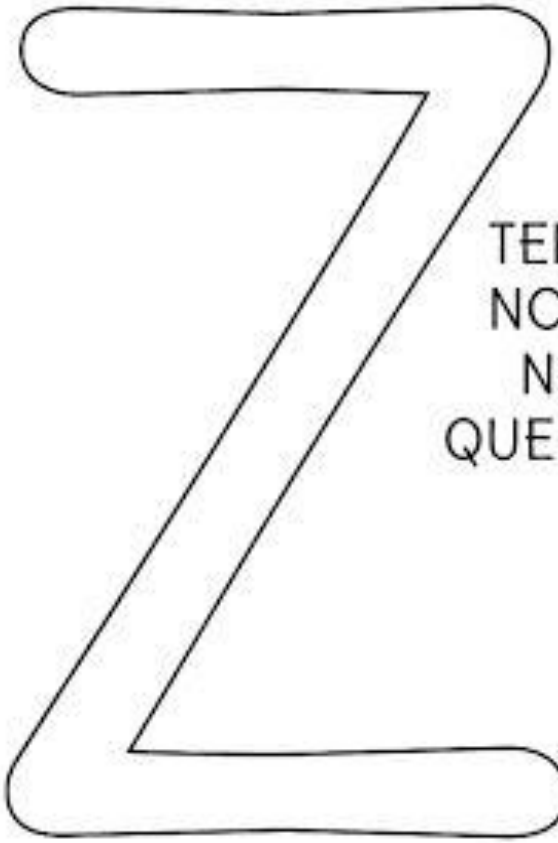

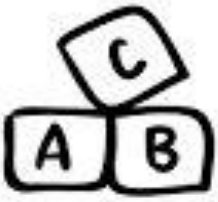

FAÇA O CONTORNO DA LETRA COM TINTA A DEDO.

TEM NA ZEBRA E NO ZÍPER
NO ZANGADO E NO ZECÃO
NO MARIDO DA ABELHA
QUE É CHAMADO DE ZANGÃO.

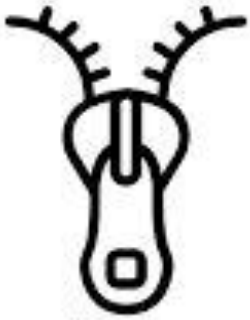

ZÍPER

2- MOSTRE QUE VOCÊ APRENDEU:

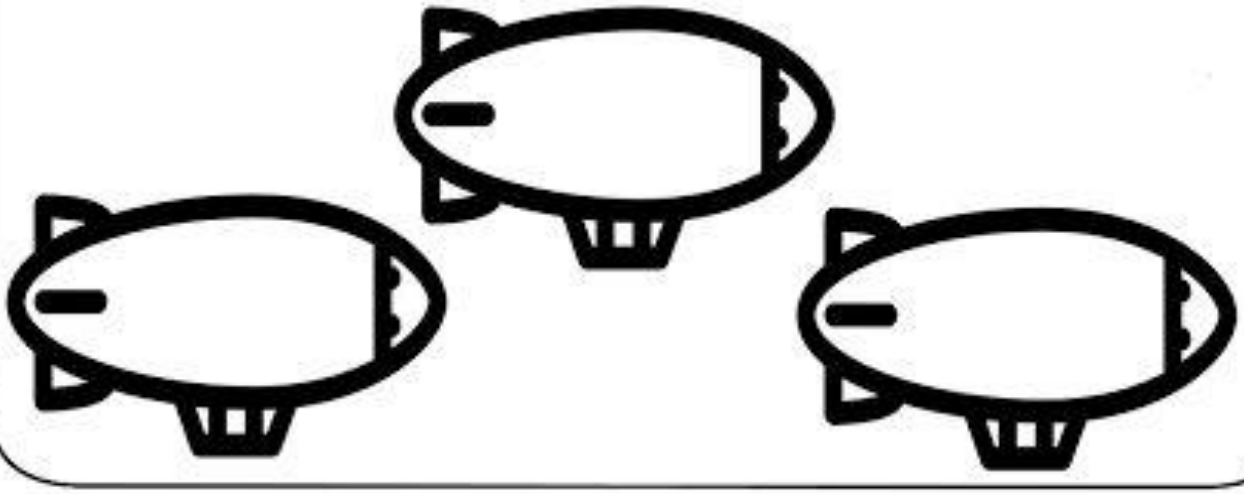

www.aartedeensinareaprender.com

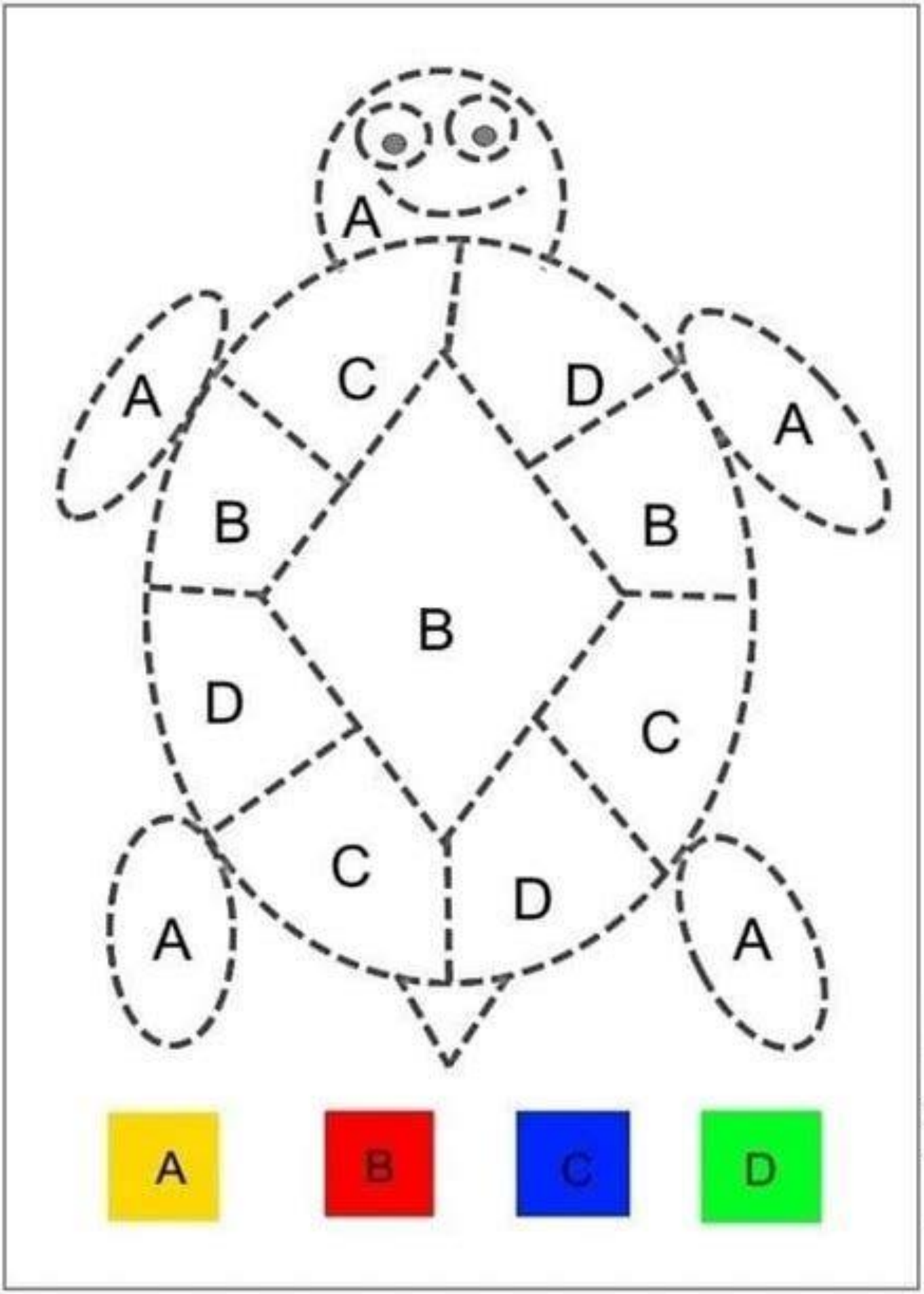

http://prosisu.blogspot.cz/

Cronograma de Atividades

DATA	ATIVIDADE 1 DO DIA	ATIVIDADE 2 DO DIA
18/10	Escreva o nome, a letra inicial e final e depois conte quantas letras o nome tem	Observar a ordem alfabética e completar as letras que faltam no segundo quadro
19/10	Tracejar as letras do alfabeto	Completar a centopéia com as letras que faltam
20/10	Completar o caminho com as letras que faltam	Ligar as letras para completar a maça
21/10	Desenhar o casco do caracol seguindo o numeral na ordem	Resolver o labirinto com a sequência de letras
22/10	Contar e colorir o quadrinho que corresponde a quantidade das bolinhas dos dados	Completar as peças do domino de acordo com o numeral
25/10	Fazer bolinhas para completar a quantidade do numeral indicado	Contar recortar e colar o numeral correspondente de cada borboleta
26/10	Contar recortar e colar o numeral correspondente de cada balão	Contar as quantidades de cada objeto e escrever o numeral
27/10	Pinte, recorte e cole as frutas com seu par	Conte os feijões, recorte e cole o numeral correto de cada pote
28/10	Conte as sementes da melancia e ligue no numeral correto	Pinte a letra Z com o dedo com guache verde e escreva as letras z nos círculos
29/10	Faça o contorno da letra Z com tinta a dedo , leia as palavras e depois escreva as letras Z nos submarinos	Trabalhando com cores: pintar cada espaço com a cor indicada